11 Lines and Lines

Whose Line is It?

Today, there is a cricket match in Fatima's school. Fatima, Jasbir and Raima have each brought their own stump from home.

They keep these in a corner of the room.

Fatima keeps her stump in **standing** position.

Jasbir keeps his stump in **slanting** position.

Raima keeps her stump in **sleeping** position.

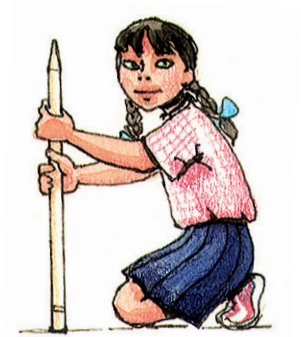

Fatima

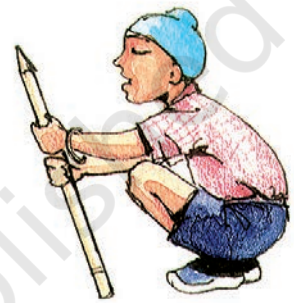

Jasbir

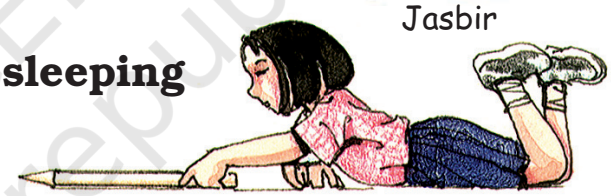

Raima

To show others how they have kept their stumps, they draw lines in a notebook.

Fatima draws a **standing** line.

Jasbir draws a **slanting** line.

Raima draws a **sleeping** line.

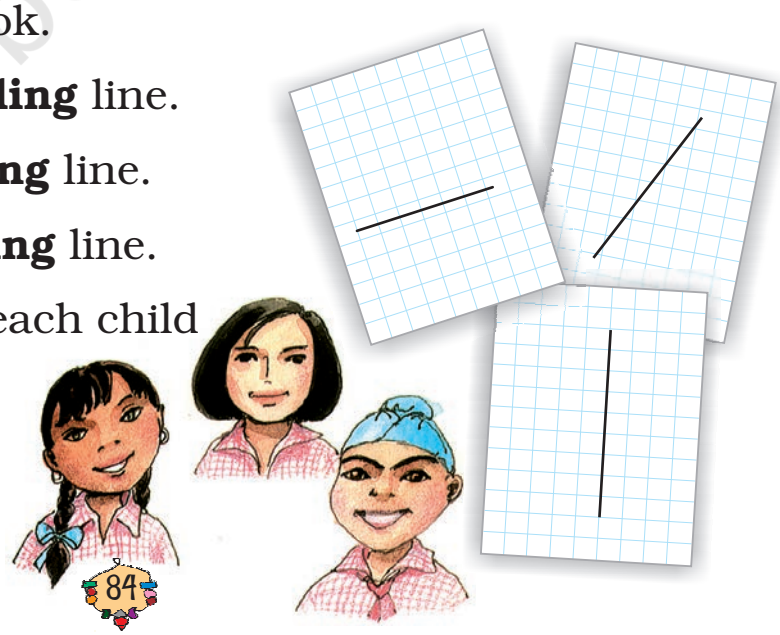

Match the picture of each child with the correct line.

© NCERT not to be republished

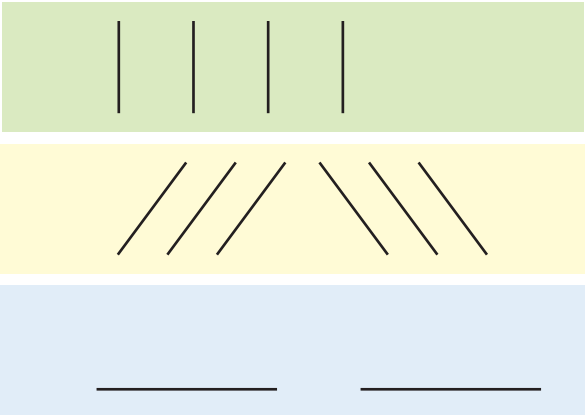

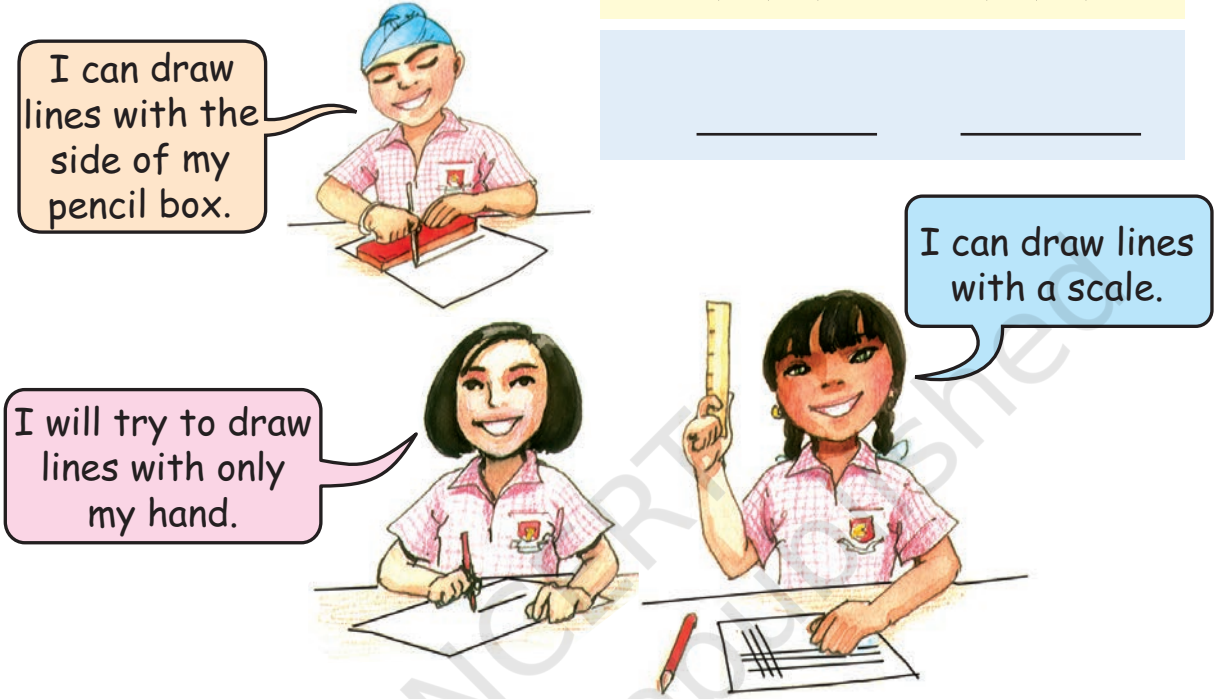

Here are some **standing** lines, **slanting** lines and **sleeping** lines. Now draw some more such lines.

Ekta's lines are not straight. These are **curved**.

Draw more **curved** lines by joining the dots.

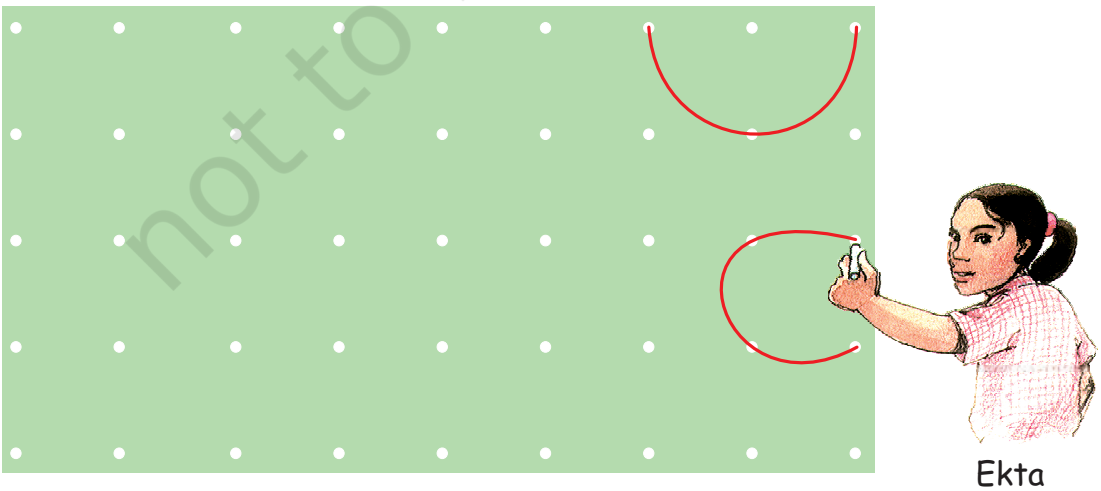

© NCERT not to be republished

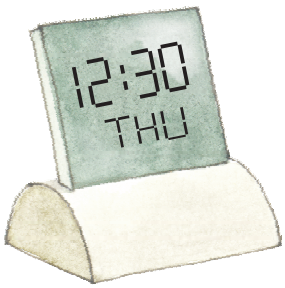

Fun with Lines

Jigyasa has a clock. She can read the time written in numbers and also the day of the week. The numbers and letters are made with straight lines.

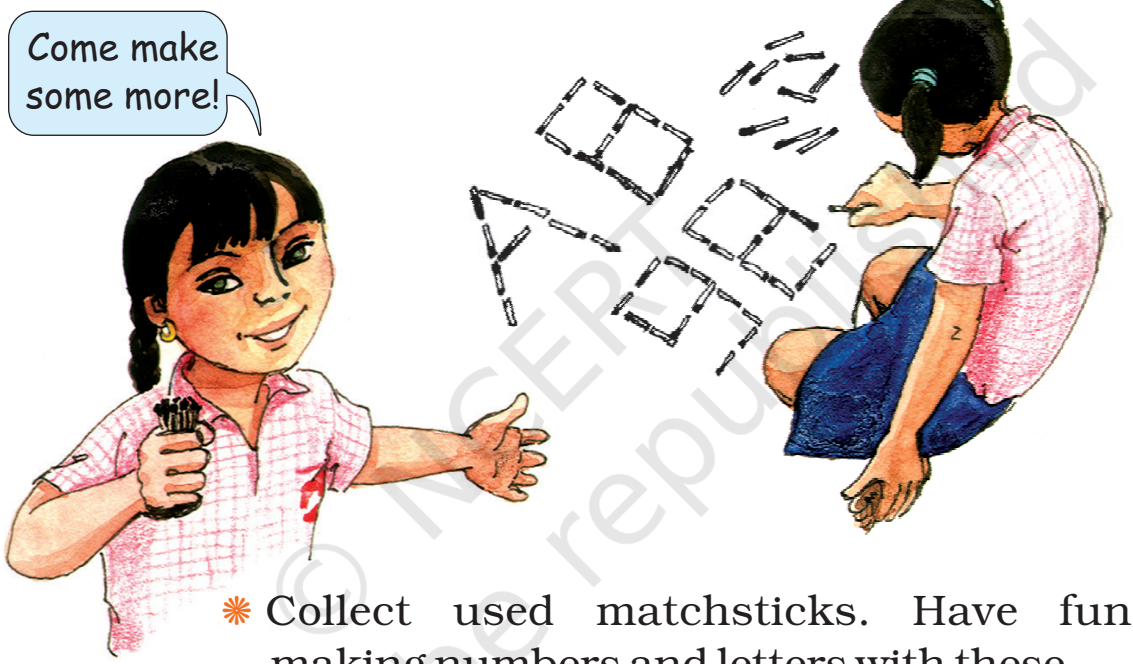

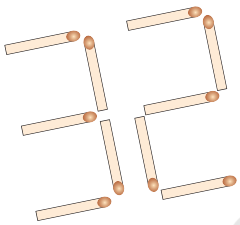

Jigyasa made more numbers and letters with used matchsticks.

- Collect used matchsticks. Have fun making numbers and letters with these.
- Is there any number or letter that you cannot make with matchsticks?

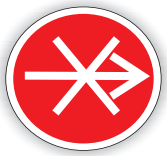

- Now write some numbers using straight lines.

- What about writing letters using straight lines? Which ones are easy?

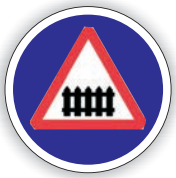

- Find out where else numbers and letters are written with straight lines.

© NCERT not to be republished

Dancing Lines

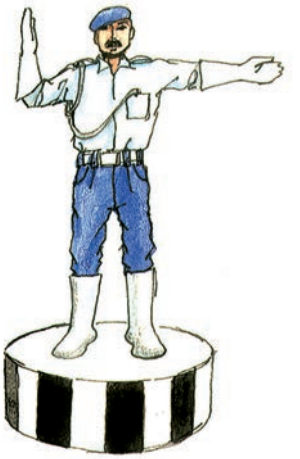

Remya saw a traffic policeman giving directions to vehicles.

- Does a traffic policeman sometimes make curved lines? _____

Remya tried to act like a traffic policeman. She made many straight and curved lines. It was fun. It looked like dance.

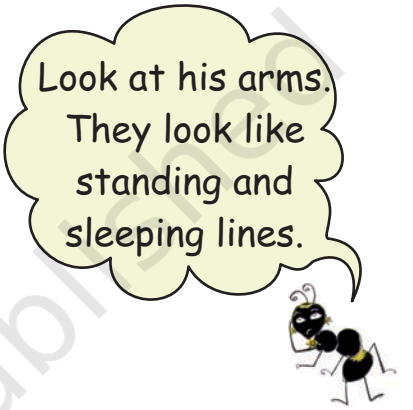

Try the dance steps given below and enjoy like Remya.

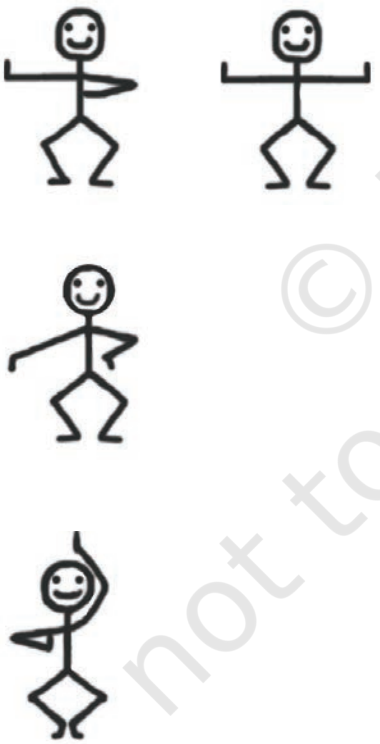

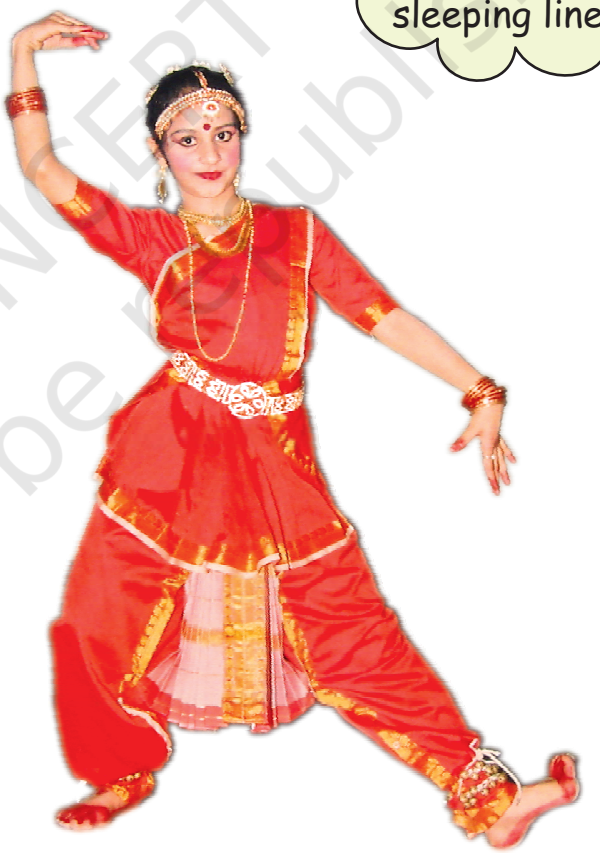

Several classical dance forms such as Bharatanatyam and Odissi use geometrical movements. Children can be encouraged to look for different lines or shapes in pictures or T.V. programmes.

© NCERT not to be republished

Designs with Dots

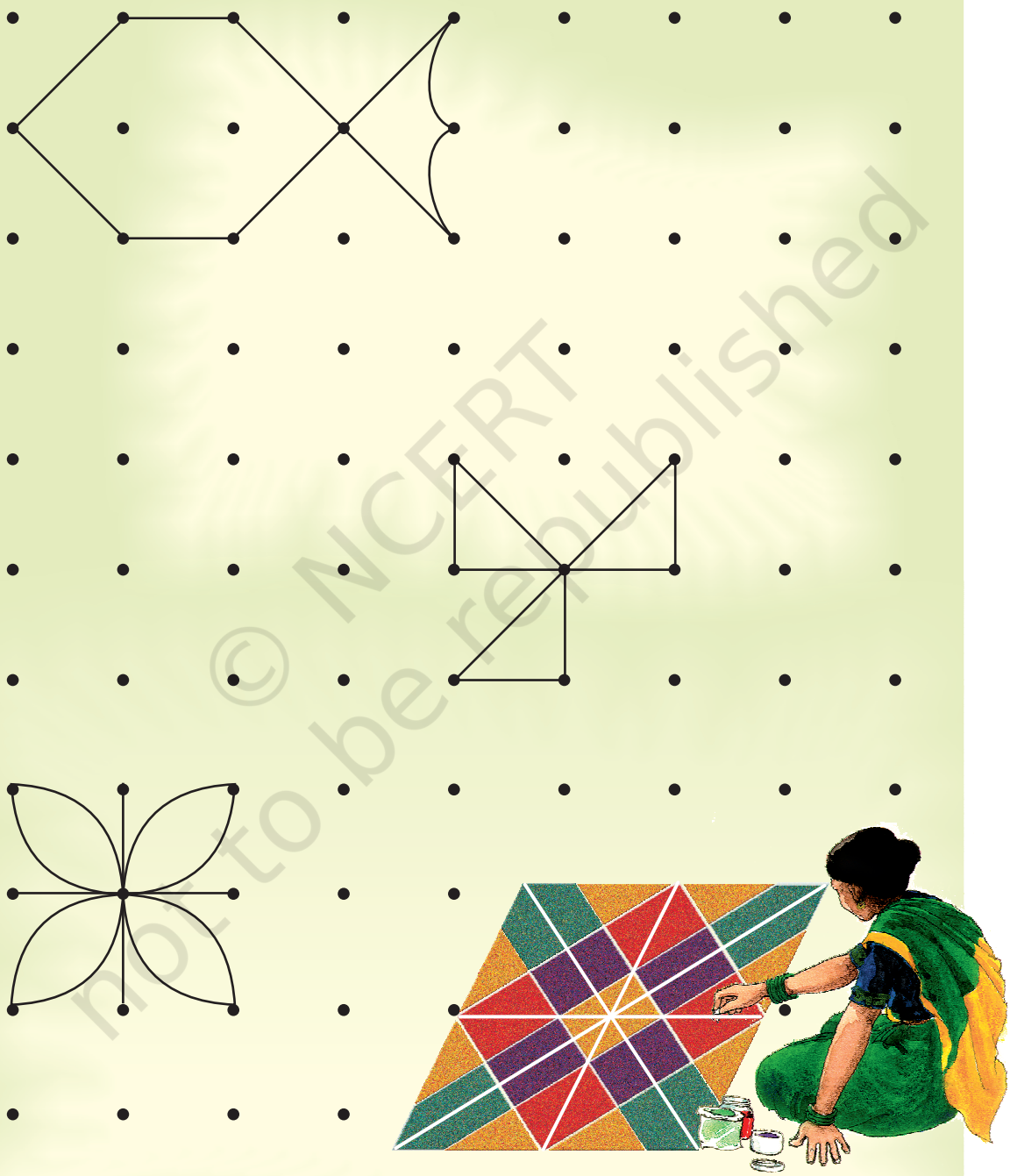

❋ Join the dots with curved or straight lines.

Make your own designs.

© NCERT not to be republished

Lines in Pictures

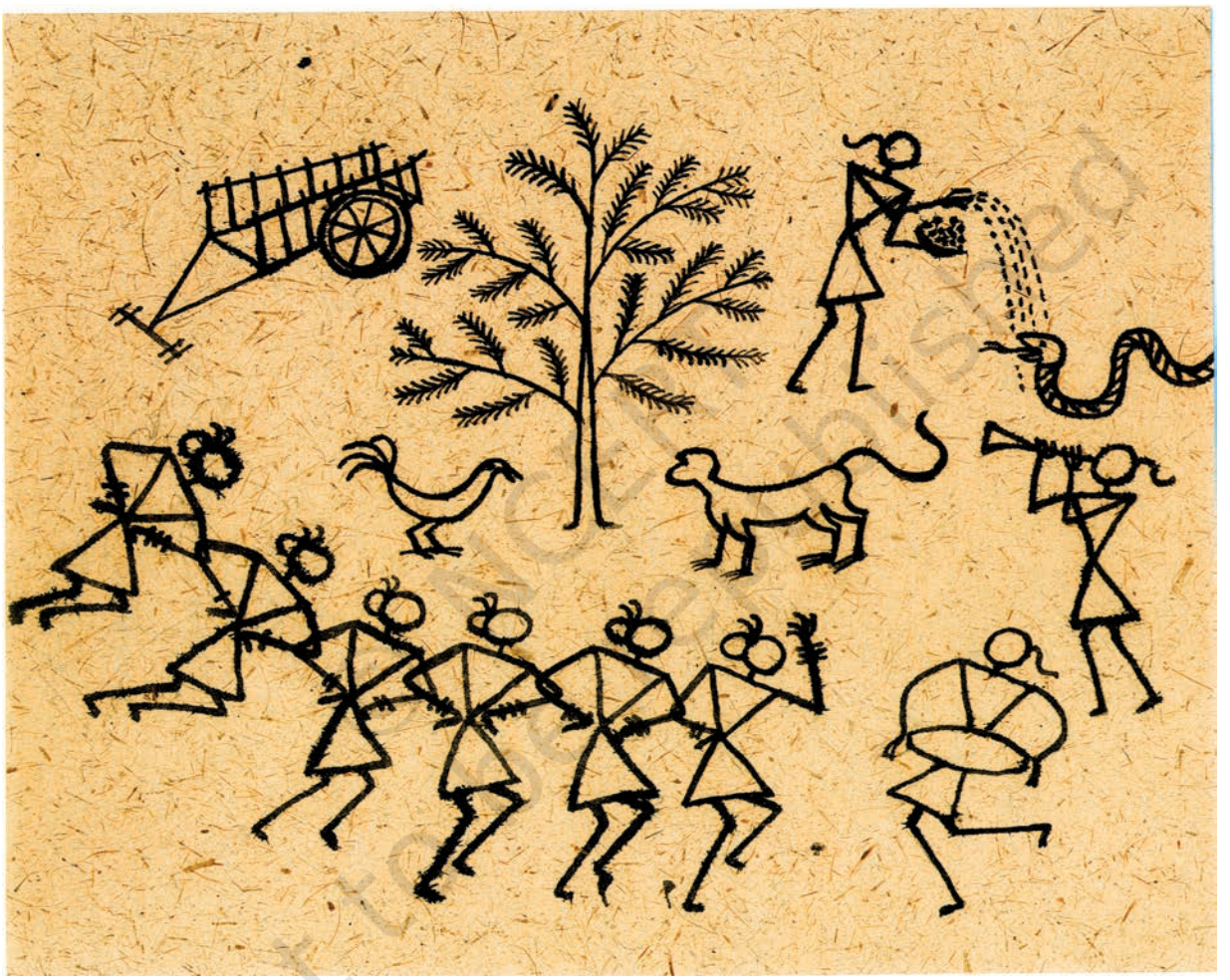

Nancy saw these pictures made by folk artists.

- Look for different types of lines — curved, standing, slanting and sleeping.

- Draw some more pictures like these.