13 How many

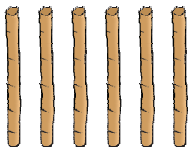

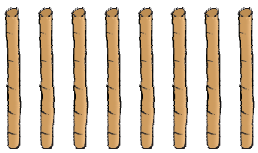

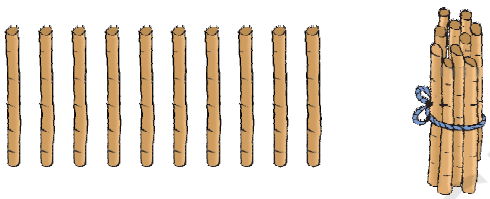

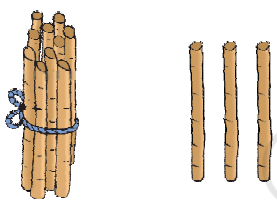

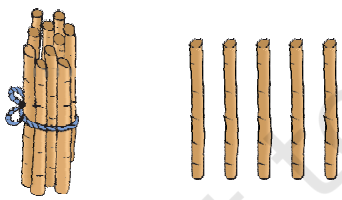

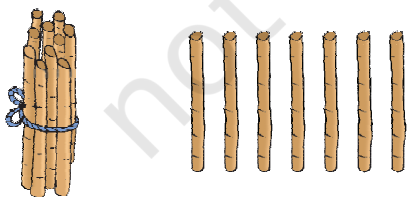

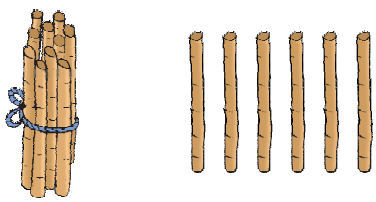

Write the number of sticks.

© NCERT not to be republished

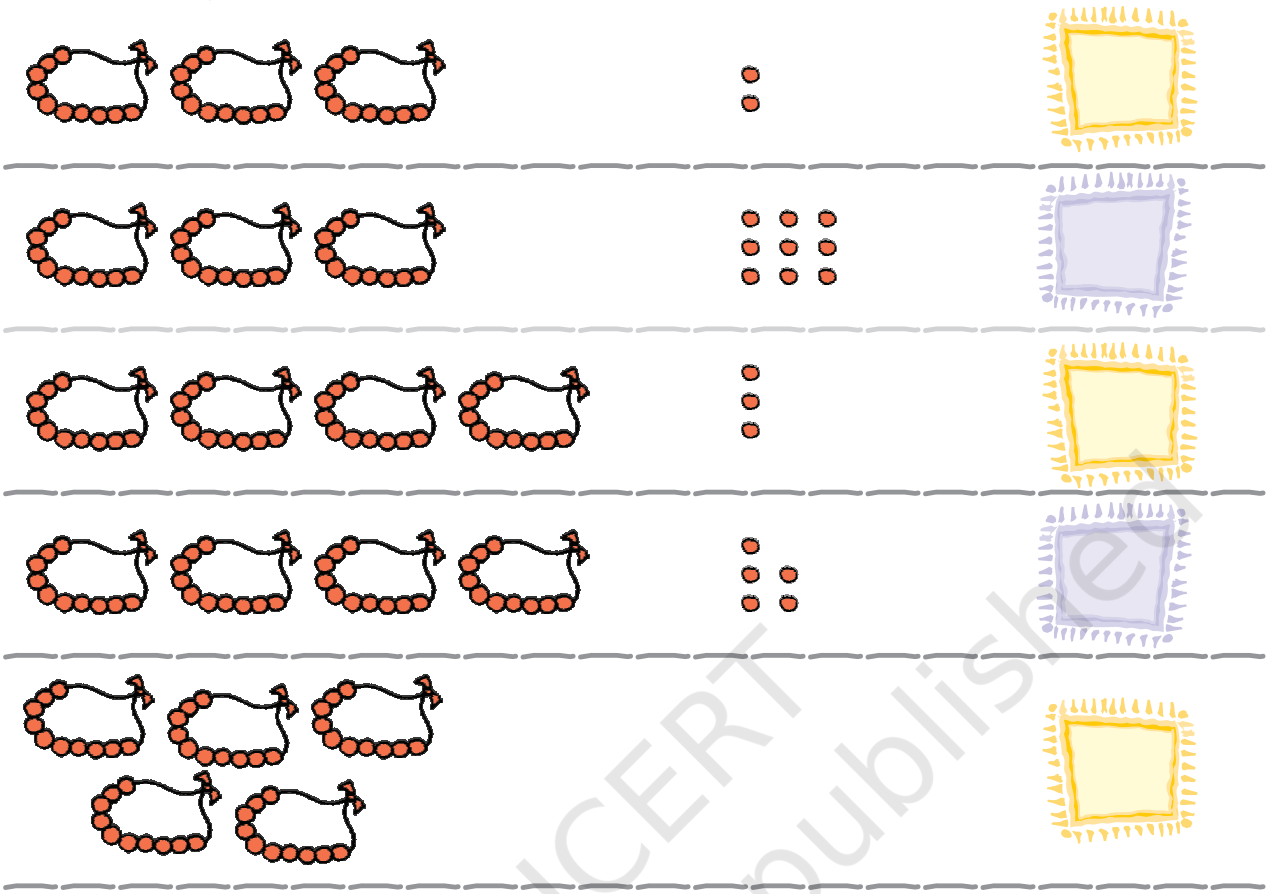

How many beads?

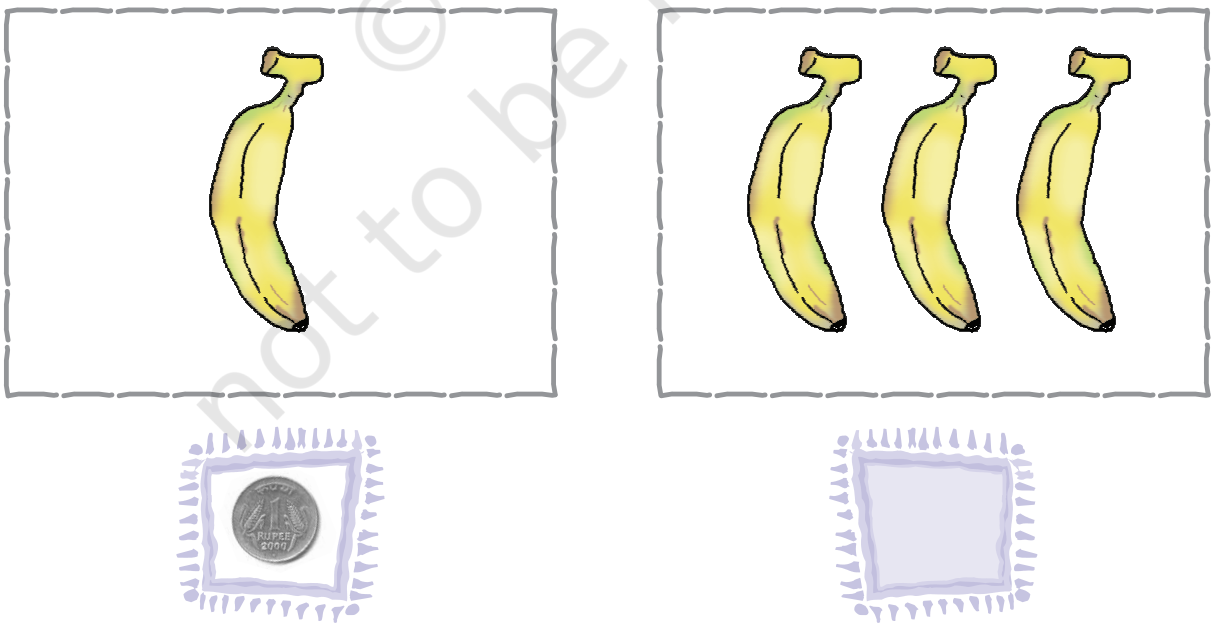

How much will the bananas cost?

© NCERT not to be republished

Give number name

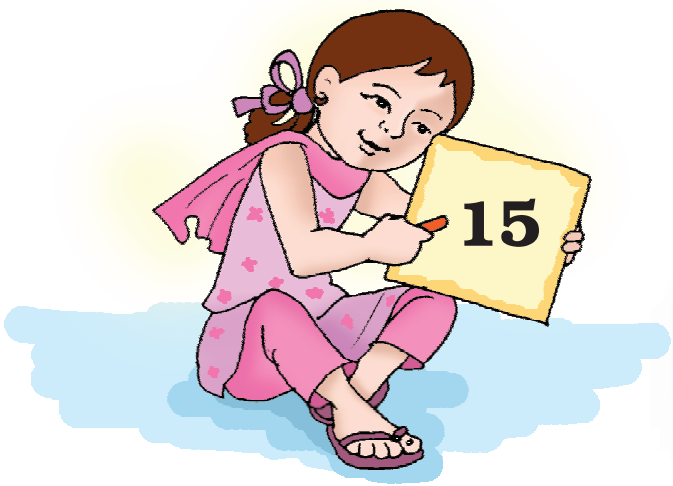

How many tens

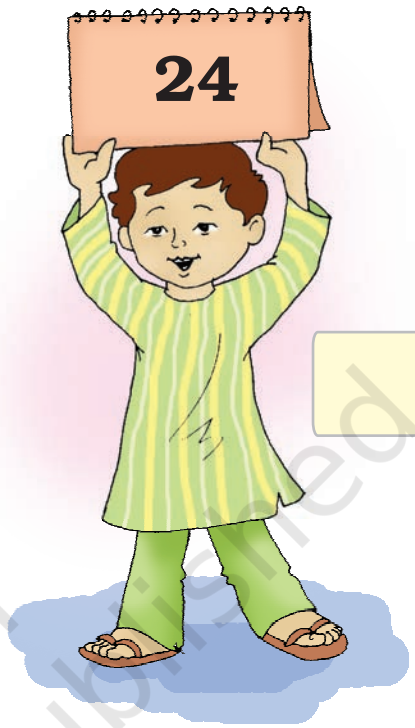

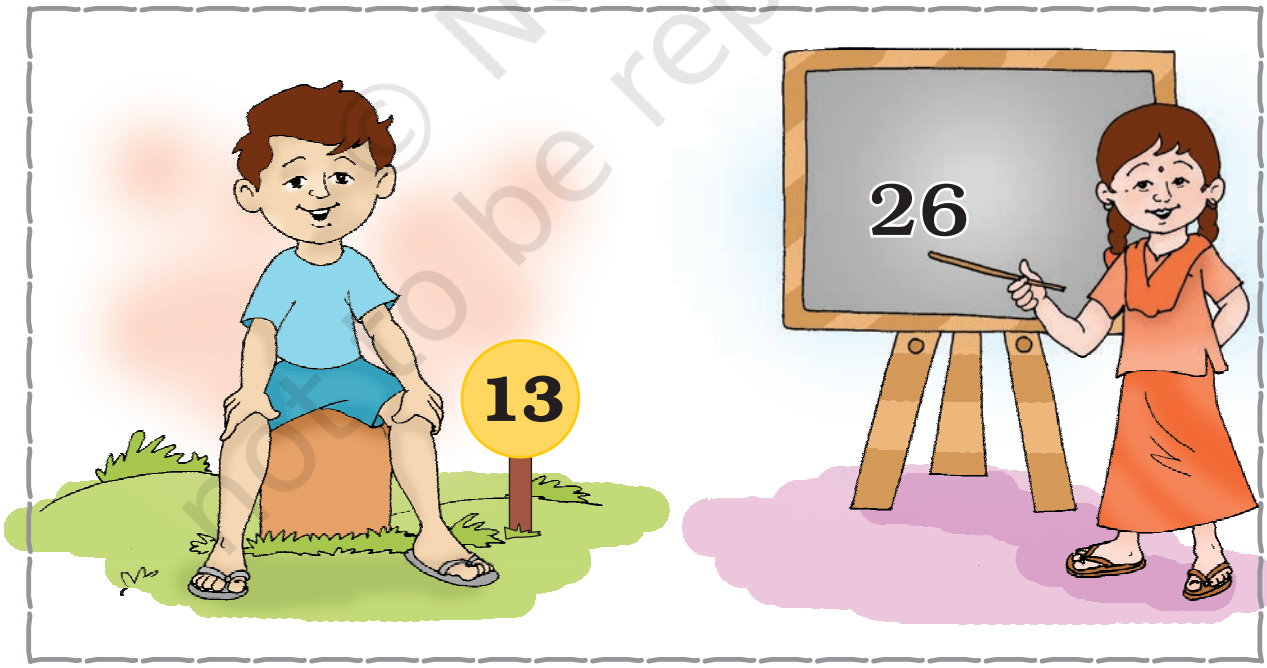

Which is the bigger number?

© NCERT not to be republished

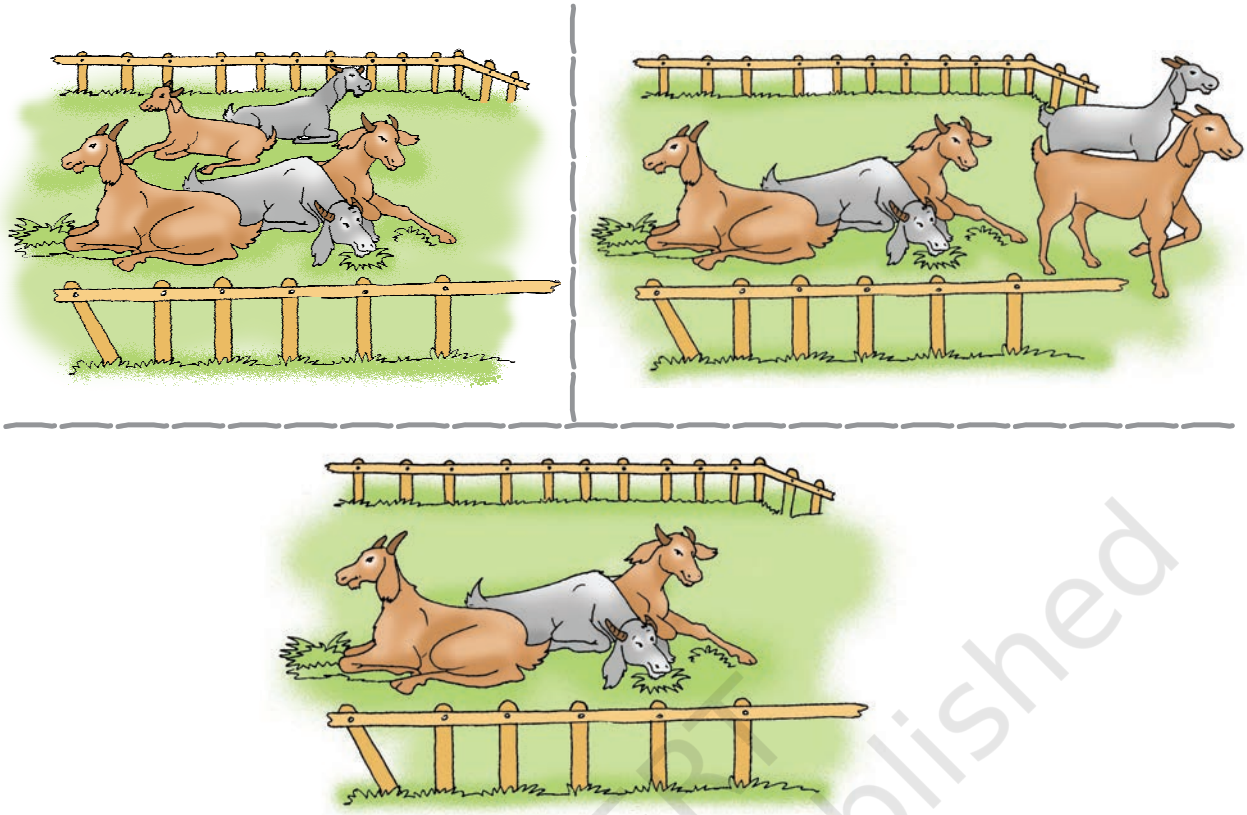

Develop a story on the pictures and narrate in the class.

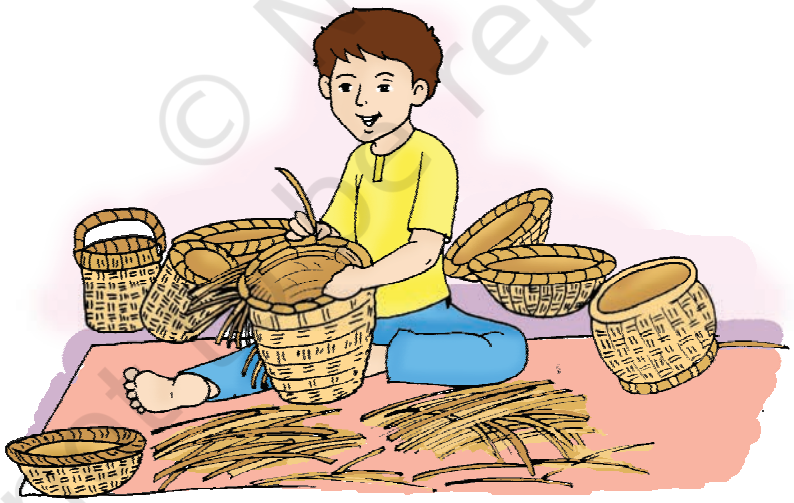

Billu

© NCERT not to be republished