MANUFACTURING INDUSTRIES

MAP/ PROJECT WORK

1.

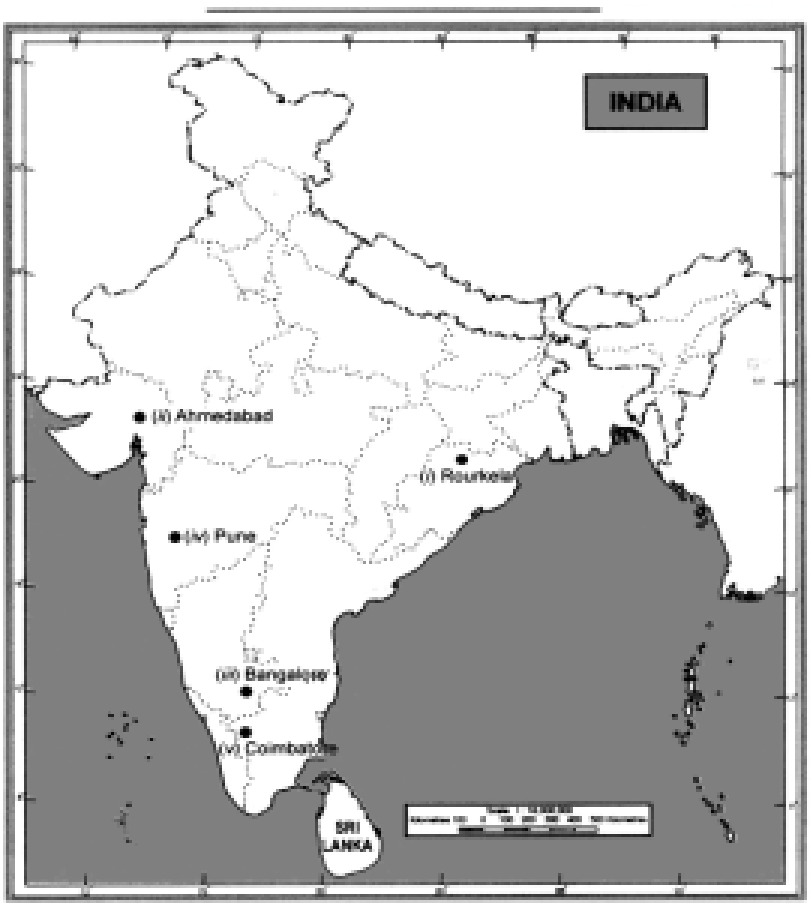

In the given outline map of India show the following appropriately.

(i) Rourkela (ii) Ahmedabad (iii) Bangalore (iv) Pune (v) Coimbatore.

2.

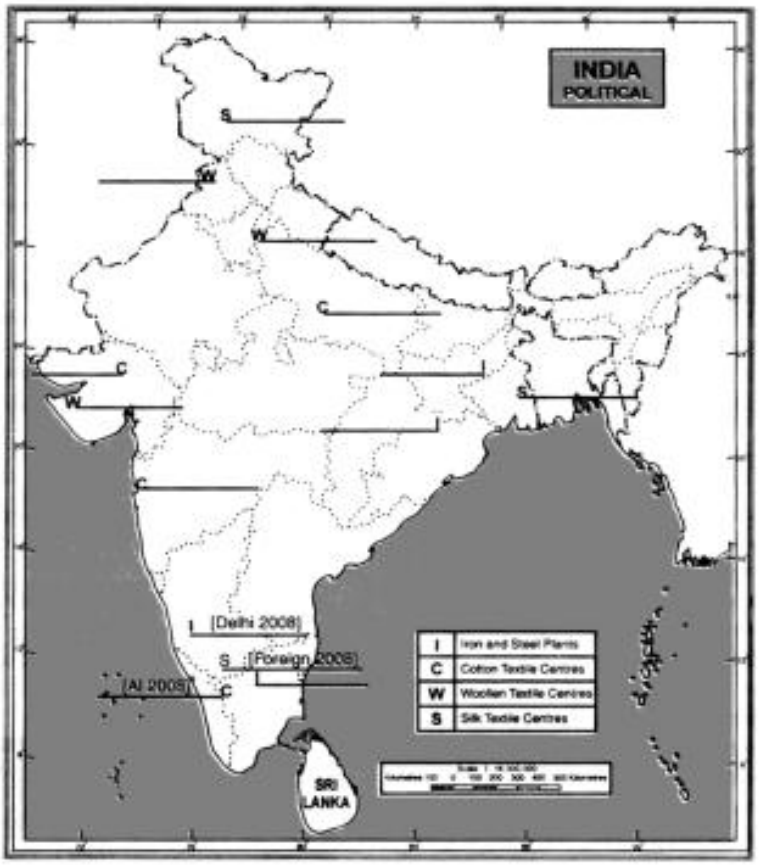

On the given political outline map of India some industries are shown. Identify these features with the help of the map key and write their correct names on the line market against each in the map.

INDIA
POLITICAL
I [Delhi 2008]
S [Foreign 2008]
[Al 2008]
SRI LANKA
I Iron and Steel Plants
C Cotton Textile Centres
W Woollen Textile Centres
S Silk Textile Centres

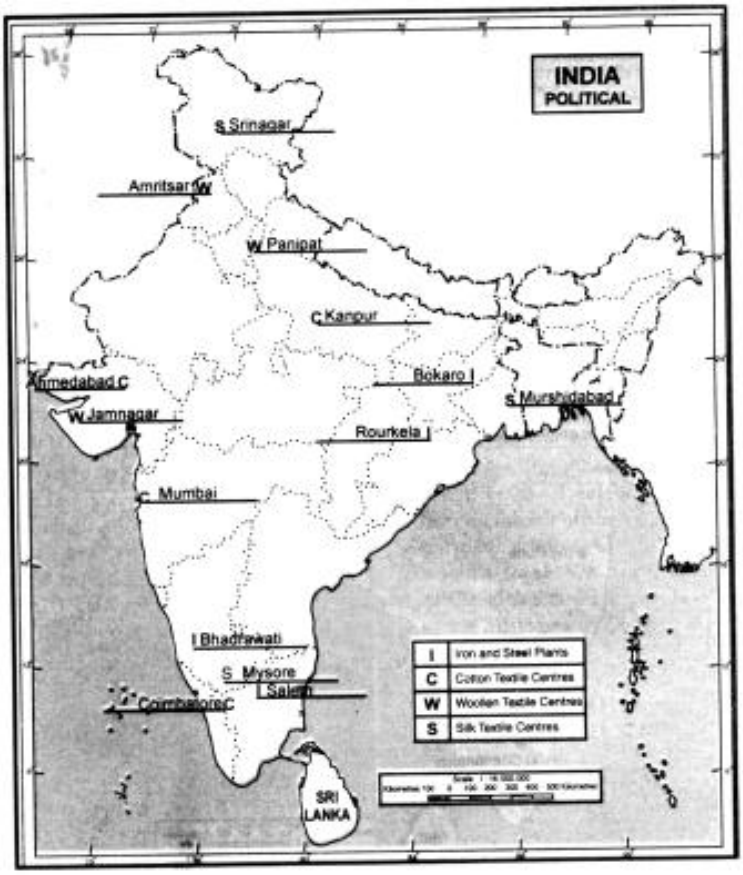
INDIA
POLITICAL
S Srinagar
Amritsar W
W Panipat
C Kanpur
Bokaro I
S Murshidabad
Rourkela I
Mumbai
I Bhadravati
S Mysore
Salem
Coimbatore C
SRI LANKA
I Iron and Steel Plants
C Cotton Textile Centres
W Woollen Textile Centres
S Silk Textile Centres

3.

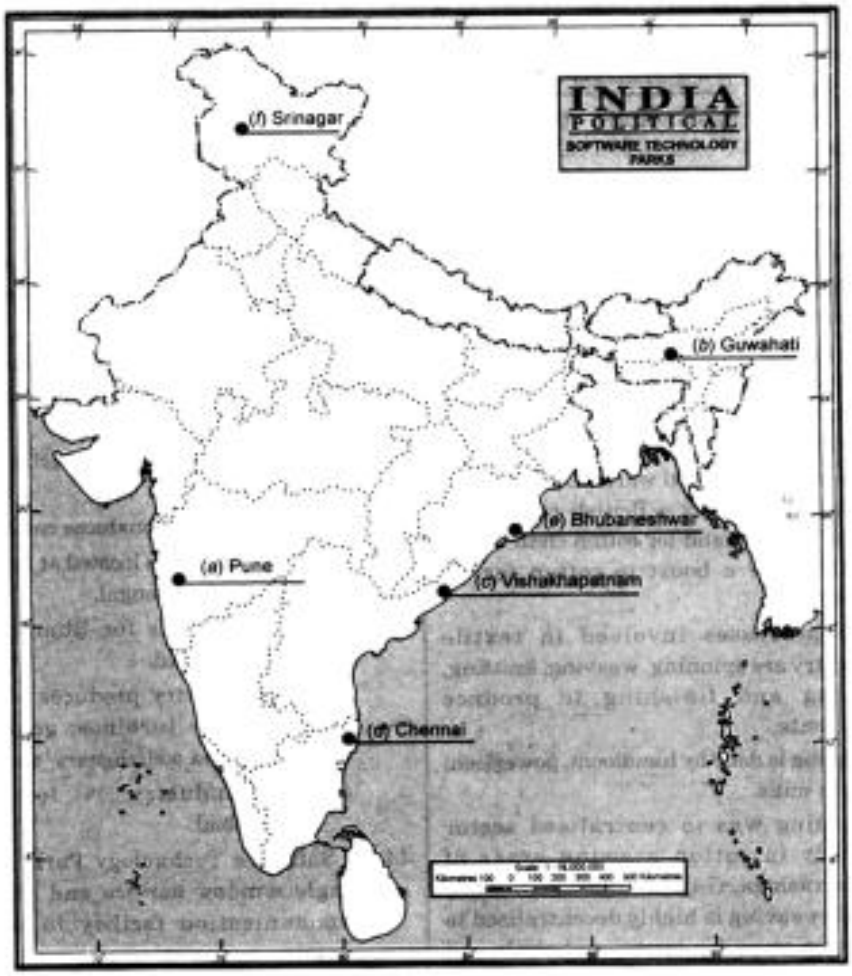

On the political outline map of India locate and label the following Software Technology Parks :

(a) Pune **[AI 2008]**

(b) Guwahati **[Foreign 2008]**

(c) Vishakhapatnam

(d) Chennai

(e) Bhubaneshwar

(f) Srinagar