Give And Take

Page No 90:

Question 1: Now you find how many necklaces and loose beads the other children take.

	Beads	*Necklace of 10 beads*	*Loose beads*
Razia	12		
Reema	17		
Aarif	24		
Sonu	35		
Simar	31		

Answer:

	Beads	*Necklace of 10 beads*	*Loose beads*
Razia	12		
Reema	17		
Aarif	24		
Sonu	35		
Simar	31		

Page No 92:

Question 1:

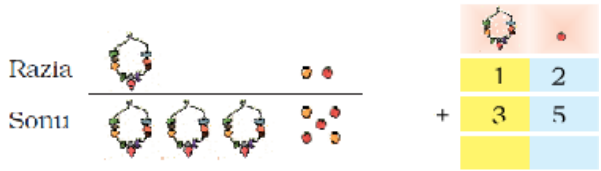

Practice Time

How many beads are taken by Razia and Sonu?

_____ beads are taken by Razia and Sonu.

Answer:

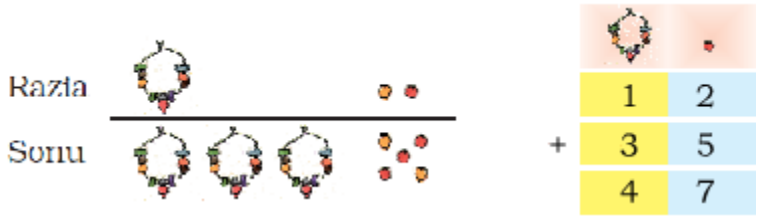

47 beads are taken by Razia and Sonu.

Page No 95:

Question 1: ***Add by writing and also without writing.***

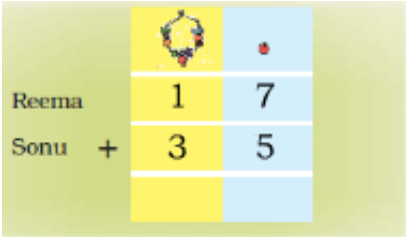

How many beads do they have together? (A)

_____ beads

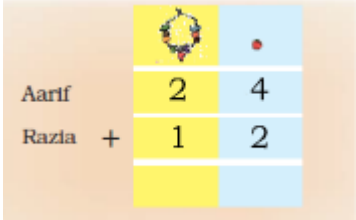

(B)

_____ beads

Answer:

A)

Reema	1	7
Sonu +	3	5
	5	2

<u>52</u> beads

B)

Aarif	2	4
Razia +	1	2
	3	6

<u>36</u> beads

Question 2:

How Many More Beads?

(A)

Sonu	3	5
Aarif –	2	4

Sonu has _____ more beads than Aarif.

(B)

Aarif	2	4
Razia –	1	2

Aarif has _____ more beads than Razia.

Answer:

Sonu	3	5
Aarif −	2	4
	1	1

Sonu has 11 more beads than Aarif.

Aarif	2	4
Razia −	1	2
	1	2

Aarif has 12 more beads than Razia.

Page No 98:

Question 1:

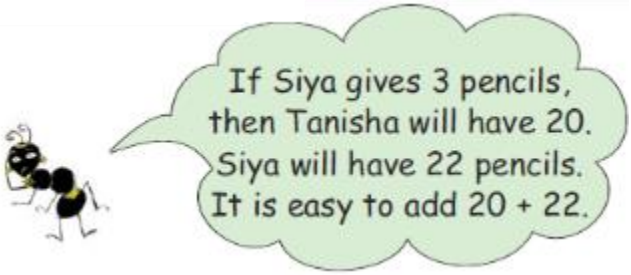

Tanisha has 17 pencils. Siya has 25 pencils. How many pencils are there in all?

Tanisha		
Siya +		

Answer:

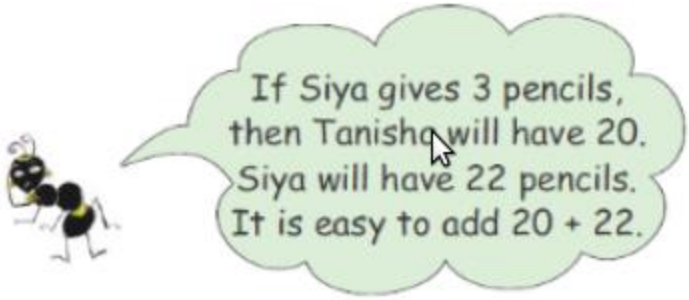

Tanisha		1	7
Siya	+	2	5

Tanisha		2	0
Siya	+	2	2
		4	2

In total, Tanisha and Siya have 42 pencils.

Question 2: In Muneeza's class, there are 13 English storybooks and 22 Hindi storybooks. How many storybooks are there in all?

	1	3
+	2	2

Answer:

English		1	3
Hindi	+	2	2
		3	5

There are 35 story books in the class.

Question 3: Sakshi had 23 fruits. She ate 15 fruits. How many fruits are left?

	2	3
−	1	5

Answer:

Number of fruits Sakshi had		2	3
Number of fruits eaten by Sakshi	−	1	5
		0	8

8 fruits are now left with Sakshi.

Question 4: Daljeet has 35 marbles. Arvind has 25 marbles. How many marbles do they have in all?

	3	5
+	2	5

Answer:

Daljeet		3	5
Arvind	+	2	5
		6	0

Daljeet and Arvind have 60 marbles in all.

Question 5: Nisha has 32 bangles. Sukhi has 16 bangles. How many more bangles does Nisha have?

	3	2
−	1	6

Answer:

Nisha		3	2
Sukhi	−	1	6
		1	6

Nisha has 16 more bangles than Sukhi.

Page No 99:

Question 1:

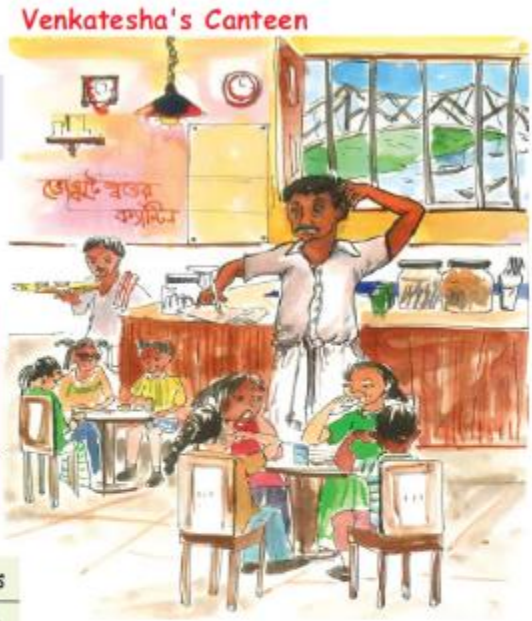

Help Venkatesha to make the bills.

	Rupees
Dosa	23
Uthappam	28
Total	

	Rupees
Idli	15
Coffee	8
Total	

	Rupees
Dahi Vada	25
Chilli Rice	18
Total	

	Rupees
Soup	27
Noodles	15
Total	

Answer:

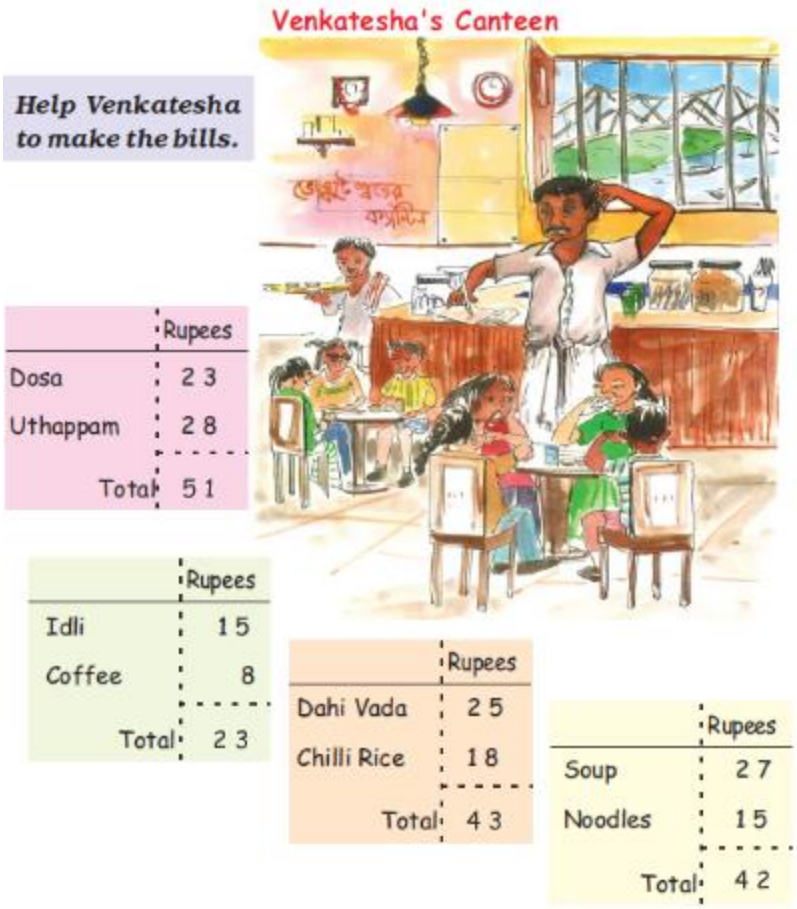

Page No 103:

Question 1:

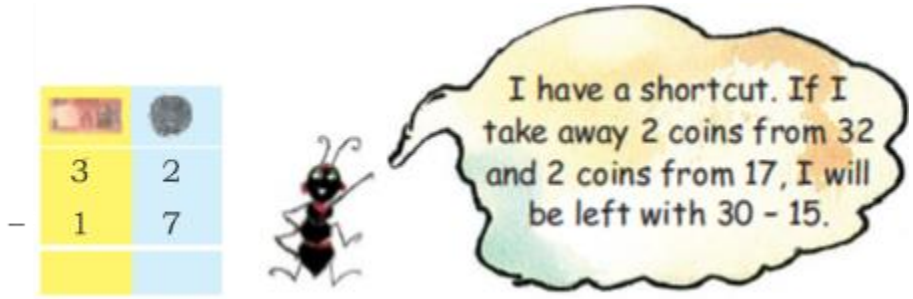

Shekhar has 32 rupees. He bought a ball for 17 rupees. How much money is left with him?

Answer:

	3	2
−	1	7
	1	5

Shekhar is now left with 15 rupees.

Question 2:

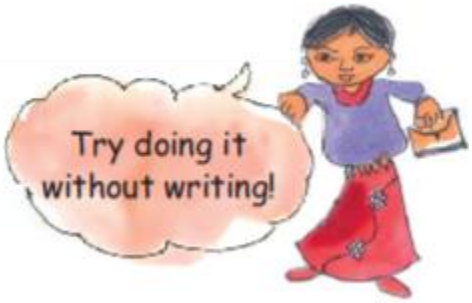

Soni bought biscuits for 24 rupees and a packet of chips for 16 rupees. How much money will she pay?

	2	4
+	1	6

Answer:

	2	4
+	1	6
	4	0

Another way to do this addition without writing is to add 1 in 24 and subtract 1 from 16 as it is easier to add 25 and 15.

	2	5
+	1	5
	4	0

She will pay 40 rupees for biscuits and packet of chips.

Question 3:

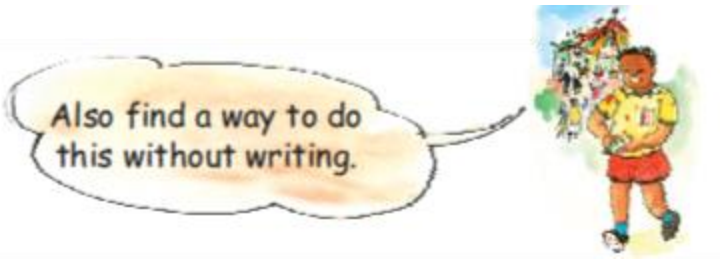

Fantoosh had 64 rupees. He spent 39 rupees at the fair. How much money is left with him?

	6	4
−	3	9

Answer:

	6	4
−	3	9
	2	5

Another way to do this without writing is to add 1 in both 64 and 39, as it is easier to subtract 40 from 65.

	6	5
−	4	0
	2	5

Fantoosh is now left with 25 rupees.