My Funday

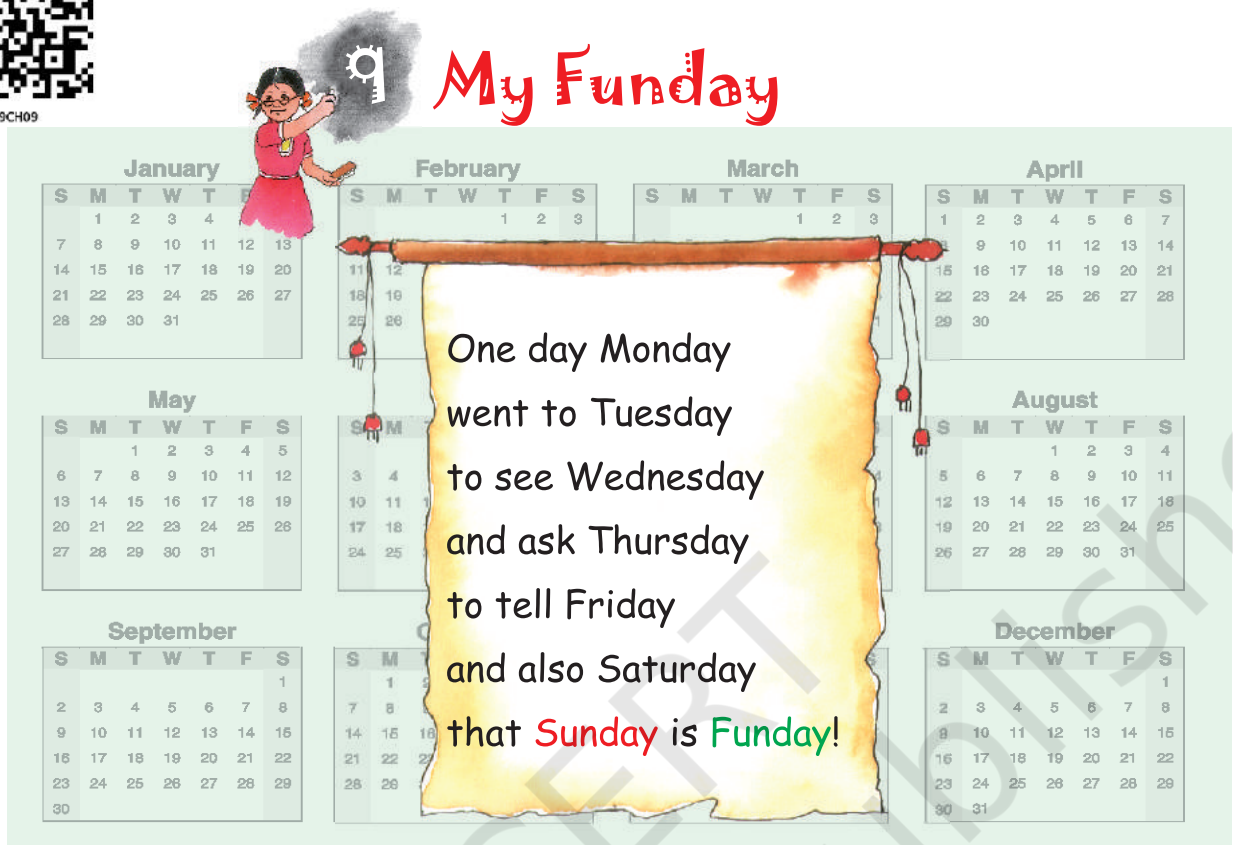

- Is Sunday a funday for you?
- Monday is happy to be the first day of the week. Now you tell —
  - a) The third day of the week is _____.
  - b) The fifth day of the week is _____.
  - c) The second day of the week is _____.
  - d) The last day of the week is _____.
- Which day will come
  - a) After Sunday? _____
  - b) Before Sunday? _____

While doing this chapter, the use of a calendar would be helpful. Encourage children to refer to a calendar to identify the order of days in sequence.

© NCERT not to be republished

c) After Wednesday? _____

d) Before Wednesday? _____

e) 2 days after Sunday? _____

f) 4 days after Wednesday? _____

g) 7 days after Monday? _____

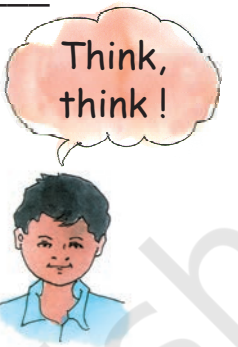

- Which day do you like most? Why?
- What is the day today? _____
- Which day was it yesterday? _____
- Which day will it be tomorrow? _____
- Which day will it be the day after tomorrow? _____
- Which day was it the day before yesterday? _____

Teacher-Teacher

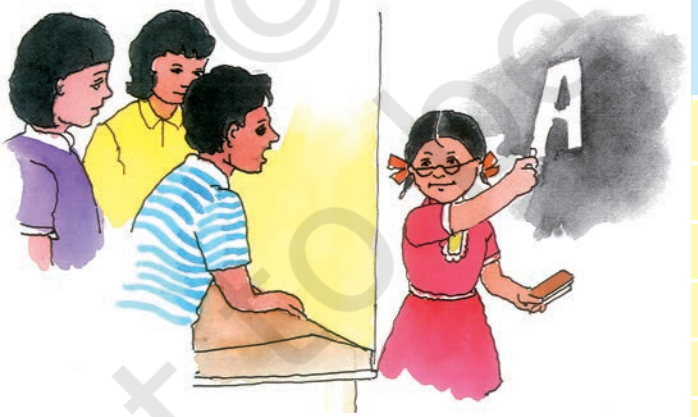

Some children of Class II–A love to play "Teacher-Teacher". They have decided to take turns in playing the teacher's role.

Day	*Who will play teacher's role*
Monday	Vaibhav
Tuesday	Alpana
Wednesday	Gaurav
Thursday	Gurpreet
Friday	Deepak
Saturday	Rehnuma

© NCERT not to be republished

Now fill in the blanks –

a) _____ will be the teacher the day after Friday.

b) _____ will play the teacher's role on the day before Tuesday.

c) Gaurav will play the teacher's role on the day after _____.

d) Deepak will play the teacher's role on the day before _____.

Games Every Day?

Time Table of II-A

Day \ Period	1	2	3	4	5	6
Monday	Hindi	Maths	Games	English	E.V.S	Music
Tuesday	Hindi	Maths	Drawing	English	E.V.S.	Library
Wednesday	Hindi	Maths	Games	English	E.V.S.	Library
Thursday	Hindi	Maths	Drawing	English	E.V.S.	Music
Friday	Hindi	Maths	Games	English	E.V.S.	Music
Saturday	Hindi	Maths	Drawing	English	E.V.S.	Library

© NCERT not to be republished

Look at the time table of Class II-A and fill in the table:

Period	*On which days?*
Drawing	
Music	
Games	
Library	

✿ *In Your Class*

a) On which days do you have a games period? _____

b) How many children would like to have a games period every day? _____

c) What games do you play in your games period? _____

d) On which days do you have a drawing period? _____

e) Do you have a music period? _____
If yes, on which days? _____

f) Which day of the week do you like best at school? _____

© NCERT not to be republished

Favourite Month

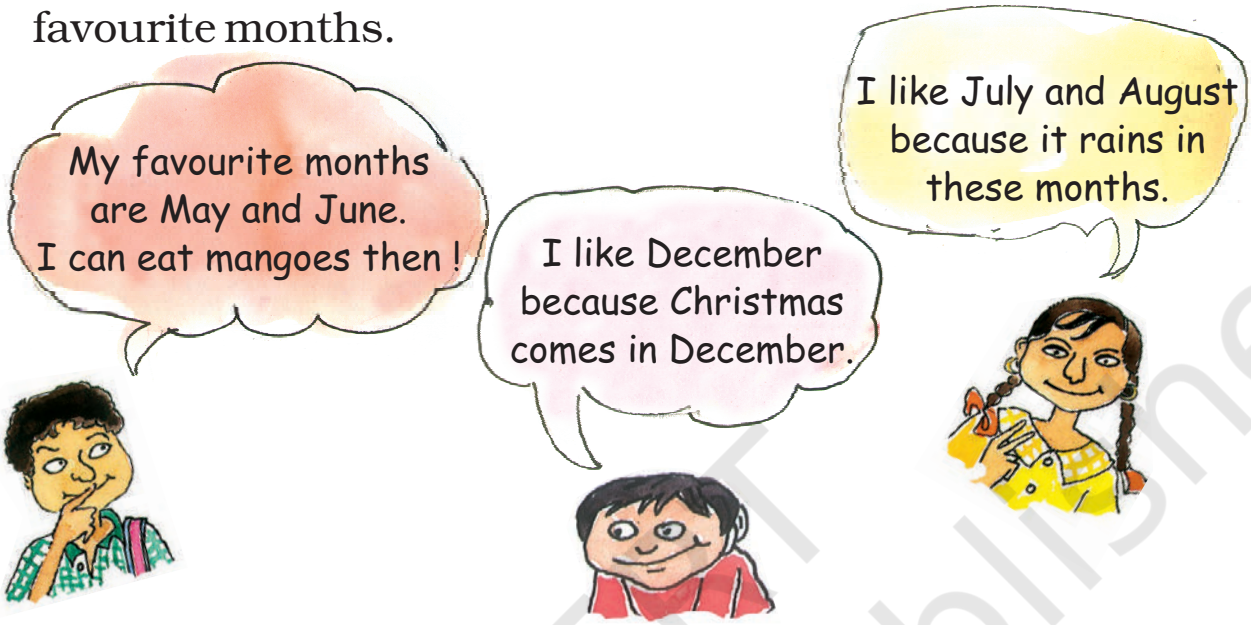

One day Sona, Arjun and Zeba were talking about their favourite months.

- Which month do you like best? _____

  Why? _____

- Draw what you like to do in your favourite month.

© NCERT not to be republished

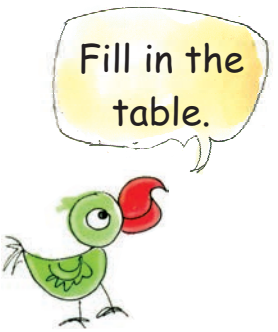

What I like best	*Months in which it comes*
Fruit _____	_____
Vegetable _____	_____
Flower _____	_____

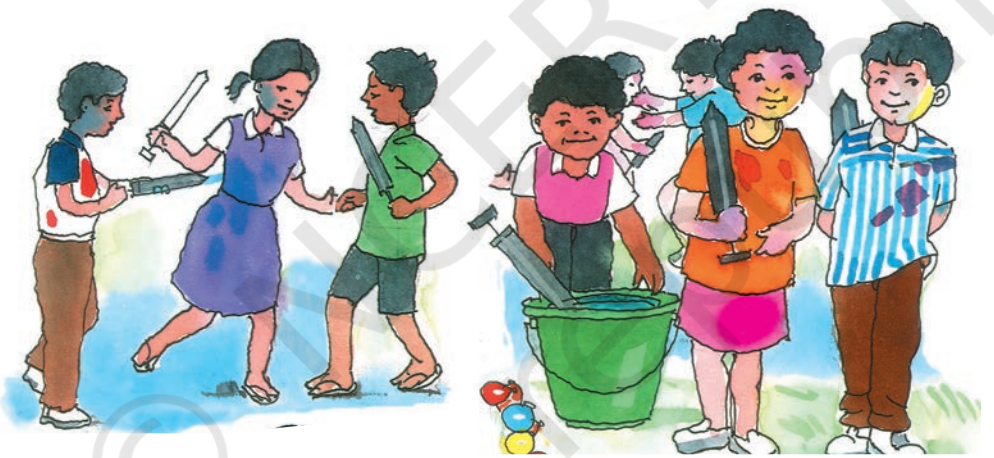

✿ Write the names of five festivals that you or your friends celebrate. Also, write the months in which these festivals come.

Name of the festival	*Month in which it comes*

© NCERT not to be republished

✿ Draw a scene of any of the festivals.

✿ Names of some of the months are missing in the list given below. Fill in names of those months.

January, February, _____, April, _____, June, _____, August, September, October, _____, December.

✿ Look at the calendar to find out

a) Which is the first month of the year? _____

b) Which month comes after March? _____

c) Which month comes before August? _____

d) Which is the last month of the year? _____

© NCERT not to be republished

February is Different

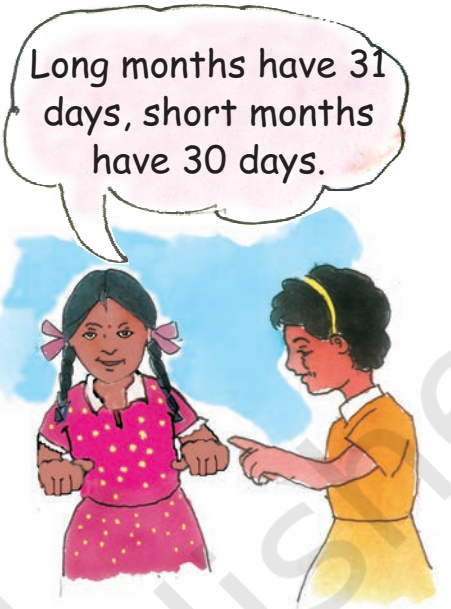

4 months have thirty days

7 months have thirty-one

February is the shortest month

In some years it jumps for fun.

Look at a calendar to find out:

- Which months have 30 days?

  _____

- How many months have 31 days? _____
- How many days are there in February? _____
- How many days together are there in May and June? _____
- How many Sundays are there in July? _____
- What is the day on your birthday? _____

Find Out

How many days do you get for your summer holidays? _____

How many winter holidays do you have? _____

The picture shows a popular way to remember long and short months. Starting with January, the long months sit on the knuckles, while short months are in the spaces between.

© NCERT not to be republished

Blow Hot, Blow Cold

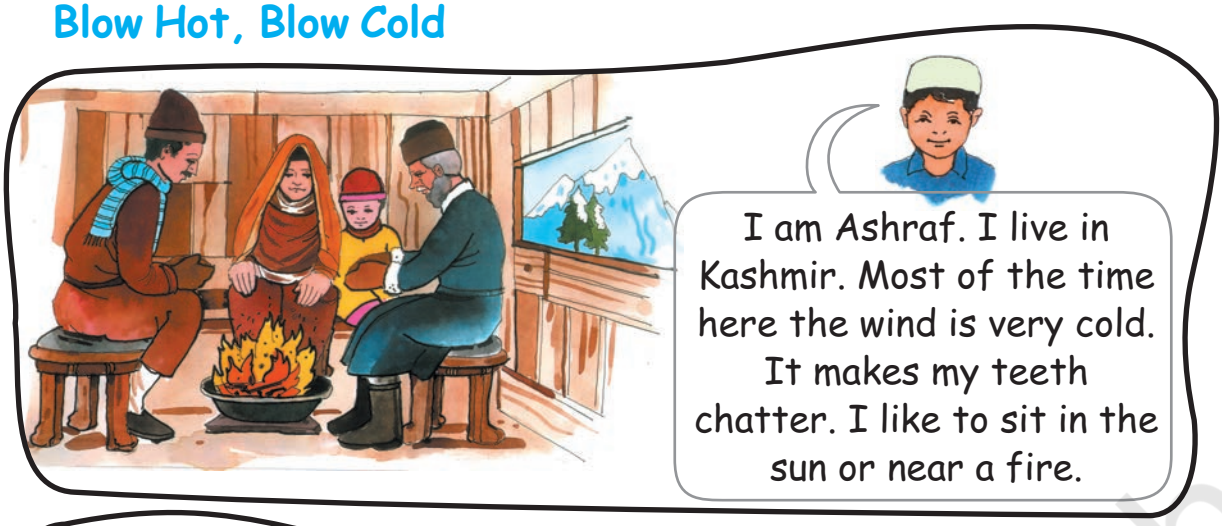

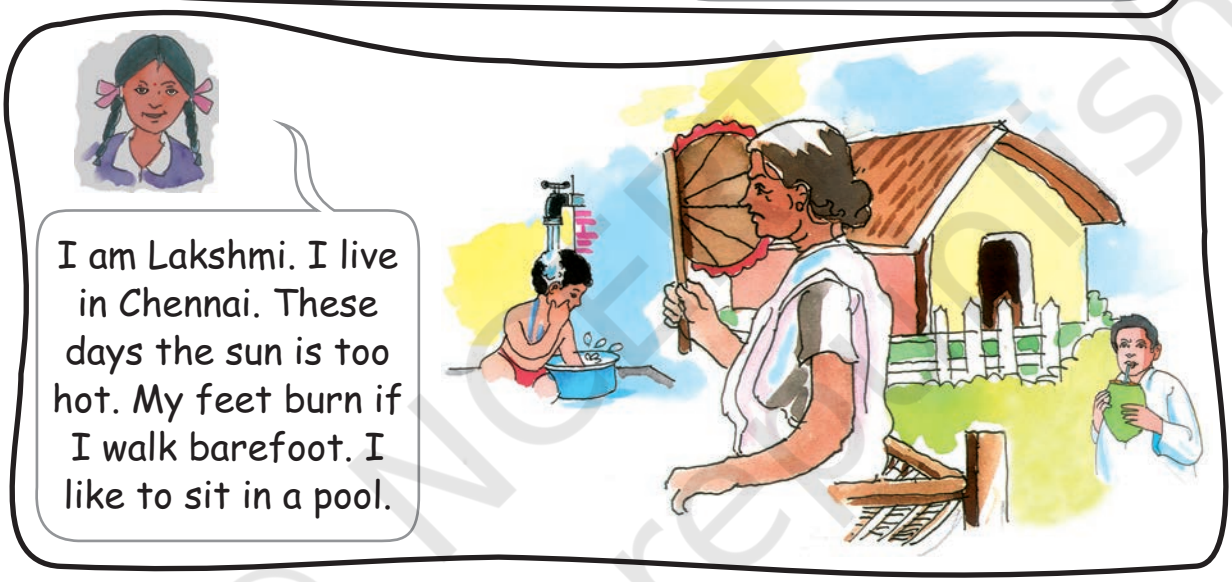

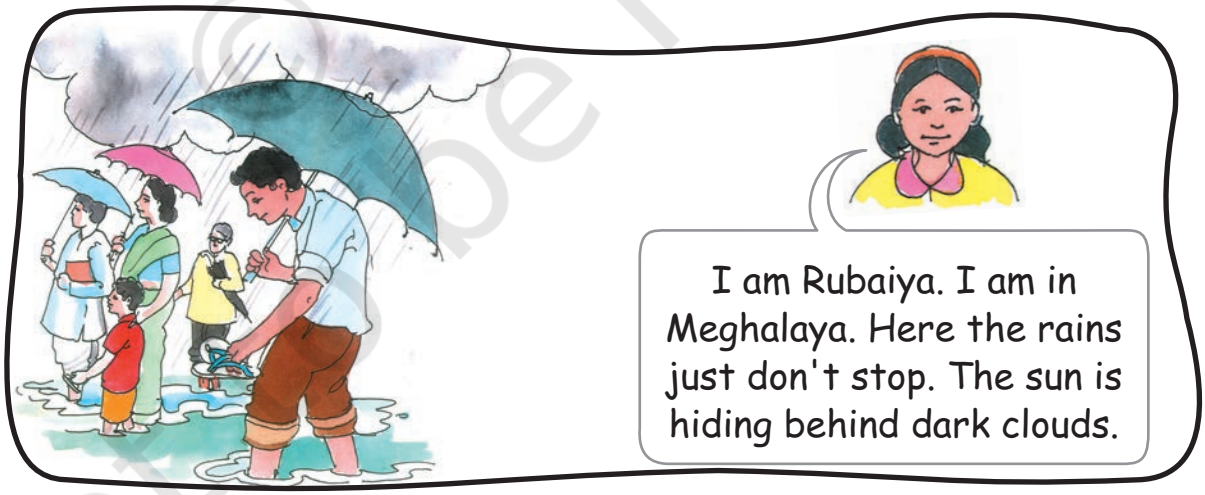

Encourage children to share their own experiences about different seasons.

© NCERT not to be republished

1) Have you ever felt —

a) Your teeth chattering due to cold? Yes/No

b) Your feet feel hot on walking barefoot? Yes/No

c) Name one month when you can easily walk barefoot. _____

2) a) Have you seen it raining for many days? Yes/No

b) In which month does it rain the most in your area?

_____

3) a) Which are the hottest months in your area?

_____

b) Which are the coldest months in your area?

_____

4) Which fruits and vegetables are seen a lot in the market in these months? Write or draw:

May-June		*December-January*	
Fruits	*Vegetables*	*Fruits*	*Vegetables*

© NCERT not to be republished