10

Pattern

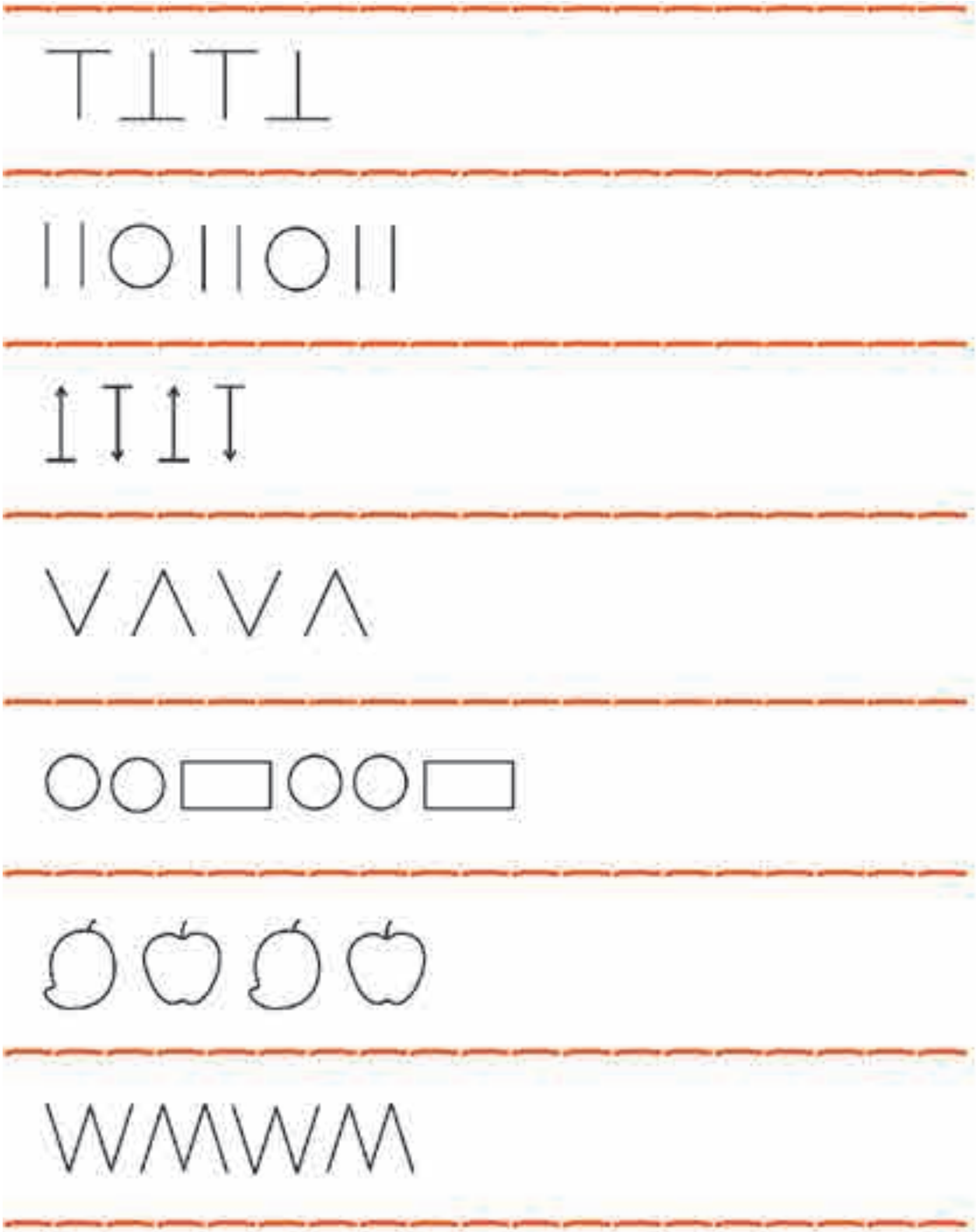

Extend the sequence

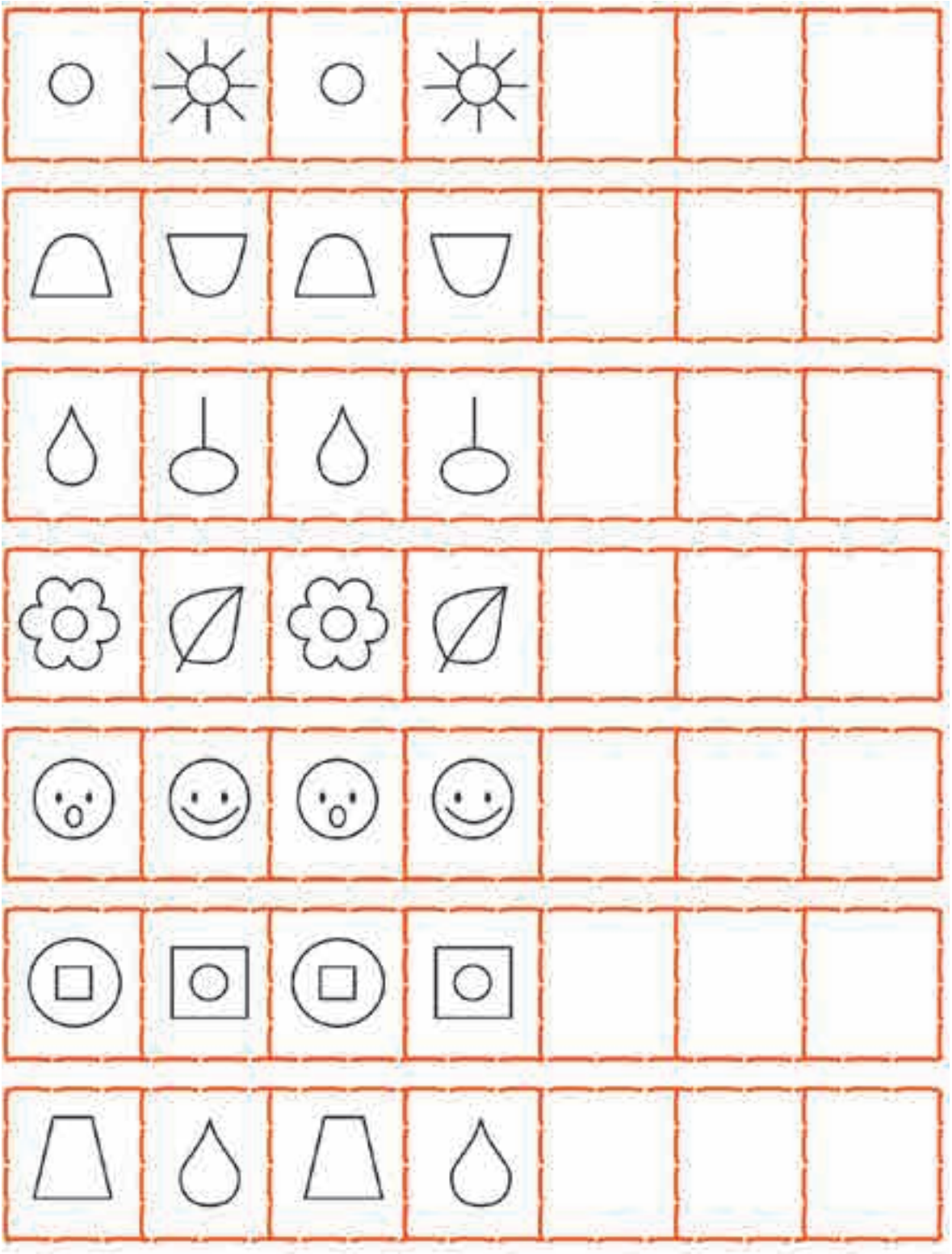

What comes next in the sequence?

Patterns in Shape

Fill in the boxes in sequence.

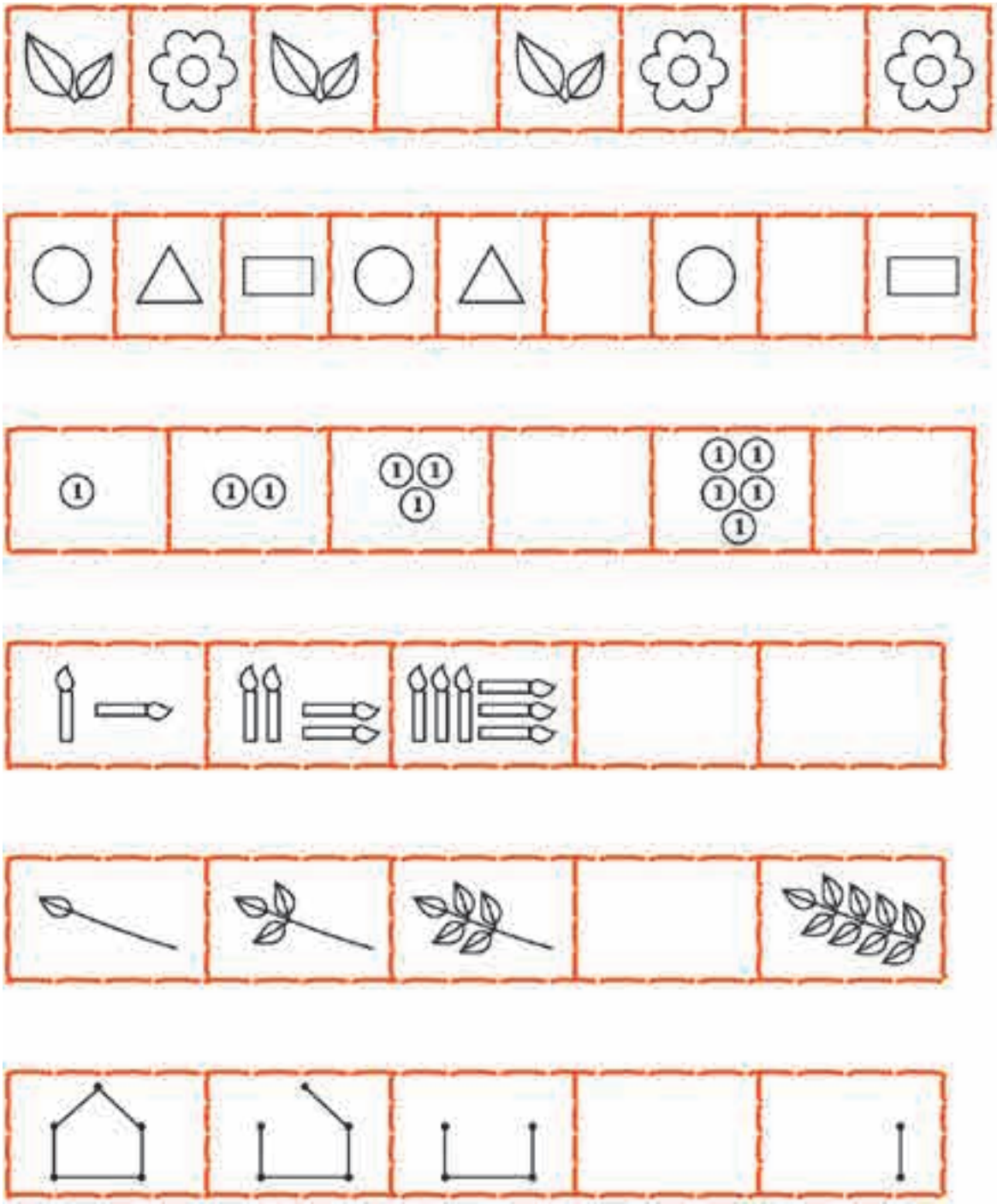

Study the pattern and fill in the missing numbers.

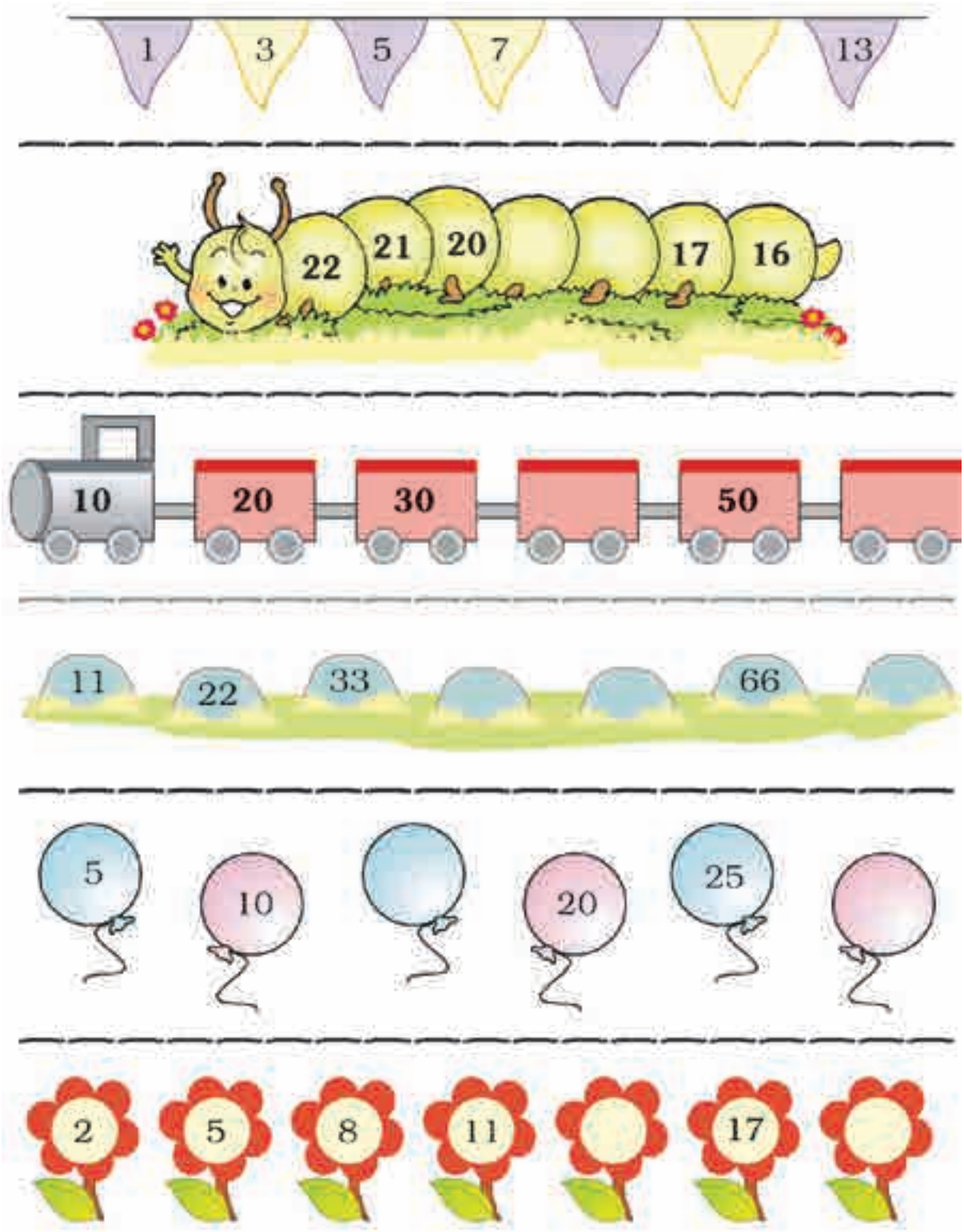

Complete the pattern.

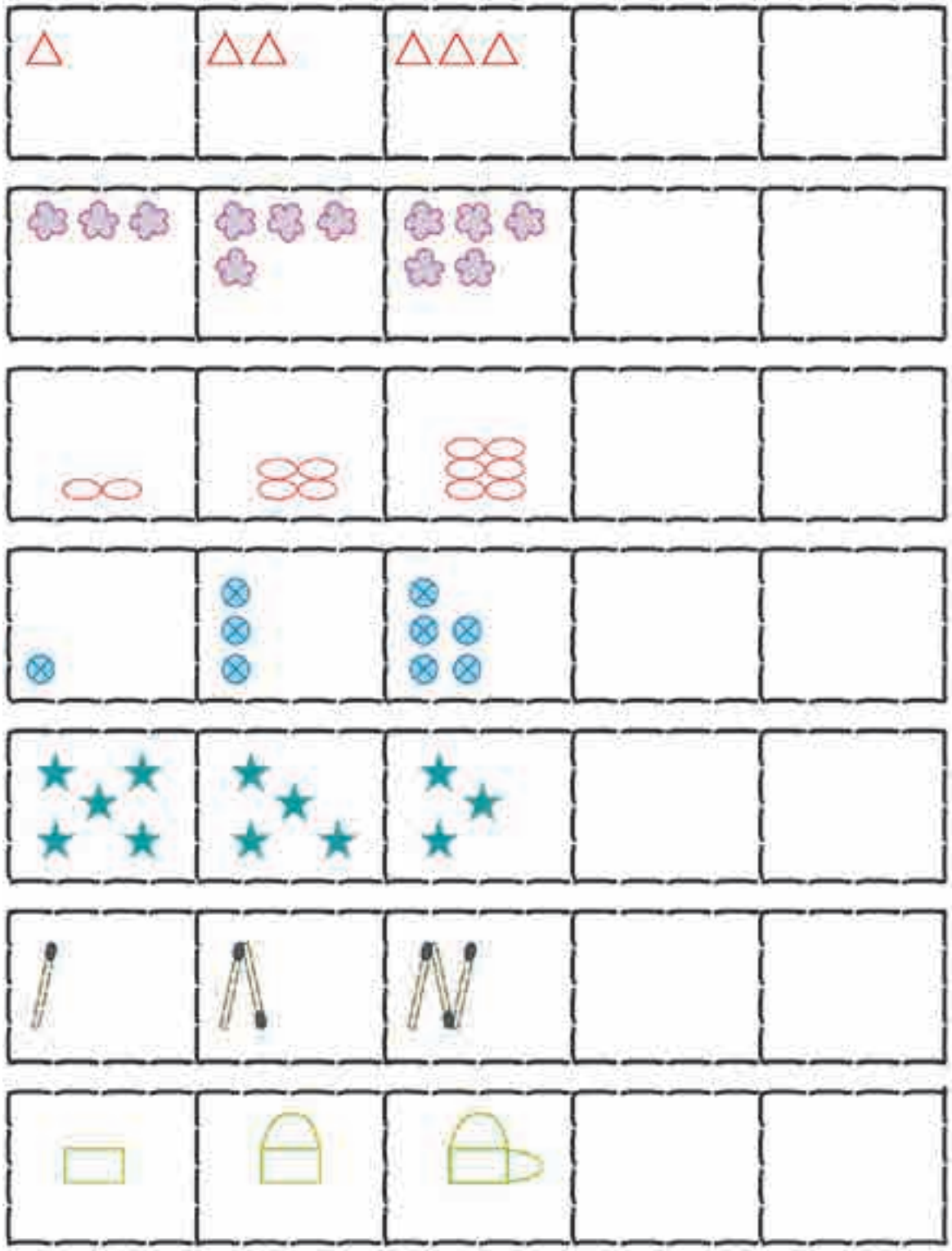

Complete the pattern.

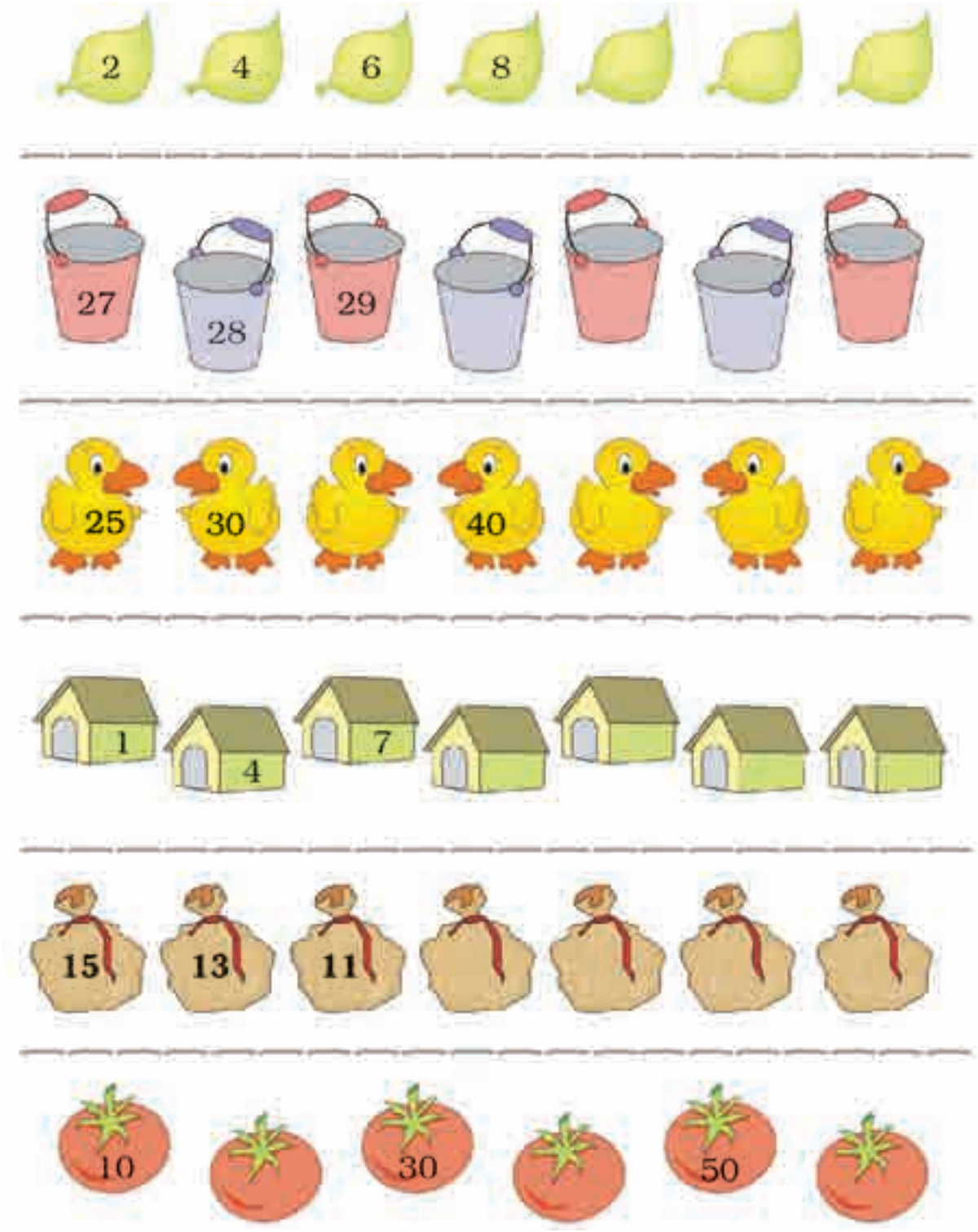