Chapter – 1

Geometry

Ex 1.1

Question 1.
Write the shape of the patterns present in the picture given below

(i)

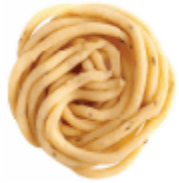

Answer:
Spiral

(ii)

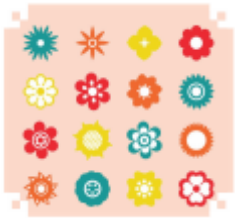

Answer:
Circle

Question 2.

(i)

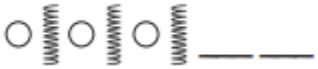

Answer:

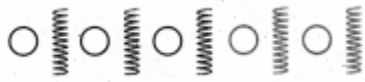

(ii)

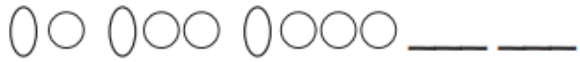

(iii)

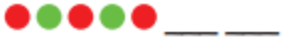

Answer:

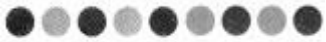

(iv)

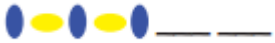

Answer:

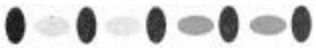

Question 3.
Draw simple rangoli. Use your own creativity to fill them.

Answer:

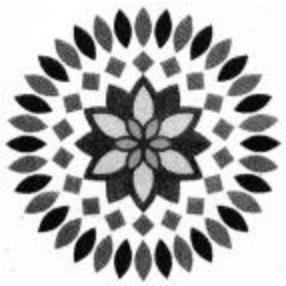

InText Questions

Complete the patterns using the given shapes and shade with your own colour.

(i)

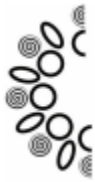

Answer:

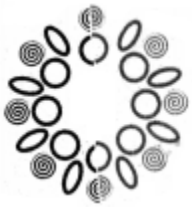

(ii)

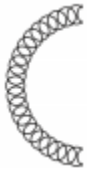

Answer:

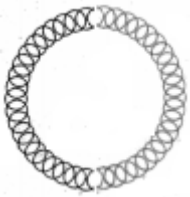

(iii)

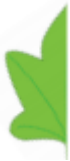

Answer:

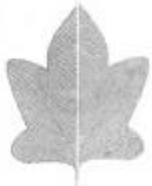