HIGHER SECONDARY SECOND YEAR ZOOLOGY PRACTICALS

Zoology Practical Manual
General Instruction

In order to get maximum benefit and good training it is necessary for the students to follow the following instructions.

1. The students must attend all practical classes. Each experiment in practicals has got important relevance to theory subjects.
2. Bring this practical manual to your practicals class.
3. Bring the following objects to the practicals class – Pencils (HB), Pen, Eraser, a scale and a small hand towel.
4. Record the title, date and findings of the experiment in the observation note book.
5. Carefully listen to the instructions given by your Teacher.
6. While observation slides or models draw the structure of the specimen as you see it neatly in your observation note book. Use pencil for drawing.
7. While doing experiments neither consult your neighbours nor look into their readings or observations.
8. If the object under the microscope remains without proper focusing immediately bring it to the notice of the Teacher.
9. Do not touch or lift the models or equipments kept for your identification.
10. **Diagrams to be drawn for Prepared slides only in the record note. Relevant photographs can be collected and pasted for the other sections.**

XII Std Zoology Practical EM.indd 250 12/15/2021 10:52:38 AM

CONTENT

S.No	EXPERIMENTS	Page No
1	Fermentation by yeast	252
2	Determination of colour and pH in the given water samples	253
3	Marking of Wildlife Sanctuary and National parks in India map	254
4	Human Mendelian traits	257
5	ABO blood grouping - Demonstration Experiment	258
	A & B - PREPARED SLIDES	
6	Human Sperm	259
7	Human ovum	259
8	Paramecium – conjugation	260
9	*Entamoeba histolytica*	260
10	Thymus – T.S	261
11	Lymph node – T.S	261
	C -PRESERVED SPECIMENS	
12	Mutualism – Sea anemone on hermit crab	262
13	Commensalism – Sucker fish (Echeneis) on shark	262
	D -PICTURES	
14	tRNA	263
15	Homologous organs	263
16	Analogous organs	264
17	Animal cloning - Dolly (Sheep)	264
18	Human insulin production - Flowchart	265
	E -GENETICS - KARYOTYPING	
19	Normal Human karyotype	265
20	Autosomal Anomaly – Patau's Syndrome	266
21	Sex Chromosomal Anomaly – Turner's Syndrome	266
	F -PEDIGREE ANALYSIS	
22	X – Linked Disease – Haemophilia	267
23	Autosomal Disease – Sickle cell anemia	268
	PROJECT WORK	
1	Determine the universality of variations by studying thumb impressions in a given population	269
2	Study the effect of a local industry on the environment	269
3	Study the ecological role of some insects and birds in a given locality	269
4	Visit to a zoological park/wildlife sanctuary in your locality	269
5	Visit to a nearby aquatic habitat	269

XII Std Zoology Practical EM.indd 251 12/15/2021 10:52:38 AM

EXPERIMENTS

1. FERMENTATION BY YEAST

AIM

To find the variation in the process of fermentation by yeast in the given samples I, II and III.

MATERIALS REQUIRED

- Glucose solution
- Palm sugar / Jaggery solution
- Jaggery with salt / starch solution
- Yeast solution
- Test tubes
- Delivery tube
- One holed rubber cork
- Lime water

PRINCIPLE

Fermentation is an anaerobic metabolic process accompanied with effervescence. During this process, sugar is converted into ethyl alcohol and CO_2. Yeast has an enzyme zymase which catalyses the fermentation process.

$$\underset{\text{Glucose}}{C_6H_{12}O_6} \xrightarrow[\text{Yeast}]{\text{Zymase}} \underset{\text{Ethyl alcohol}}{2C_2H_5OH} + 2CO_2$$

PROCEDURE

- Take 2ml of the given samples I, II and III in three clean test tubes (labelled as 1,2 and 3) respectively.
- Add 2ml of yeast solution in all the test tubes and plug the tubes with cotton wool.
- Wait while fermentation takes place and note the time taken.
- Appearance of effervescence in the test tube indicates that fermentation has taken place.
- Remove the cotton wool and pass the gas through a delivery tube into a test tube containing limewater.
- The lime water turns milky indicating that the gas evolved during fermentation is carbon dioxide.

OBSERVATION

SL.NO.	SAMPLE	TIME TAKEN	INFERENCE
1			
2			
3			

INFERENCE

The variation in the time taken for fermentation to take place in the different sugar solutions indicates that the simple sugars like glucose are fermented much quicker than the complex sugars.

PREPARATION OF YEAST SOLUTION

- 100ml of lukewarm distilled water + 10g of yeast granules.

XII Std Zoology Practical EM.indd 252 12/15/2021 10:52:38 AM

2. DETERMINATION OF COLOUR AND pH IN THE GIVEN WATER SAMPLES

AIM

To investigate the colour and pH in the given water samples I, II ,III and thereby determining the quality of water for consumption.

MATERIALS REQUIRED:

- pH paper and colour chart
- Water samples
- Dropper / glass rod
- Test tubes

PRINCIPLE

The colour of water sample ranges from colourless to green and yellowish brown depending upon the planktonic growth and suspended solids.

The pH of a solution is a measure of the concentration of hydrogen ions. The pH value can vary from 0 to 14. Solutions with a pH between 0 and 7 are acidic, while those with a pH between 7 and 14 are basic. pH 7 is considered neutral.

PROCEDURE

- Observe and tabulate the colour of the water samples I , II and III taken in test tubes against a white background.
- Take the three different water solutions in separate test tubes and label them.
- A piece of pH paper is dipped into the sample and compared with that of the colour on the pH chart.
- The approximate pH value of the samples is thus determined and the results tabulated.

OBSERVATION

SL.NO.	SAMPLE	COLOUR OF THE SAMPLE	pH OF THE SAMPLE
1	I		
2	II		
3	II		

INFERENCE

- The pH of the sample _____ is found to be _____. Since it is closer to the neutral pH, it is fit for consumption.

PRECAUTIONS

- Use only the standard colour chart supplied with the pH paper for assessing the pH value.
- Keep the pH strips away from chemicals.
- Either use fresh fine dropper or glass rod for each different sample, or wash the dropper or rod well with water every time.

XII Std Zoology Practical EM.indd 253 12/15/2021 10:52:38 AM

3. MARKING OF WILDLIFE SANCTUARY AND NATIONAL PARKS IN INDIA MAP

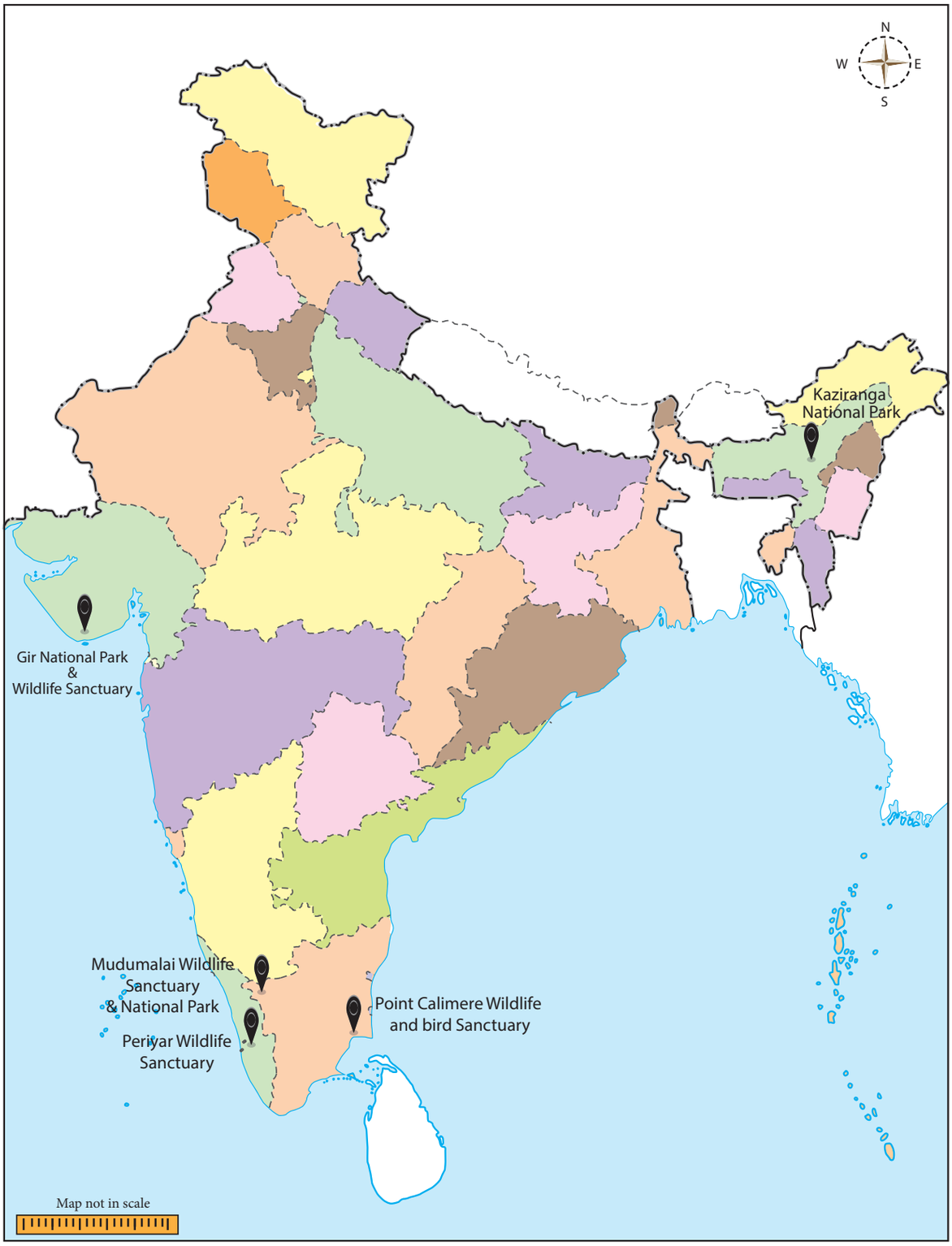

XII Std Zoology Practical EM.indd 254 12/15/2021 10:52:38 AM

3. MARKING OF WILDLIFE SANCTUARY AND NATIONAL PARKS IN INDIA MAP

Mark the given Wildlife Sanctuary and National Park in the given map of India .Write its location and significance.

1. KAZIRANGA NATIONAL PARK

LOCATION: Golaghat and Nagaon districts of Assam

SIGNIFICANCE: Kaziranga National park's 430 square kilometer area sprinkled with elephant-grass meadows, swampy lagoons, and dense forests is home to more than 2200 Indian one-horned rhinoceros, approximately 2/3rd of their total world population. The park is the breeding ground of elephants, wild water buffalo, and swamp deer. Over the time, the tiger population has also increased in Kaziranga, and that's the reason why Kaziranga was declared as Tiger Reserve in 2006.

2. POINT CALIMERE WILDLIFE AND BIRD SANCTUARY

LOCATION: Point Calimere (Kodiakkarai), Nagapattinam (dt)

SIGNIFICANCE: It was created for the conservation of near threatened species, Black buck antelope, an endemic mammal species of India.

3. GIR NATIONAL PARK AND WILDLIFE SANCTUARY

LOCATION: Talala Gir in Gujarat

SIGNIFICANCE: Gir is the only natural habitat of world popular Asiatic Lions. It covers total area of 1412 square kilometers of which 258 Km forms the core area of the National Park. The Sambar is counted largest Indian Deer. The Gir forest is also known for the Chowsingha – the world's only four horned antelope. The Jackal, striped Hyena and Indian Fox are some of the smaller carnivores found in Gir Forest.

4. PERIYAR WILDLIFE SANCTUARY

LOCATION: Kerala

SIGNIFICANCE: Apart from Elephants, the other animals to be seen in the Periyar sanctuary are Gaur, Wild Pigs, Sambar, Barking Deer, Mouse Deer, Dole or Indian Wild Dog and very rarely, a Tiger. There are, now, an estimated 40 tigers here.

5. MUDUMALAI WILDLIFE SANCTUARY AND NATIONAL PARK

LOCATION: Nilgiri hills, Nilgiri District, TamilNadu (Shares boundary with the states of Karnataka and Kerala).

SIGNIFICANCE The protected area is home to several endangered and vulnerable species including Indian elephant, Bengal tiger, Gaur and Indian leopard. There are at least 266 species of birds in the sanctuary, including critically endangered Indian white-rumped vulture and long-billed vulture.

XII Std Zoology Practical EM.indd 255 12/15/2021 10:52:38 AM

4. HUMAN MENDELIAN TRAITS

	DOMINANT	RECESSIVE
Cleft chin	Have cleft	No cleft
Hair curl	Curly	Straight
Tongue rolling	Roller	Non roller
Dimples	Dimple	No dimple
Ear lobes	Free lobe	Attached lobe
Interlocking fingers	Left thumb on top	Right thumb on top
Handedness	Right	Left
Widow's peak	Widow's peak	Straight
Shape of face	Oval	Square
Finger mid digital hair	Hair	No hair

XII Std Zoology Practical EM.indd 256 12/15/2021 10:52:38 AM

4. HUMAN MENDELIAN TRAITS

AIM

To assess the distribution of various genetic traits in a given population.

MATERIALS REQUIRED

- List of traits
- Sheet of paper

PROCEDURE

- The students are divided into groups and the assessment of the various genetic traits are done , first individually and then among themselves.
- The phenotype and the possible genotypes are recorded in the tabular column.
- Based on the occurrence of the traits , the frequency of the dominant and recessive characters were discussed.

TRAIT	POSSIBLE ALLELES	NO.	%	MY PHENOTYPE	MY GENOTYPE (DOMINANT OR RECESSIVE)
Cleft chin	Have cleft (C) No Cleft (c)				
Hair curl	Curly (H) Straight (h)				
Tongue rolling	Roller (T) Non roller (t)				
Dimples	Dimple (D) No dimples (d)				
Earlobes	Free lobe (F) Attached (f)				
Interlocking fingers	Left thumb on top (L) Right thumb on top (l)				
Handedness	Right (R) Left (r)				
Widow's peak	Widow's peak (W) Straight (w)				
Shape of the face	Oval (O) Square (o)				
Finger mid-digital hair	Hair (M) No hair (m)				

INFERENCE

Discuss and answer the following questions :

1) Did you have mostly dominant or recessive traits?
2) For which trait were most students dominant?
3) For which trait were most students recessive?

XII Std Zoology Practical EM.indd 257 12/15/2021 10:52:39 AM

5. ABO BLOOD GROUPS - DEMONSTRATION EXPERIMENT

AIM

To find out the blood group of a classs / school students.

MATERIAL REQUIRED

1. Human blood sample
2. Antisera A and B
3. Antisera D
4. Lancet
5. Spirit (70% alcohol)
6. Slides / White tile
7. Cotton
8. Mixing sticks

PRINCIPLE

The determination of ABO blood group is based on the agglutination reaction. The A, B and Rh antigens present on the surface of the RBC react with the corresponding antibodies (antisera) to form visible agglutination or clumping.

PROCEDURE

1. Take a clean dry slide / white tile and divide it into three divisions.
2. Wipe the middle finger with cotton moistened with 70% alcohol and allow to dry.
3. Prick disinfected area with sterile lancet.
4. Squeeze the finger and allow a drop of blood to fall on each division of the slide/ white tile.
5. Add one drop of antiserum into the appropriately labelled drop of blood on the slide/ white tile.
6. Mix serum and blood drops with the applicator stick.
7. Observe the mixtures for agglutination and record the blood groups.
8. Record the findings in a tabular form.

OBSERVATION

Agglutination with….			Blood Group
Anti A	Anti B	Anti D	
(+)-Agglutination		(-)-Non Agglutination	

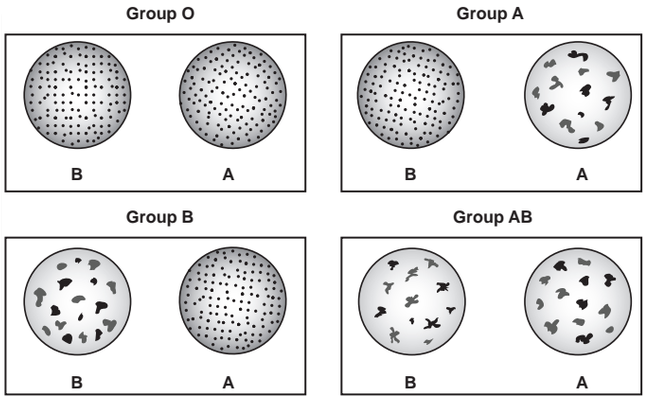

RESULT

The given blood is found to be_____group

WARNING: Use only sterilized lancets. Avoid using bell pins or other sharp objects for pricking.

XII Std Zoology Practical EM.indd 258 12/15/2021 10:52:39 AM

A & B- PREPARED SLIDES

6.

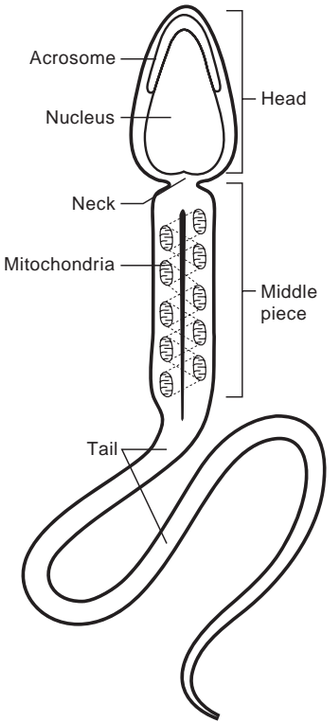

HUMAN SPERM

IDENTIFICATION

The given slide is identified as Human Sperm.

COMMENTS

1. The human sperm is microscopic, flagellated and a motile male gamete.
2. The sperm is composed of a head, neck, middle piece and a tail.
3. The head comprises of acrosome and nucleus.
4. The middle piece possesses mitochondria which produces energy in the form of ATP molecules.
5. The tail is the longest part and is slender and tapering.

7.

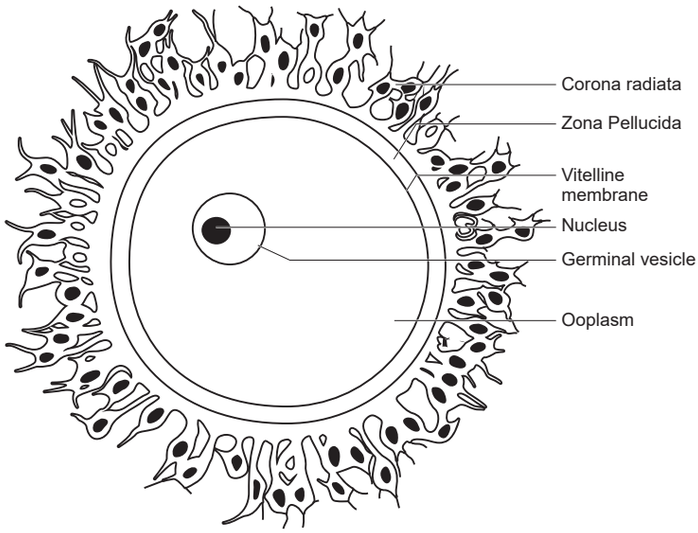

HUMAN OVUM

IDENTIFICATION

The given slide is identified as human ovum.

COMMENTS

1. Human ovum is microscopic, non-cleidoic and a alecithal female gamete.
2. The ovum is surrounded by three coverings namely vitelline membrane, zona pellucida and corona radiata.
3. The cytoplasm of the egg is called ooplasm and contains a large nucleus called the germinal vesicle.
4. The narrow space between the vitelline membrane and zona pellucida is known as perivitelline space.

XII Std Zoology Practical EM.indd 259 12/15/2021 10:52:39 AM

8.

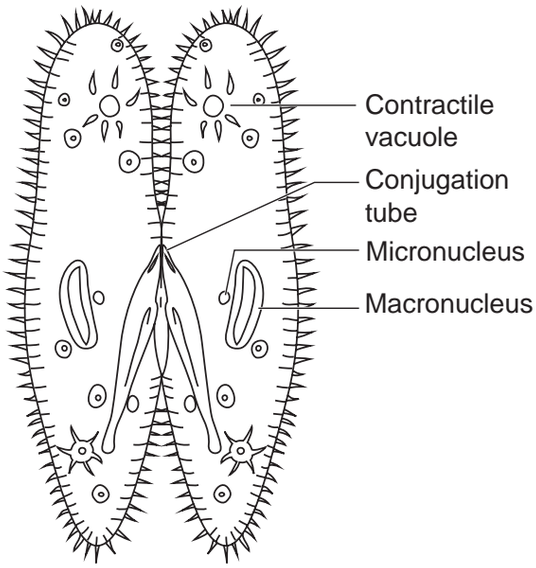

PARAMECIUM – CONJUGATION

IDENTIFICATION

The given slide is identified as Paramecium – Conjugation.

COMMENTS

1. Conjugation is a form of sexual reproduction, wherein two individuals called conjugants mutually exchange nuclear material and then get separated.
2. The pellicle and cytoplasm at the point of contact is broken and a protoplasmic bridge is formed.
3. The large pronucleus acts as female pronucleus and the smaller nucleus acts as male pronucleus.
4. The male pronucleus moves through the protoplasmic bridge and fuses with the female pronucleus to form the diploid nucleus.

9.

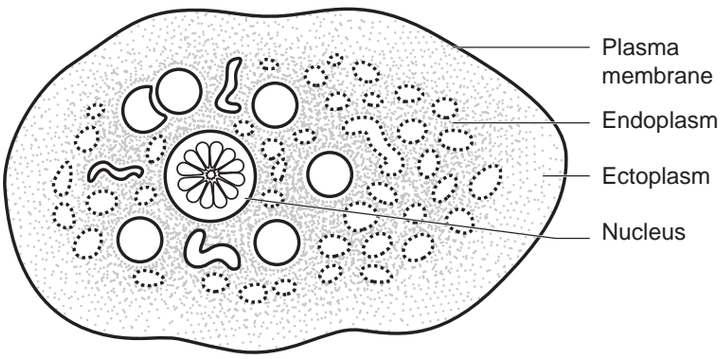

Entamoeba histolytica

IDENTIFICATION

The given slide is identified as *Entamoeba histolytica.*

COMMENTS

1. Entamoeba is an endoparasitic protozoan which causes amoebiasis or amoebic dysentery.
2. It lives in the lumen of the large intestine and feeds on the epithelial cells.
3. The infective stage of this parasite is the trophozoite.
4. The symptoms of amoebiasis are ulceration, bleeding, abdominal pain and stools with excess mucus.

XII Std Zoology Practical EM.indd 260 12/15/2021 10:52:39 AM

10.

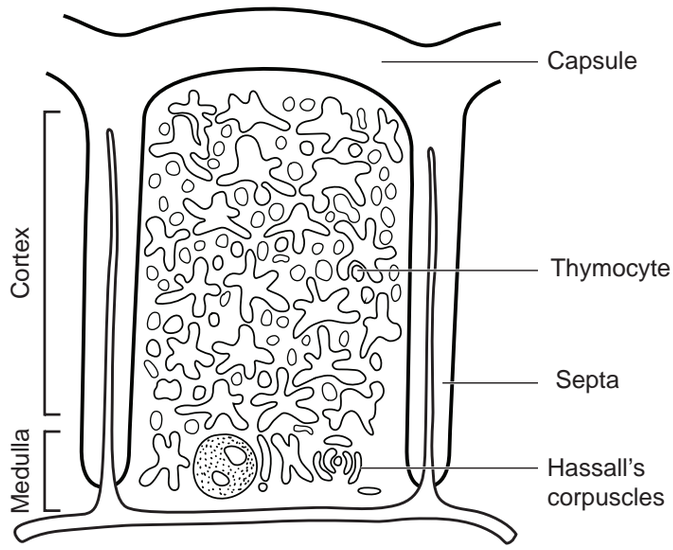

THYMUS - T.S

IDENTIFICATION

The given slide is identified as thymus gland – T.S.

COMMENTS

1. Thymus is a primary lymphoid bilobed organ located behind the sternum and above the heart.
2. It has many lobules separated from each other by connective tissue called septa.
3. Each lobule is differentiated into an outer cortex and inner medulla.
4. Thymus gland is mainly involved in proliferation and maturation of T – cells (thymus dependent cell) and secretion of thymosin hormone.

11.

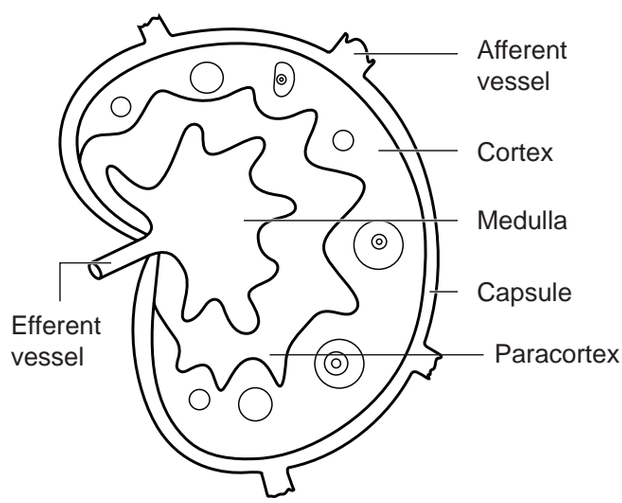

LYMPH NODE – T.S

IDENTIFICATION

The given slide is identified as lymph node – T.S.

COMMENTS

1. Lymph node is a small bean shaped structure found along the course of lymphatic duct.
2. Lymph node has three zones: cortex, paracortex and medulla.
3. The cortex contains B lymphocytes, macrophages and follicular dendritic cells.
4. The medulla consists of sparsely populated B-lymphocytes, which secrete antibody molecules.
5. The paracortex zone lies between the cortex and medulla and consists of richly populated T cells and dendritic cell.

XII Std Zoology Practical EM.indd 261 12/15/2021 10:52:39 AM

C - PRESERVED SPECIMENS

12.

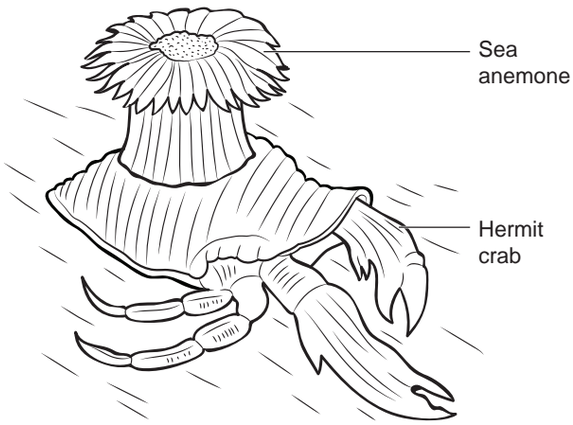

MUTUALISM - SEA ANEMONE ON HERMIT CRAB

IDENTIFICATION

The specimen is identified as Sea anemone on hermit crab.

COMMENTS

1. Mutualism is an association of animals where both species are benefited from the interaction.
2. The hermit crab takes shelter on an empty molluscan shell, while the sea anemone (a sedentary coelenterate) grows on the shell.
3. The crab is protected from its enemies by the stinging cells found in the tentacles of sea anemone, whereas the anemone is transported to procure its food.

13.

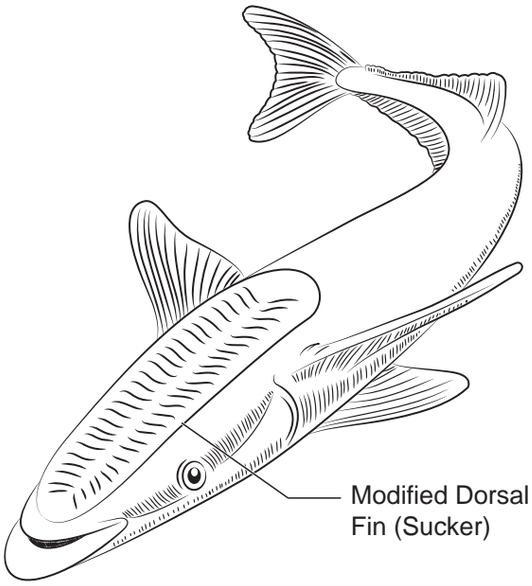

COMMENSALISM - SUCKER FISH (ECHENEIS) ON SHARK

IDENTIFICATION

The specimen is identified as sucker fish (ECHENEIS) on shark.

COMMENTS

1. Commensalism is an association of two or more species in which one derives benefit, while other is neither benefited nor harmed.
2. The dorsal fin of suckerfish is modified into a sucker – a sticky gripping structure used to attach to the body of a larger fish such as shark.
3. In this association the fish gets free transport and food while the shark is neither benefited nor harmed in the association.

XII Std Zoology Practical EM.indd 262 12/15/2021 10:52:40 AM

D - PICTURES

14. tRNA

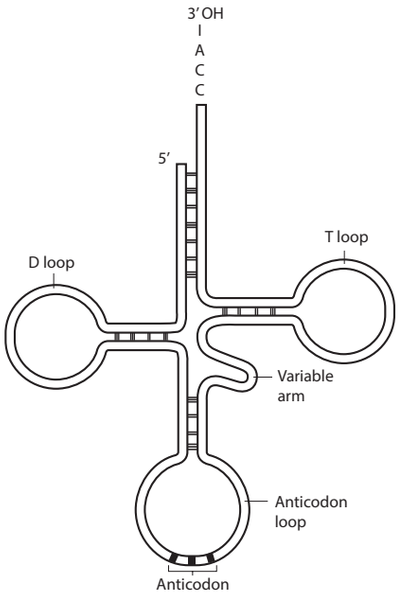

IDENTIFICATION

The given model is identified as t RNA (transfer RNA).

COMMENTS

1. t RNA was formerly referred to as sRNA (soluble RNA)
2. It is a type of RNA and has a clover leaf structure.
3. It is a small RNA molecule, typically between 70 to 90 nucleotides in length.
4. It is an adapter molecule composed of RNA that serves as the physical link between the mRNA and the amino acid sequence of proteins.
5. It transports activated amino acids from the cellular amino acid pool to the site of protein synthesis.

15.

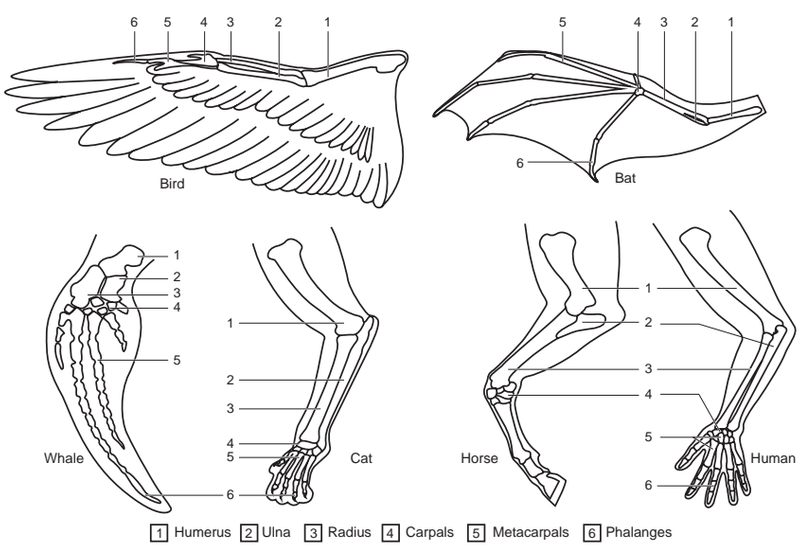

HOMOLOGOUS ORGANS

IDENTIFICATION

The given picture is identified as homologous organs.

COMMENTS

1. Structures which are similar in origin but perform different functions are called homologous structure.E.g. Fore limbs of terrestrial vertebrates bird, bat, whale, horse, and human.
2. The forelimbs of these organisms perform different functions, and have similar anatomical structures such as humerus, radius, ulna, carpals, metacarpals and phalanges.
3. In these animals same structures develop along different directions due to adaptations to different needs. This is referred to as divergent evolution.

XII Std Zoology Practical EM.indd 263 12/15/2021 10:52:40 AM

16.

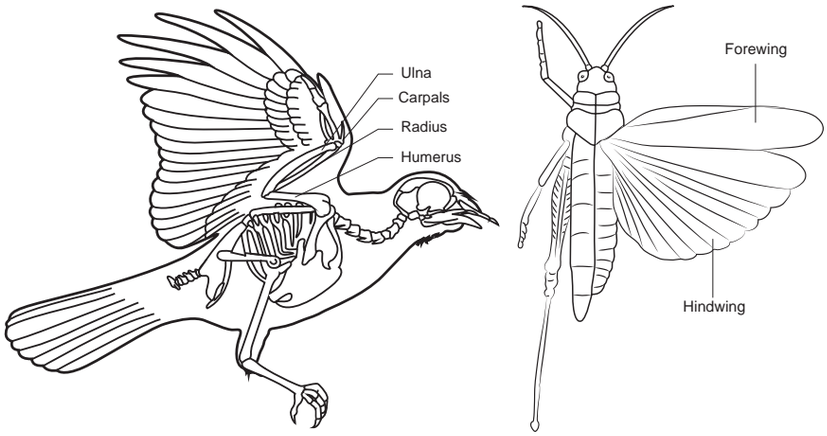

ANALOGOUS ORGANS

IDENTIFICATION

The given picture is identified as analogous organs.

COMMENTS

1. Organism having different structural patterns but similar function is termed as analogous structure. E.g. Wings of bird and insects (Butterfly, dragon fly).
2. The structures of these animals are not anatomically similar though they perform similar functions.
3. The analogous structures are developed due to convergent evolution – different structures evolving for the same function.

17.

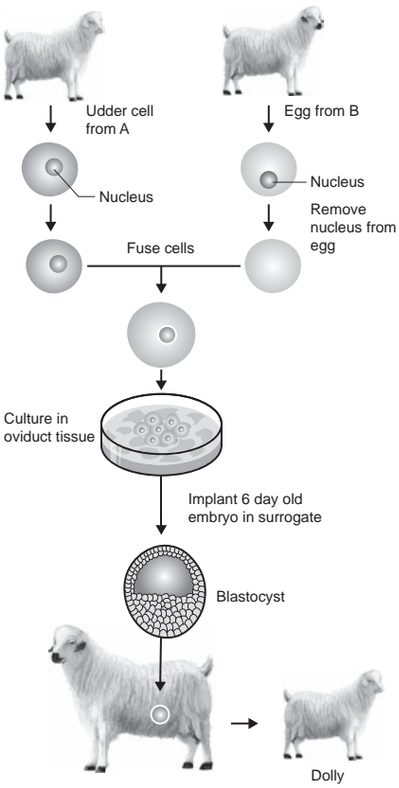

ANIMAL CLONING – DOLLY (SHEEP)

IDENTIFICATION

The given picture is identified as cloning of animal – Dolly (Sheep)

COMMENTS

1. Cloning is the process to produce genetically identical individuals of an organism either naturally or artificially.
2. Dolly was the first mammal (sheep) clone developed by Ian Wilmut and Campbell in 1997.
3. Dolly was cloned from a differentiated somatic cell taken from an adult animal without the process of fertilization.
4. In this process, the udder cells (somatic cells) of mammary gland from a donor sheep were isolated. An ovum (egg cell, germ cell) was taken from the ovary of another sheep and enucleated.
5. The udder cell and enucleated ovum were fused and implanted into a surrogate mother. Five months later, dolly was born.

XII Std Zoology Practical EM.indd 264 12/15/2021 10:52:40 AM

18.

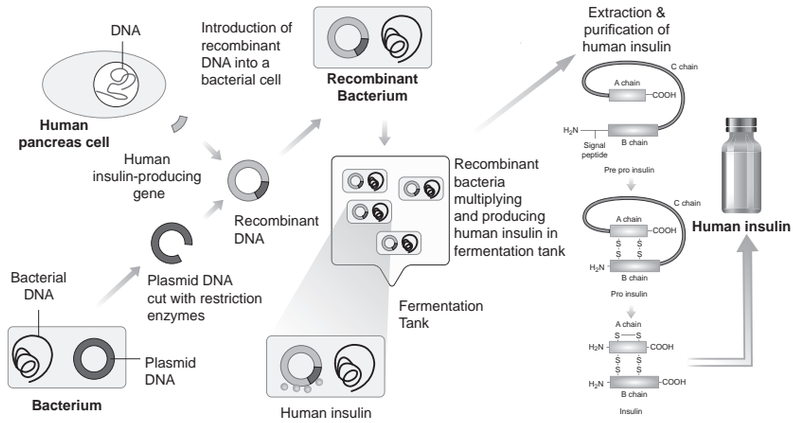

HUMAN INSULIN PRODUCTION- FLOWCHART

IDENTIFICATION

The given picture is identified as the flow chart of Human Insulin Production.

COMMENTS

1. Production of insulin by recombinant DNA technology started in the late 1970s.
2. This technique involved the insertion of human insulin gene on the plasmids of E.coli.
3. The inserted gene synthesizes the polypeptide chains A and B segments linked by a third chain(C) as a precursor called Pre-Pro insulin.
4. The linking C chain is excised, leaving, A and B polypeptide chains.
5. Insulin was the first ever pharmaceutical product of rDNA technology, administered to humans.

E - GENETICS – KARYOTYPING

19.

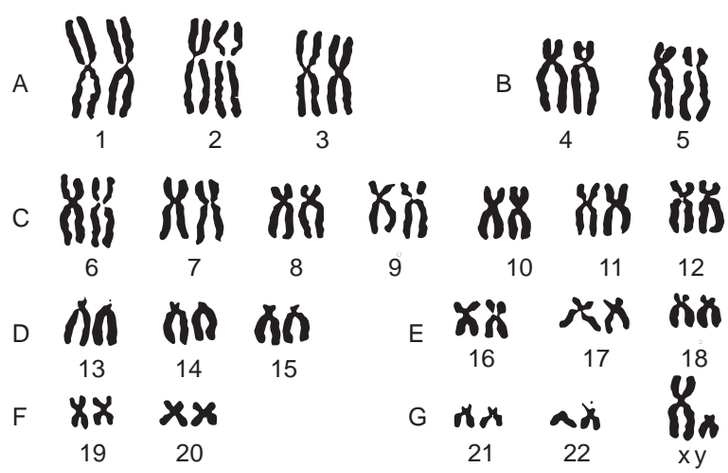

NORMAL HUMAN KARYOTYPE

IDENTIFICATION

The given photograph is identified as normal karyotype of human beings.

COMMENTS

1. Karyotyping is a technique through which a complete set of chromosomes are separated from a cell and are arranged in pairs.
2. A diagrammatic representation of chromosomes is called an idiogram.
3. There are 22 pairs of autosomes and a pair of allosomes (XX- female, XY – male) arranged based on their size, shape, banding pattern and position of centromere.
4. It helps in gender identification and to detect genetic diseases.

XII Std Zoology Practical EM.indd 265 12/15/2021 10:52:41 AM

20.

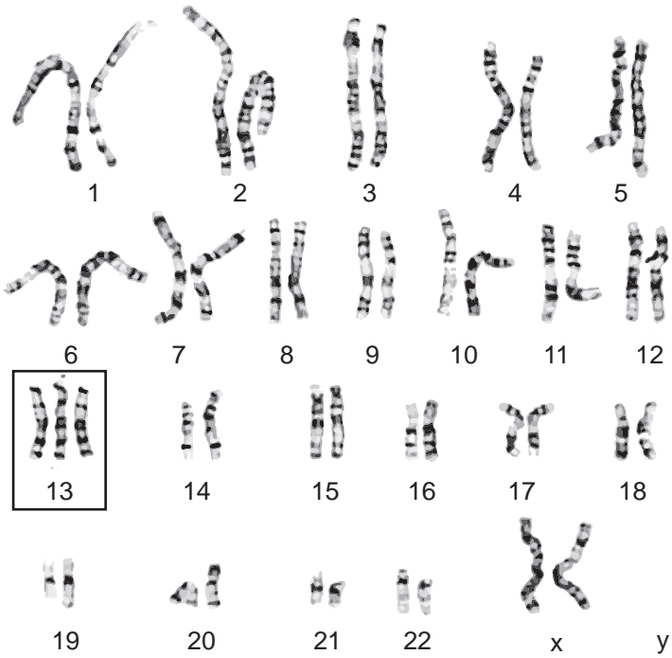

AUTOSOMAL ANOMALY – PATAU'S SYNDROME

IDENTIFICATION

The given photograph is identified as Patau's Syndrome.

COMMENTS

1. It is one of the autosomal aneuploids formed due to trisomic condition of chromosome 13.
2. It is caused by meiotic non-disjunction of chromosomes.
3. The symptoms are multiple and severe body malformation with profound mental deficiency.
4. The individuals have small head with small eyes, cleft palate and malformation of brain.

21.

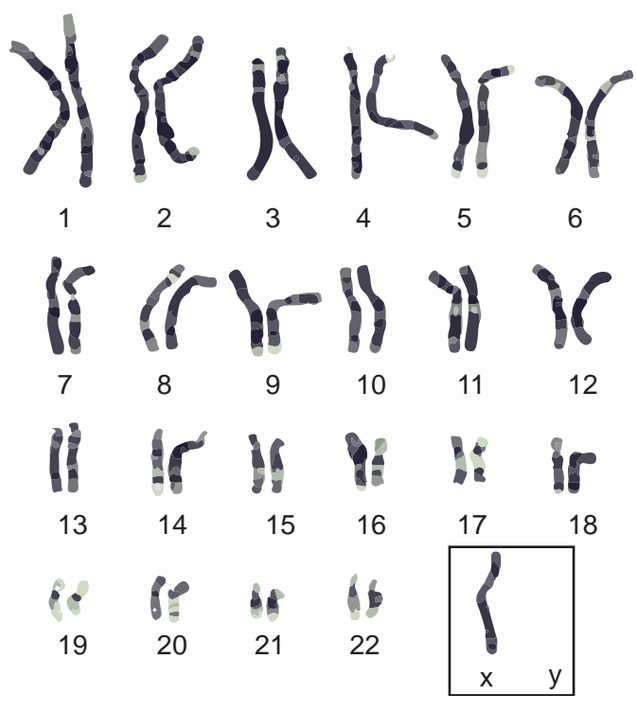

SEX CHROMOSOMAL ANOMALY - TURNER'S SYNDROME

IDENTIFICATION

The given photograph is identified as Turner's syndrome.

COMMENTS

1. This genetic disorder is due to the loss of an X chromosome resulting in a karyotype of 44A+XO = 45.
2. It is caused due to meiotic non-disjunction of allosomes.
3. These individuals are sterile female with short stature and webbed neck.
4. They also have under developed breasts and gonads with lack of menstrual cycle during puberty.

XII Std Zoology Practical EM.indd 266 12/15/2021 10:52:41 AM

F - PEDIGREE ANALYSIS

22. X – LINKED DISEASE - HAEMOPHILIA (BLEEDER'S DISEASE)

IDENTIFICATION

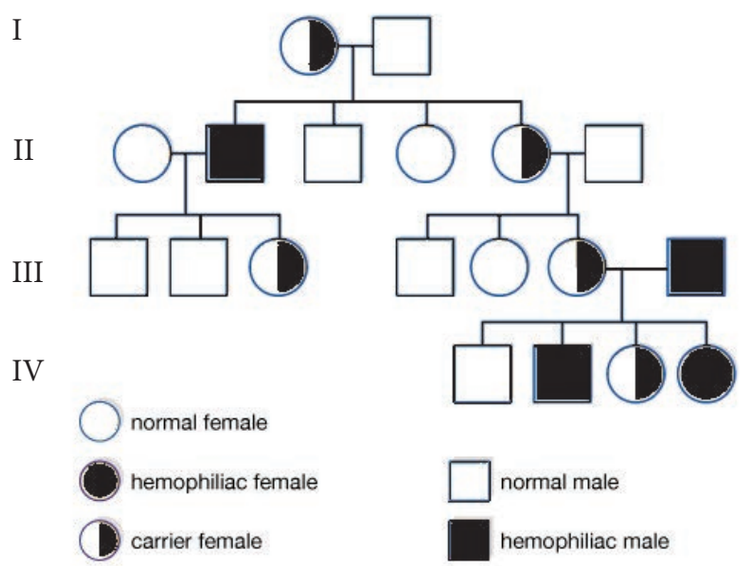

The given pedigree chart is identified as the genetic disease Haemophilia.

COMMENTS

1. Haemophilia or bleeder's disease (Royal disease) is the most notorious of all sex-linked diseases. The person suffering from this disease bleeds for a long period (30 minutes to 24 hours) during injury due to the failure of blood coagulation.
2. It is caused by a recessive X – linked gene more common in men than women.
3. The females are carriers of the disease and would transmit the disease to 50% of their sons even if the male parent is normal.
4. It follows criss – cross or zig – zag pattern of inheritance (i.e., grandfather transmits his X linked character to his grandson through carrier daughter).

DISCUSSION QUESTIONS

1. Observe the given pedigree chart and identify the affected individuals and carriers in the II generation.
2. Why are men affected often in X linked inheritance?
3. What is the pattern of inheritance in the given pedigree chart?
4. Why are women said to be carriers in X linked inheritance?
5. How is haemophilia caused?

XII Std Zoology Practical EM.indd 267 12/15/2021 10:52:41 AM

23. AUTOSOMAL DISEASE –SICKLE CELL ANEMIA

IDENTIFICATION

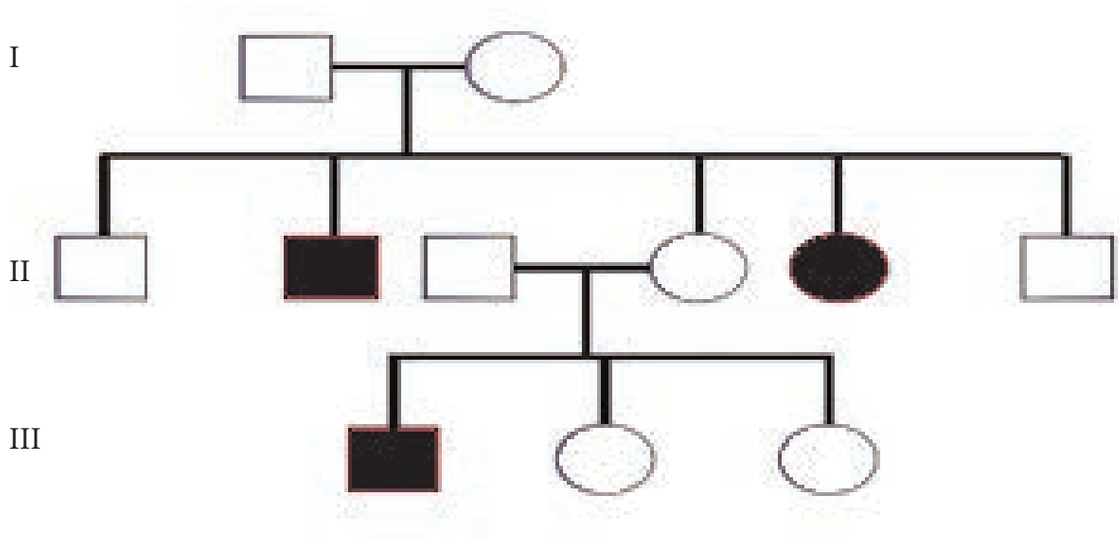

The given pedigree chart is identified as the genetic disease sickle cell anaemia,.

COMMENTS

1. It is an autosome linked recessive trait that can be transmitted from parents to the offspring, if both the parents are carriers for the gene (heterozygous).
2. The genotype Hb^S Hb^S causes sickle cell anemia, while the genotype Hb^A and Hb^S individuals appear apparently unaffected but they are carrier of the disease.
3. Sickle cell anemia is a classical example of point mutation.
4. The defect is caused by the substitution of Glutamic acid by valine at the sixth position of the beta chain of the haemoglobin molecules.

DISCUSSION QUESTIONS

1. Observe the given pedigree chart and give reasons for the occurrence of the disease in the second generation.
2. Will males and females be equally affected in this type of inheritance? Give reasons.
3. What is the genotype of the diseased and carrier sickle sell individual?
4. How is Sickle cell anemia disease caused?

XII Std Zoology Practical EM.indd 268 12/15/2021 10:52:41 AM