Chapter - 13
Fun with Magnets

Multiple Choice Questions:

1.

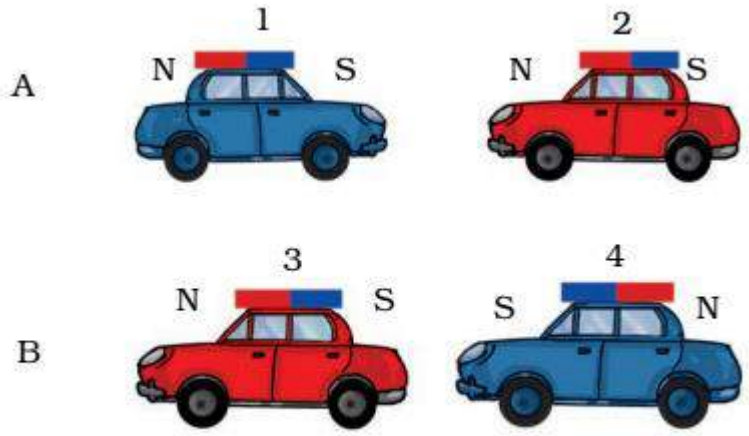

Fig. 13.1

Which of the following statement is correct for the above given pictures?

Observe the pictures A and B given in fig 13.1 carefully.

(a) In A, cars 1 and 2 will come closer and in B, cars 3 and 4 will come closer.
(b) In A, cars 1 and 2 will move away from each other and in B, cars 3 and 4 will move away.
(c) In A, cars 1 and 2 will move away and in B, 3 and 4 will come closer to each other.
(d) In A, cars 1 and 2 will come closer to each other and in B, 3 and 4 will move away from each other.
Solution:
(d): In A, cars 1 and 2 will come closer to each other and in B, 3 and 4 will move away from each other.
Unlike poles attract each other while like poles repel each other.
In case A: cars 1 and 2 are facing each other with opposite poles hence they get attracted.
In case B: cars 3 and 4 are facing each other with same poles hence they get repeled.

2.

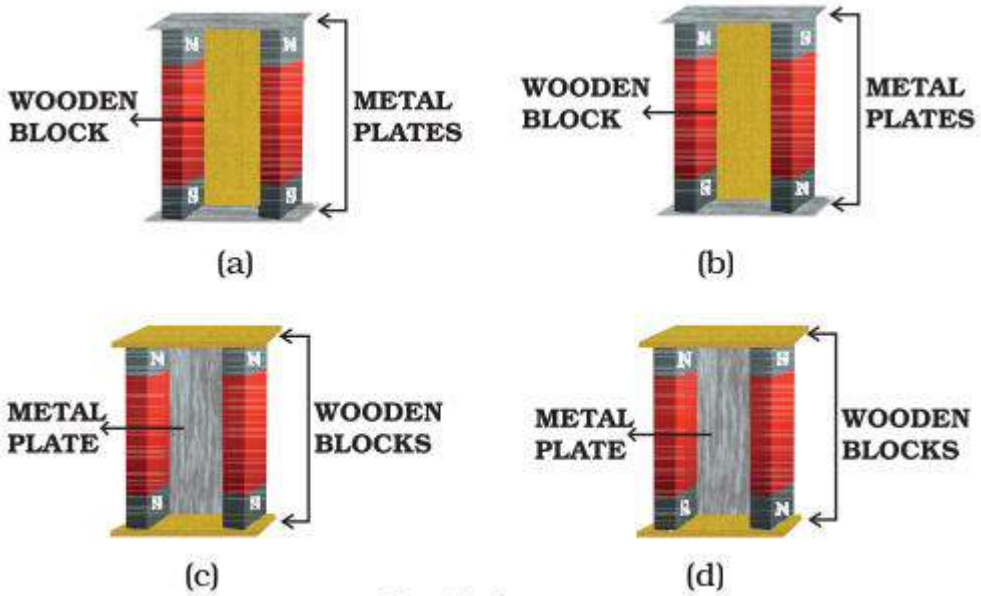

Fig. 13.2

Solution:

The arrangement to store two magnets is shown by figures (a), (b), (c) and (d) in fig 13.2. Which one of them is the correct arrangement?

(b): option 'b' is the correct arrangement.

3.

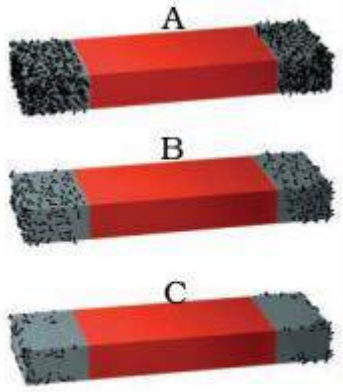

Fig. 13.3

The strength of these magnets will be

Three magnets A, B and C were dipped one by one in a heap of iron filing. Figure 13.3 shows the amount of the iron filing sticking to them.

(a) A > B > C
(b) A < B < C
(c) A = B = C
(d) A < B > C
Solution:
(a): A > B > C
The amount of the iron filing sticking to magnets is directly proportional to their

strengths.

4. North pole of a magnet can be identified by
(a) Another magnet having its poles marked as North pole and South pole.
(b) Another magnet no matter whether the poles are marked or not.
(c) Using an iron bar.
(d) Using iron filings.
Solution:
(a): Another magnet having its poles marked as north pole and south pole.

5. A bar magnet is immersed in a heap of iron filings and pulled out. The amount of iron filing clinging to the
(a) North Pole is almost equal to the South Pole.
(b) North pole is much more than the South Pole.
(c) North pole is much less than the South Pole.
(d) Magnet will be same all along its length.
Solution:
(a): North Pole is almost equal to the South Pole.
Magnetic strengths of North Pole and South Pole of a magnet are same.

<u>Very Short Answer Questions:</u>

6. Fill in the blanks.
(i) When a bar magnet is broken; each of the broken part will have _____ pole/poles.
(ii) In a bar magnet, magnetic attraction is _____ near its ends.
Solution:
(i) two
(ii) more

7. Paheli and her friends were decorating the class bulletin board. She dropped the box of stainless steel pins by mistake. She tried to collect the pins using a magnet. She could not succeed. What could be the reason for this?
Solution:
The pins are made of stainless steel which is a non-magnetic material. Hence Paheli was unsuccessful in collecting the pins using a magnet.

8. How will you test that 'tea dust' is not adulterated with iron powder?
Solution:

We can use magnet to test that tea dust is not adulterated with iron powder. If it has iron powder it will stick to the magnet.

9.

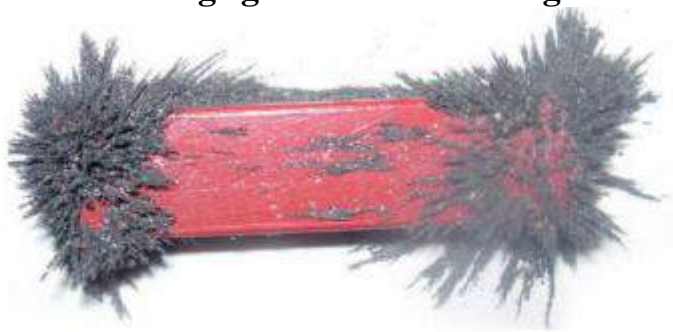

Fig. 13.4

(i) Which regions of the magnet have more iron filings sticking to it?

Boojho dipped a bar magnet in a heap of iron filings and pulled it out. He found that iron filings got stuck to the magnet as shown in fig 13.4.

(ii)What are these regions called?
Solution:
(i) The ends of the magnet have more iron filings attached to it.
(ii) Magnets have two poles, namely North Pole and South Pole. Hence, these regions are called poles of the magnet.

<u>Short Answer Questions:</u>

10.

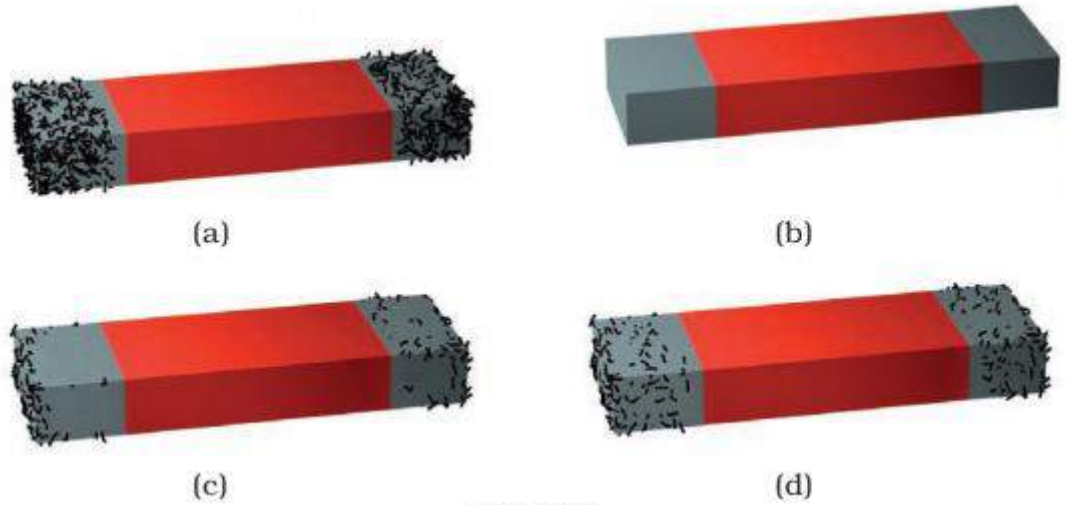

Fig. 13.5

(a) Which of the iron bar is likely to be the strongest magnet?

Four identical iron bars were dipped in a heap of iron filings one by one. Figure shows the amount of iron filings sticking to each of them.

(b) Which of the iron bars is not a magnet? Justify your answer.
Solution:
(a) Iron bar (a) is likely to be the strongest magnet since more amount of iron filings have stuck to the magnet than any other bars.
(b) Iron bar (b) is not a magnet since none of the iron filings stick to the magnet.

11. A toy car has a bar magnet laid hidden inside its body along its length. Using another magnet how will you find out which pole of the magnet is facing the front of the car?
Solution:
we know that unlike poles attract each other while like poles repel each other. In case of toy car, if the front of the toy car gets attracted to the north pole of the given magnet then it is the south pole of the bar magnet hidden inside the car and vice-versa.

12. Match column I with column II (One option of A can match with more than one option of B.

Column I	**Column II**
(a) Magnet attracts	**(i) rests along a particular direction**
(b) Magnet can be repelled by	**(ii) iron**
(c) Magnet if suspended freely	**(iii) another magnet**
(d) Poles of the magnet can be identified by	**(iv) iron filings**

Solution:
Here is the correct match:

Column I	Column II
(a) Magnet attracts	(ii) iron, (iii) another magnet, (iv) iron filings
(b) Magnet can be repelled by	(iii) another magnet
(c) Magnet if suspended freely	(i) rests along a particular direction
(d) Poles of the magnet can be identified by	(iii) another magnet

13. You are provided with two identical metal bars. One out of the two is a magnet. Suggest two ways to identify the magnet.
Solution:
There can be following ways to identify the magnet out of the two identical metal bars:

(i) By attracting iron filings to the magnet we get to know which is a magnet.
(ii) By using another magnet. If it is a magnet, like poles will repel each other while unlike poles will attract each other.

Long Answer Questions:

14. Three identical iron bars are kept on a table. Two out of three bars are magnets. In one of the magnet the North-South poles are marked. How will you find out which of the other two bars is a magnet? Identify the poles of this magnet.
Solution:
The magnet on which the North-South poles are marked can be used to find out the magnet out of two bars.
Take the magnet with North-South poles are marked, keep it close to both the iron bars, hence both magnets gets attracted to it since both are magnets.
To find out the poles of unknown magnet, we can use the repulsion test. North pole marked on the given magnet will repel the north pole of unknown magnet and vice-versa.

15. Describe the steps involved in magnetising an iron strip with the help of a magnet.
Solution:

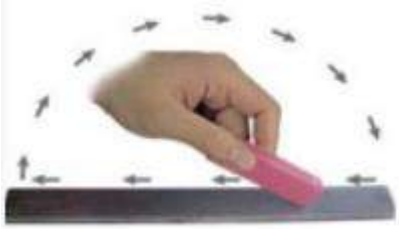

An iron strip can be magnetised by rubbing it with a magnet in a particular direction again and again as shown in below figure.

Here are the steps involved:

- Consider a wooden table and place the desired iron strip which has to be magnetised.
- Now take a bar magnet where, one end of the magnet is held in the hands and the other end is on one edge of the strip.
- Rub the magnet again and again, without lifting along the length of the strip.
- Repeat the above steps several times.
- Take the iron fillings and extend it on the strip. If it gets attracted the strip gets magnetised and if it is not then repeat the steps few more times.

16.

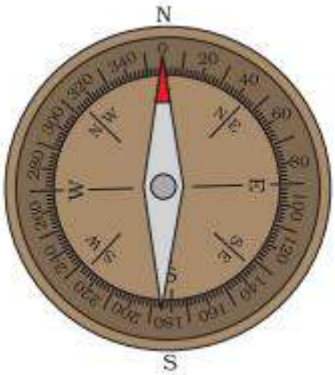

Fig. 13.6

Solution:

Figure 13.6 shows a magnetic compass. What will happen to the position of its needle if you bring a bar magnet near it? Draw a diagram to show the effect on the

needle on bringing the bar magnet near it. Also draw the diagram to show the effect when the other end of the bar magnet is brought near it.

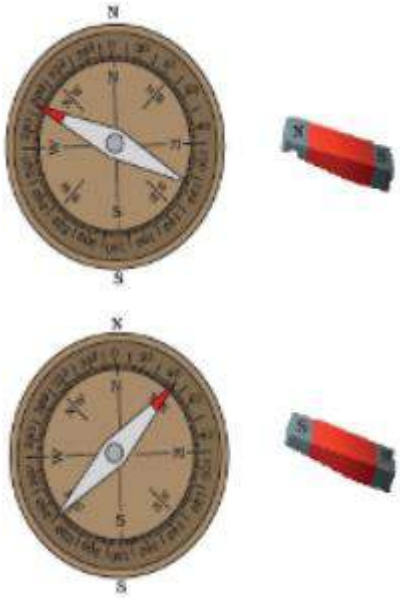

The magnetic needle of the compass will get deflected.

17. Suggest an activity to prepare a magnetic compass by using an iron needle and a bar magnet.
Solution:
To prepare a magnetic compass, place the given iron needle on a wooden table now magnetize by rubbing a bar magnet over it repeatedly in a particular direction without lifting it. After that it may be set in a way so that it can rotate freely when suspended. Hence, the iron needle can act as compass and give north-south direction.

18.

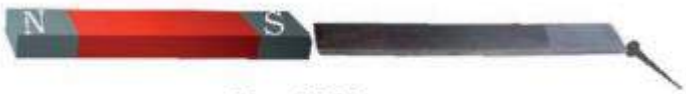

Fig. 13.7

What inference could he draw from this observation? Explain.

Boojho kept a magnet close to an ordinary iron bar. He observed that the iron bar attracts a pin as shown in fig 13.7.

Solution:
He could infer from this observation that the iron bar is induced with magnetic properties and iron bar acts like a magnet till the magnet is kept near it.

19.

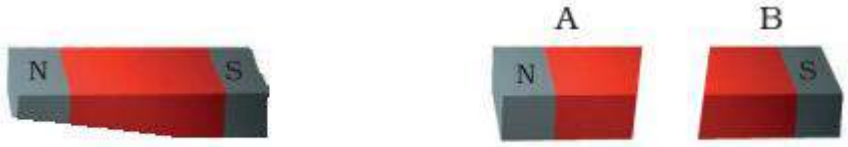

Fig. 13.8

Will the two pieces act as individual magnets? Mark the poles of these two pieces. Suggest an activity to verify your answer.

A bar magnet is cut into two pieces A and B, from the middle, as shown in figure 13.8.

Solution:

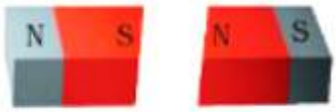

Yes, the two broken pieces A and B will act as individual magnets. A magnet will always have two poles – North and South Pole. Hence, now each piece will have two poles.
By using test of repulsion between the newly formed magnets we can detect the poles of broken magnets.

20. Suggest an arrangement to store a U shaped magnet. How is this different from storing a pair of bar magnets?
Solution:

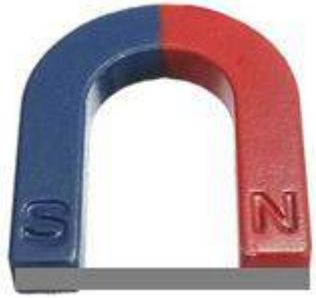

U shaped magnet – One metal plate is placed across the two poles of the U shaped magnet to store it.

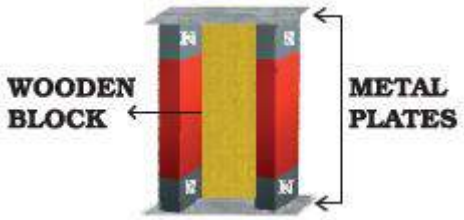

Bar magnet – Two metal plates and one wooden block is used and arranged as shown in the figure.