CBSE Sample Paper-03 (Unsolved)
SUMMATIVE ASSESSMENT –II
Class – IX Social Science

Time allowed: 3 hours | Maximum Marks: 90

General Instructions:

a) The question paper has 30 questions. All Questions are compulsory.
b) Question numbers 1-8 are Multiple Choice Questions. Each question carries one each.
c) Question numbers 9-20 are three marks questions. Answers of these questions should not exceed 80 words.
d) Question numbers 21-26 are five marks questions. Answers of these questions should not exceed 100 words.
e) Question number 27 and 28 are map questions of three marks each.
f) Question numbers 29-30 are based on OPEN TEXT ASSESSMENT BASED.

---

1. Name the river which flows across Bastar from East to West.

OR

What do you understand by the world 'Maa-sai'?

OR

What is Sod?

2. What is the number of people in different age groups referred to?
3. What is electoral role?
4. 'A person who is not a Member of Parliament can also become a Minister'. Is it true? Give a reason.
5. Which Fundamental Right is heart and soul of Indian Constitution according Dr B R Ambedkar?
6. Who was Amartya Sen?
7. In which year FFW was introduced in India?
8. In which year National Food for work Programme was introduced?
9. In which years the forest act was amended? Write the three categories of forests according to forest act.

OR

Who was H.S. Gibson? What were his views regarding the forests?

OR

"Before1800 labourers ate at the masters table". Explain the condition of labourers according to this statement

10. History Sports and politics Why the Quadrangular Tournaments was become Pentangular Tournaments Explain the composition of the teams of these tournaments?

OR

Briefly explain the ideals of womanhood in Victorian England?

11. Mention any three major transformations in the History of Cricket.

OR

"The introduction of western style clothing in the 19th century in India met with severe reactions in different ways." Support the statement with suitable arguments.

12. What is meant by the burst of the monsoon? Explain.
13. Describe the reasons for the creation of Bio-Reserves?
14. How would you explain the elements of the population growth?
15. What is dynastic succession? Do you think family politics is major drawback of Indian democratic system?
16. "A day in the life of the Lok Sabha". Which issues were raised by several members at 12:14 PM, on 7th december2004 during the working of Lok Sabha?
17. How rights are necessary for the very sustenance of a democracy?
18. Write any three functions of Food Corporation of India.
19. PDS has proved to be the most effective instrument of Government to ensure food security". Justify the statement with three arguments.
20. Why were the FCI granaries overflowing with food grains and how the situation was controlled?
21. "I want to exterminate all the Indians who do not obey my orders about the rubber that I require them to bring in". Who said these lines and why?

OR

Write a brief description about the social and economic life of the Gujjars of Kangra.

OR

Why did the Chinese Emperor send Lin Ze-xu to Canton in 1839? And why did the Britain declared war against china?

22. 'In the matter of protective equipment, cricket has been influenced by technological changes'. Prove the statement with suitable examples.

OR

Describe the changes that occurred in British clothing due to the introduction of new material and technology.

23. Study the following climatic data and answer the questions that follow.

Month	Jan	Feb	mar	Apr	May	June	July	Aug	Sep	Oct	Nov	Dec
Tem in (degree Celsius)	18.6	21.0	26.1	30.8	31.2	29.8	28.8	27.7	28.8	27.6	23.4	19.7
Rainfall (in cm)	1.3	2.9	3.5	5.2	13.5	29.1	33.2	33.5	25.4	12.8	2.8	0.5

A. Name the rainiest month of the year. How much is the rainfall this month?
B. What is the annual range of temperature here?
C. Name the hottest month and write the temperature?
D. Calculate the annual average rainfall.

24. Define literacy? How literacy id beneficial for the development of a Nation?

25. Which slogan is given by recently elected Modi Government? Write some the successful slogans given by different political parties in various elections.

26. Which Right of Indian Constitution prevents exploitation of weaker section of society? Explain the main provisions of this Right.

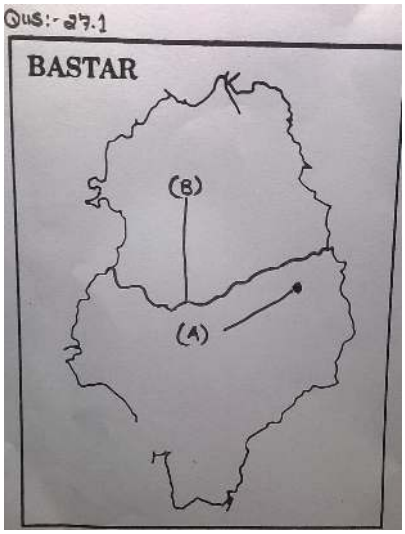

27.1 (a) two features A and B are marked in the given map of Bastar. Identify these features with the help of the following information and write their correct names on the lines marked on the map

A. A place associated with a centre of colonial administration in Bastar

B. A river which flows East to West in Bastar region

(b) On the same political map locate and label the following

C. Kanger – The forest in which the rebellion against colonial rule started first.

OR

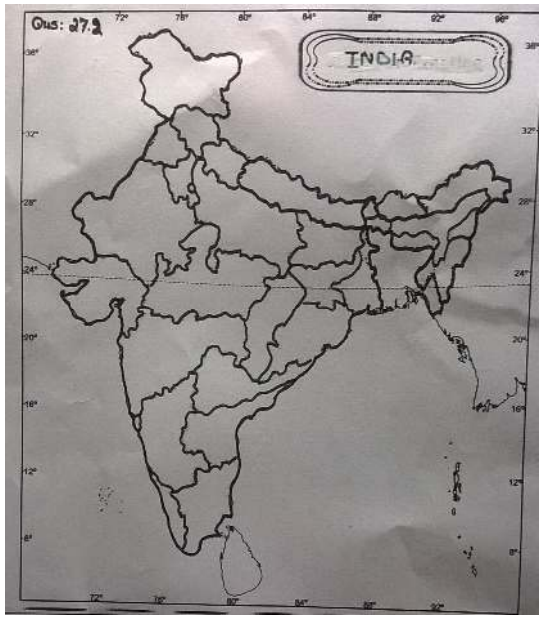

27.2 On the given map of India Mark and locate-

A. A state where Gaddies are found

B. A state where Banjaras are found

C. A state where Dhangars are found

OR

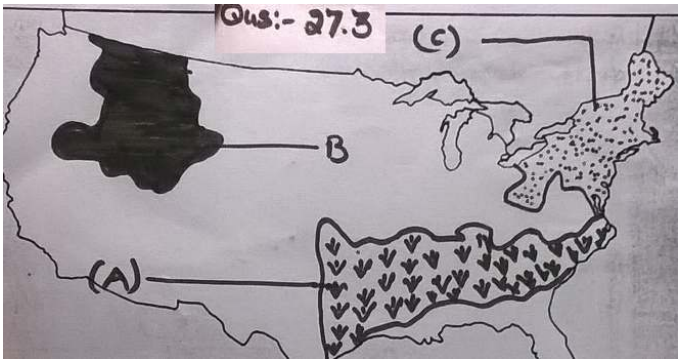

27.3 (a) Three features A, B and C are marked in the given physical map of USA. Identify these features with the help of the following information and write their correct names on the lines marked on the map

A. Name of the crop grown in the shaded area in USA 1920

B. Name the mountain in the shaded area

C. Name the region of the shaded area.

28.1.

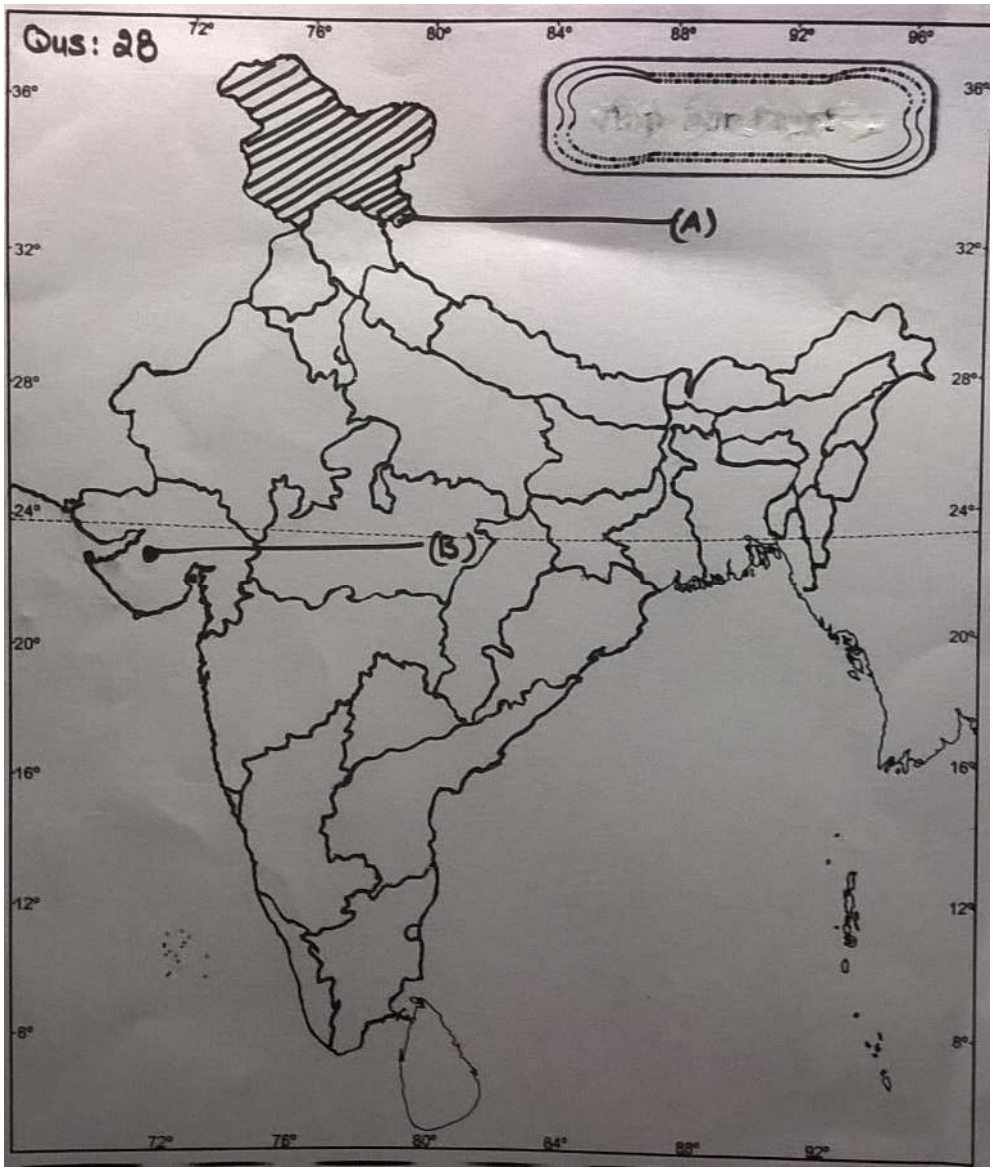

Two features A and B are marked in the given political map of India. Identify these features with the help of the following information and write their correct names on the lines marked on the map.

A. Type of Forest

B. A National park of Gujrat

28.2. Locate and Label the state having highest density of population with appropriate symbols on the same map given for identification.

29. Question Based on OTBA

30. Question Based on OTBA