Sample/Pre-Board Paper 31

Class X Term 1 Exam Nov -Dec 2021

Science (086)

Time: 90 Minutes
General Instructions:
1. The question paper contains three sections.
2. Section A has 24 questions. Attempt any 20 questions.
3. Section B has 24 questions. Attempt any 20 questions.
4. Section C has 12 questions. Attempt any 10 questions.
5. All questions carry equal marks.
6. There is no negative marking.

Section A

Section – A consists of 24 questions. Attempt any 20 questions from this section.
The first attempted 20 questions would be evaluated.

1. Translate the following statement into the chemical equation and choose the correct option "Hydrogen gas combines with nitrogen to form ammonia."
(a) $3H_2(g) + N_2(g) \longrightarrow 2NH_3(g)$
(b) $H_2(g) + N_2(g) \longrightarrow NH_2(g)$
(c) $2H(g) + N_2(g) \longrightarrow 2NH_3$
(d) None of these

2. In an experiment to study the properties of acetic acid, a student takes about 2 ml of acetic acid in a dry test tube. He adds about 2 ml of water to it and shakes the test tube well. What will he observe ?
(a) The acetic acid dissolves readily in water.
(b) The solution becomes light orange.
(c) Water floats over the surface of acetic acid.
(d) Acetic acid floats over the surface of water.

3. When a metal X is treated with cold water, it gives a base Y with molecular formula XOH (Molecular mass $= 40$) and liberates a gas Z which easily catches fire. Here X, Y and Z are

	X	Y	Z
(a)	Na	NaOH	H_2
(b)	H_2	NaOH	Na
(c)	H_2	Na	NaOH
(d)	NaOH	Na	H_2

4. In the reaction $Br_2 + 2I \longrightarrow 2Br^- + I_2$, the oxidising agent is:
(a) Br_2 (b) I^-
(c) Br^- (d) I_2

5. Which of the following are responsible for causing acid-rain?
(a) Oxides of sulphur and carbon dioxide
(b) Oxides of nitrogen and carbon monoxide
(c) Hydrogen sulphide and carbon dioxide
(d) Oxides of sulphur and nitrogen

6. $CuO + H_2 \rightarrow H_2O + Cu$, reaction is an example of:
(a) redox reaction
(b) synthesis reaction
(c) neutralisation
(d) analysis reaction

7. $3MnO_2 + 4Al \longrightarrow 3Mn + 2Al_2O_3$
The oxidising agent in the above reaction is:
(a) MnO_2 (b) Al
(c) Mn (d) Al_2O_3

8. Arrange the following acids on their basicity in the table:
A $= HCl$, B $= HNO_3$, C $= H_3PO_4$

	Type of acid	Acid
1.	Monobasic	
2.	Dibasic	
3.	Tribasic	

(a) 1-A, 2-B, 3-C
(b) 1-C, 2-B, 3-A
(c) 1-A, 2-C, 3-B
(d) 1-B, 2-C, 3-A

9. Which of following in not a natural indicator?
(a) Red cabbage (b) China rose
(c) Turmeric (d) Onion

10. A dilute solution of sodium carbonate was added to two test tubes - one containing dil HCl (A) and the other containing dilute NaOH(B). Which of the following was the correct observation?
(a) A brown coloured gas liberated in test tube A.
(b) A brown coloured gas liberated in test tube B.
(c) A colourless gas liberated in test tube A.
(d) A colourless gas liberated in test tube B.

11. Name the term which means 'taking in of air rich in oxygen into the body'.
(a) Exhalation (b) Inhalation
(c) Breathing (d) Respiration

12. Identify the secretion inside the stomach which helps to protect the inner lining of stomach from the action of acid
(a) Mucus (b) Hydrochloric acid
(c) Digestive juices (d) Enzymes

13. The process by which autotrophs take in substances from the outside and convert them into stored forms of energy is known as
(a) Photosynthesis (b) Respiration
(c) Molecular breakup (d) Cell diffusion

14. Oxygenated blood is pumped from heart to rest of the body via ?
(a) Aorta (b) Pulmonary
(c) Pulmonary vein (d) Vena cava

15. Which of the following organ is not involved in excretion?
(a) Lungs (b) Liver
(c) Stomach (d) Skin

16. The process of movement of solvent particles from region of less solute concentration to region of high solute concentration through semi permeable membrane is called .....
(a) Diffusion (b) Osmosis
(c) Transpiration (d) Translocation

17. A ray of light falls normally on the surface of a transparent glass slab. The angle of emergence is-
(a) 0° (b) 90°
(c) 45° (d) 70°

18. An object is placed 20 cm from the concave mirror of focal length 10 cm, then image is formed at
(a) centre of curvature of mirror
(b) behind the mirror
(c) between the mirror and focus
(d) at focus

19. A 6 cm tall object is placed perpendicular to the principal axis of a convex lens of focal length 15 cm. The distance of the object from the lens is 10 cm. The position, of the image is-
(a) 20 cm (b) 30 cm
(c) -30 cm (d) 50 cm

20. A convex lens has a focal length of 10 cm. At what distance from the lens should the object be placed so that it forms a real and inverted image 20 cm away from the lens?
(a) -20 cm (b) -40 cm
(c) -60 cm (d) -80 cm

21. As light travels from a rarer to a denser medium it will have
(a) increased velocity
(b) decreased velocity
(c) decreased wavelength
(d) both (b) and (c)

22. The focal length of a spherical mirror is:
(a) Maximum for red light
(b) Maximum for blue light
(c) Maximum for white light
(d) Same for all lights

23. Which of the following defines the center of curvature of a curved mirror?
(a) The center of the follow glass sphere of which the curved mirror was (previously) a part
(b) The geometric centre of the curved mirror
(c) The radius of the hollow glass sphere of which the curved mirror was (previously) a part
(d) None of these

24. How many times does a ray of light bend on passing through a prism?
(a) Once (b) Twice
(c) Thrice (d) Four times

Section B

Section - B consists of 24 questions (Sl. No.25 to 48). Attempt any 20 questions from this section.
The first attempted 20 questions would be evaluated.

25. The hydrogen ion concentration of solution is 0.001 M. The pH of solution is?
(a) 3 (b) 2
(c) 1 (d) 1.5

26. To a sample of turmeric adulterated with metanil yellow, concentrated hydrochloric acid was added. The colour of the reaction mixture
(a) became green (b) became blue
(c) remained the same (d) disappeared

27. The state in which NaCl is bad conductor of electricity is _____ but, the state in which NaCl is good conductor of electricity is _____.
(a) solid, vapour (b) solid, molten
(c) vapour, molten (d) molten, solid

28. A metal which reacts with cold water vigorously producing hydrogen is:
(a) sodium (b) mercury
(c) tungsten (d) zinc

29. When NaOH and HCl are mixed in equal molar quantities, the result is
(a) the formation of salt $+H_2O$
(b) the formation of salt $+H_2(g)$
(c) the formation of salt $+O_2(g)$
(d) All above are correct

30. Which of the following metals on reacting with sodium hydroxide solution produce hydrogen gas?
1. Cu
2. Al
3. Fe
4. Zn

(a) 2 and 3 (b) 2 and 4
(c) 1 and 4 (d) 2 only

31. **Assertion :** Non-metallic oxides are acidic is nature.
Reason : Non-metallic oxides react with base to form salt and water just like an acid reacts with a base.
(a) Both Assertion and Reason are true and Reason is the correct explanation of the Assertion.
(b) Both Assertion and Reason are true but Reason is not the correct explanation of the Assertion.
(c) Assertion is true but the Reason is false.
(d) Both Assertion and Reason are false.

32. **Assertion :** Equation
$C(s) + O_2(g) \longrightarrow CO_2(g)$ is an example of combination reaction.
Reason : In the given above equation, carbon and oxygen react to give carbon dioxide.
(a) Both Assertion and Reason are True and Reason is the correct explanation of the Assertion.
(b) Both Assertion and Reason are True but Reason is not the Correct explanation of the Assertion.
(c) Assertion is True but the Reason is False.
(d) Both Assertion and Reason are False.

33. **Assertion :** Carbon monoxide is injurious to the health of the individual.
Reason : Carbon monoxide has very strong affinity for the blood.
(a) Both Assertion and Reason are true and Reason is the correct explanation of Assertion.
(b) Both Assertion and Reason are true but Reason is not the correct explanation of Assertion.
(c) Assertion is true but Reason is false.
(d) Both Assertion and Reason are false.

34. **Assertion :** Sunlight reaches us without dispersion in the form of white light and not as its components.
Reason : Dispersion takes place due to variation of refractive index for different wavelength but in vacuum the speed of light is independent of wavelength and hence vacuum is a non-dispersive medium.
(a) Both Assertion and Reason are true and Reason is the correct explanation of Assertion.
(b) Both Assertion and Reason are true but Reason is not the correct explanation of Assertion.
(c) Assertion is true but Reason is false.
(d) Assertion is false but Reason is true.

35. Which of the following substances will not give carbon dioxide on treatment with dilute acid?
(a) Marble (b) Limestone
(c) Baking soda (d) Lime

36.

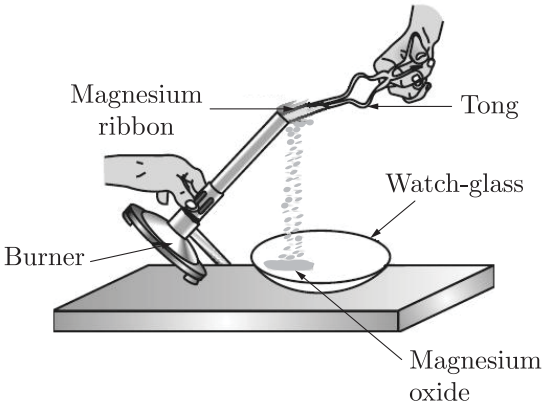

The science teacher ordered to Mohit to do the following acativity with magnesium ribbon:
1. Clean a magnesium ribbon about 3-4 cm long by rubbing it with sandpaper.
2. Hold it with a pair of tongs. Burn it using a spirit lamp or burner and collect the ash so formed in a watch-glass as shown in Figure. Burn the magnesium ribbon keeping it away as far as possible from your eyes.

Which of the following reaction take place here?
(a) $2Mg + O_2 \longrightarrow 2MgO$
(b) $2Mg + H_2 \longrightarrow 2MgH$
(c) $2Mg + N_2 \longrightarrow 2MgN$
(d) $2Mg + He_2 \longrightarrow 2MgHe$

37. The thick stem of trees respire through
(a) Trachea (b) Stomata
(c) Lenticel (d) Gills

38. The excretory unit of the human excretory system is known as?
(a) Nephridia (b) Neuron
(c) Nephron (d) kidneys

39.

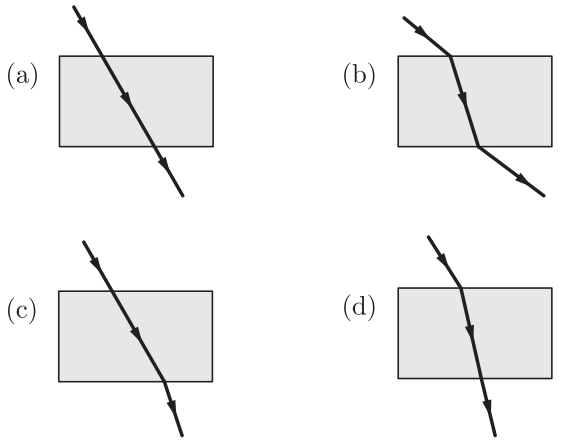

The path of a ray of light coming from air passing through a rectangular glass slab traced by four students are shown in figure. Which one of them is correct?

40.

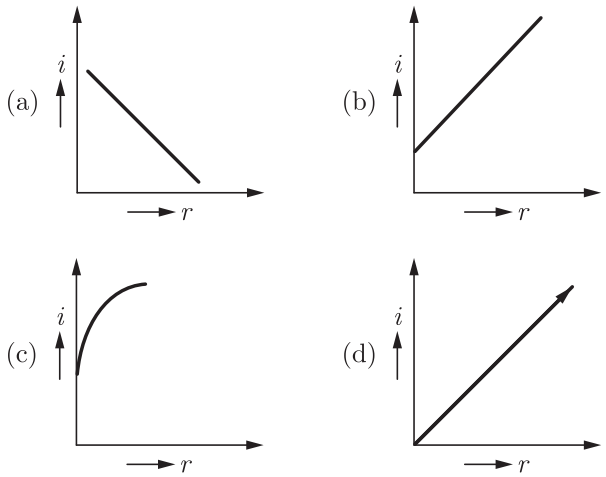

Which of the following correctly represents graphical relation between angle of incidence (i) and angle of reflection (r)?

41.

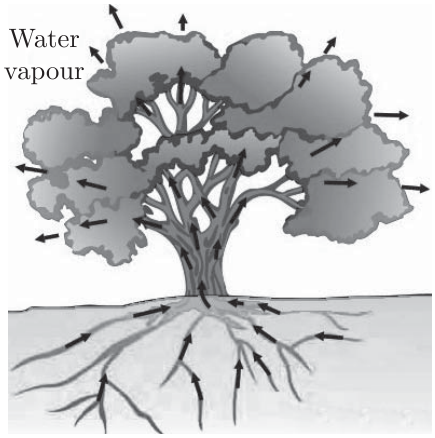

Which process is shown by the following picture?

(a) Movement of food during photosynthesis in a tree
(b) Movement of water during transpiration in a tree
(c) Movement of minerals during in a tree
(d) Movement of carbon dioxide during in a tree

42. An artificial kidney is a device to remove nitrogenous waste products from the blood through-
(a) Diaphragm (b) Dialysis
(c) ECG (d) Electrolysis

43. In which of the following, the image of an object placed at infinity will be highly diminished and point sized?
(a) Concave mirror only
(b) Convex mirror only
(c) Convex lens only
(d) Concave mirror, convex mirror, concave lens and convex lens

44.

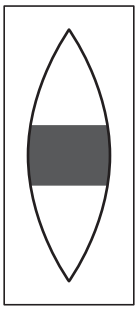

If the central portion of a convex lens is wrapped in black paper as shown in the figure

(a) No image will be formed by the remaining portion of the lens
(b) The full image will be formed but it will be less bright
(c) The central portion of the image will be missing
(d) There will be two images each produced by one of the exposed portions of the lens

45. An object is kept in front of a concave mirror of focal length 20 cm. The image is three times the size of the object. The possible distances of the object from the mirror is-
(a) $\frac{-80}{3}$ (b) $\frac{-40}{3}$
(c) $\frac{-50}{3}$ (d) $\frac{-10}{3}$

46. A convex lens of focal length 25 cm and a concave lens of focal length 10 cm are placed in close contact with each other. The power of this combination is-
(a) 2 D (b) 6 D
(c) -6 D (d) 9 D

47. A convex lens of focal length 20 cm is placed in contact with a concave lens of focal length 10 cm. The power of the combination is-
(a) 10 dioptre (b) -10 dioptre
(c) -5 dioptre (d) 5 dioptre

48. Which of the following metals gives hydrogen with dil. HNO_3?

(a) Al (b) Mg

(c) Az ⟶ (d) Sn

Section C

Section- C consists of three Cases followed by questions. There are a total of 12 questions in this section. Attempt any 10 questions from this section.

The first attempted 10 questions would be evaluated.

Case Based Questions: (49-52)

The pH of a solution is a measure of its hydrogen ion (H^+) concentration. It is measured generally using pH scale. The values on pH scale ranges from 0 to 14. A pH of 1 is very acidic and corresponds to a high concentration of H^+ ions. A pH of 14 is very basic and corresponds to a low concentration of H^+ ions. The pH of a neutral solution is 7. The table given below shows the pH and H^+ ion concentration of some common aqueous solutions. The leftmost column shows the number of moles of H^+ ions in 1 mole of liquid.

The pH and Hydrogen ion (H^+) Concentration of Some Solutions

H^+ Concentration (Moles)	**pH**	**Solution**
10^{-1}	1	
10^{-2}	2	Gastric (stomach) juice, cola, lemon juice
10^{-3}	3	Vinegar
10^{-4}	4	Tomato juice
10^{-5}	5	Black coffee, rain water
10^{-6}	6	Urine
10^{-7}	7	Pure water
10^{-8}	8	Sea water
10^{-9}	9	Baking soda
10^{-10}	10	
10^{-11}	11	Milk of magnesia
10^{-12}	12	Household bleach
10^{-13}	13	Oven cleaner
10^{-14}	14	

49. How is the hydrogen ion concentration and pH related to each other?

(a) They are inversely proportional

(b) They are directly proportional

(c) They are equal

(d) They have no relation

50. Among the given solutions in the above table, the most basic in nature is

(a) pure water (b) oven cleaner

(c) household bleach (d) gastric juice

51. The acid having highest hydrogen ion concentration is one with

(a) $pH = 2.5$ (b) $pH = 1.8$

(c) $pH = 7$ (d) $pH = 10$

52. Which of the following acids is used in making of vinegar?

(a) Nitric acid

(b) Sulphuric acid

(c) Formic acid

(d) Acetic acid

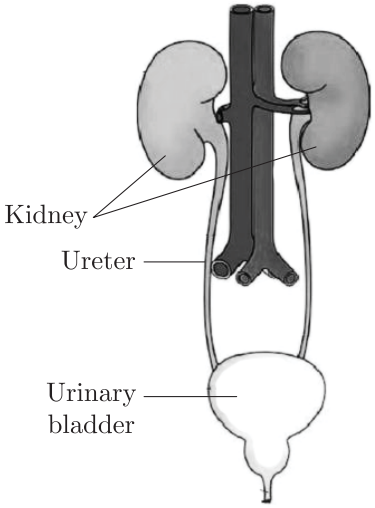

Case Based Questions: (53-56)

The excretory system is a passive biological system that removes excess, unnecessary materials from the body fluids of an organism, so as to help maintain internal chemical homeostasis and prevent damage to the body.

53. Which among the following is the storage organ for urine?

(a) Urter (b) Kidney

(c) Urinary bladder (d) Urethra

54. The main function of ureter is
(a) contain urine till is released out
(b) carry urine from kidney to urinary bladder
(c) guard the urethra
(d) passage through which urine is excreted out of the body

55.

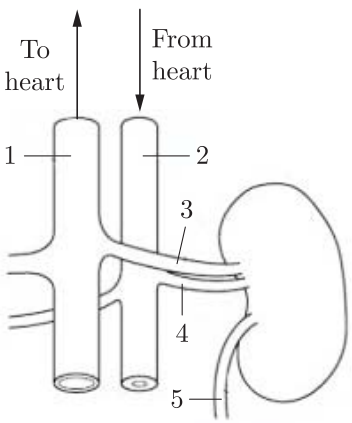

The diagram shows a kidney and its associated vessels.

Which structure have the most and least urea concentration?

	Most	Least
(a)	1	2
(b)	4	1
(c)	4	3
(d)	5	3

56. If Henle's loop were absent from mammalian nephron, which one of the following to be expected?
(a) There will be no urine formation
(b) There will be hardly any change in the quality and quantity of urine formed
(c) The urine will be more concentrated
(d) The urine will be more dilute

Case Based Questions: (57-60)

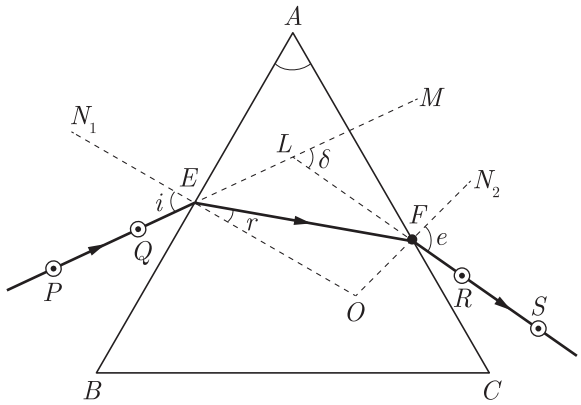

Refer to the path of rays of light through a glass prism. Now answer the following questions.

57. A glass prism has
(a) six rectangular surfaces
(b) four rectangular surfaces
(c) two triangular bases and three rectangular surfaces
(d) none of the above.

58. In passing through a glass prism, a ray of light undergoes how many refractions?
(a) One (b) Two
(c) Three (d) Four

59. Two refractions on passing through the prism occur at
(a) E and A (b) E and B
(c) A and B (d) E and F

60. Angle of deviation is
(a) $\angle MLF$ (b) $\angle FEO$
(c) $\angle LEF$ (d) none of these

SAMPLE PAPER - 26 Answer Key

Paper Q. no.	Correct Option	Chapter no	Question Bank Q. no.
1.	(a)	Ch-1	32
2.	(a)	Ch-2	97
3.	(a)	Ch-3	99
4.	(a)	Ch-1	46
5.	(d)	Ch-2	44
6.	(a)	Ch-1	141
7.	(a)	Ch-1	56
8.	(a)	Ch-2	125
9.	(d)	Ch-2	127
10.	(c)	Ch-1	139
11.	(b)	Ch-4	210
12	(a)	Ch-4	58
13	(a)	Ch-4	25
14	(a)	Ch-4	133
15	(c)	Ch-4	135
16	(b)	Ch-4	150
17	(a)	Ch-5	27
18	(a)	Ch-5	171
19	(c)	Ch-5	43
20	(a)	Ch-5	44
21	(d)	Ch-5	48
22	(d)	Ch-5	New
23	(a)	Ch-5	New
24	(b)	Ch-6	17
25	(a)	Ch-2	135
26	(c)	Ch-2	108
27	(b)	Ch-3	38
28	(a)	Ch-3	42
29	(a)	Ch-2	142
30	(b)	Ch-3	100
31	(a)	Ch-2	164

Paper Q. no.	Correct Option	Chapter no	Question Bank Q. no.
32	(a)	Ch-1	154
33	(b)	Ch-4	226
34	(a)	Ch-6	64
35	(d)	Ch-2	22
36	(a)	Ch-1	180
37	(c)	Ch-4	113
38	(c)	Ch-4	128
39	(b)	Ch-5	54
40	(d)	Ch-5	63
41	(b)	Ch-4	143
42	(b)	Ch-4	159
43	(d)	Ch-5	58
44	(b)	Ch-5	81
45	(a)	Ch-5	26
46	(c)	Ch-5	35
47	(c)	Ch-5	90
48	(b)	Ch-3	4
49	(a)	Ch-3	213
50	(b)	Ch-3	214
51	(b)	Ch-3	215
52	(d)	Ch-3	216
53	(c)	Ch-4	New
54	(b)	Ch-4	New
55	(d)	Ch-4	New
56	(d)	Ch-4	New
57	(b)	Ch-5	69
58	(b)	Ch-5	70
59	(d)	Ch-5	71
60	(a)	Ch-5	72