9 How Many Times?

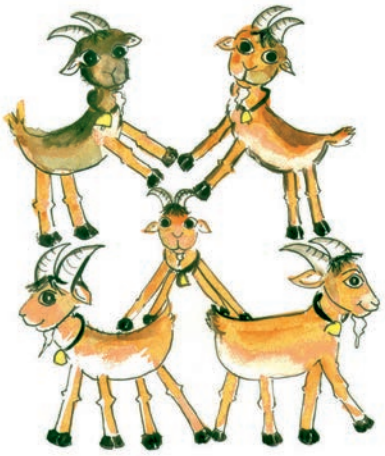

Leggy Animals

There are 5 goats.

How many legs altogether?

4 + 4 + 4 + 4 + 4 = 20

or 5 times 4 is 20

or 5 × 4 = 20

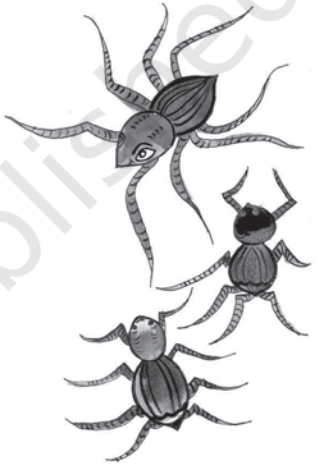

How many spiders?_____

One spider has _____ legs.

In all, spider legs are 3 times _____

or ____ + ____ + ____ = _____

or 3 × _____ = _____

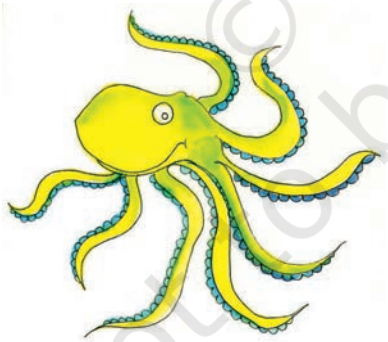

Do you know this leggy fellow?

This is an octopus.

It lives in the sea.

It also has 8 legs.

So how many legs altogether do 5 octopuses have?

____ + ____ + ____ + ____ + ____ = _____

or 5 times _____ = _____

or 5 × _____ = _____

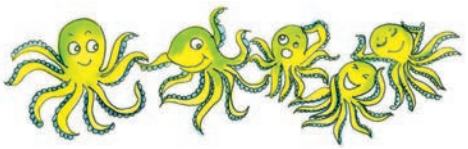

Give me your hand, hand, hand, ...!

© NCERT not to be republished

Find the Number without Counting

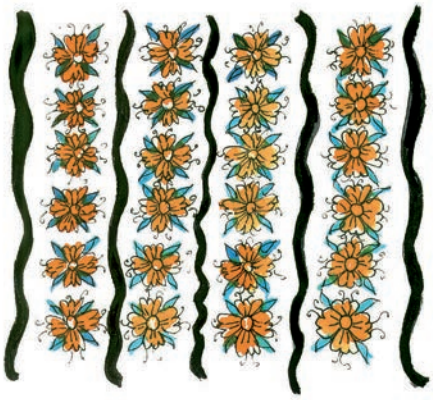

How many flowers in a flower bed?

It has 4 columns. Each column has 6 flowers. So altogether the flower bed has 4 times 6 flowers,

6 + 6 + 6 + 6 = 24 or
4 × 6 = 24

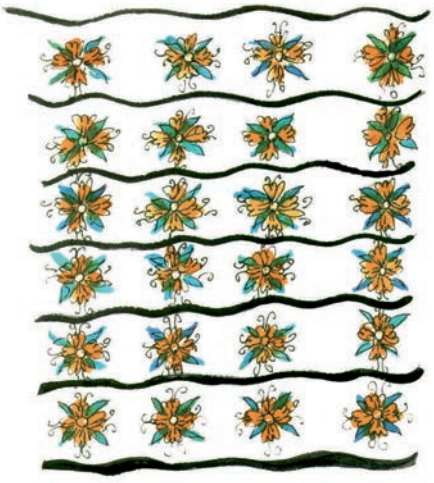

Let's try another way. The flower bed has 6 rows. Each row has 4 flowers. Altogether the flower bed has 6 times 4 flowers,

4 + 4 + 4 + 4 + 4 + 4 = 24
or 6 × 4 = 24

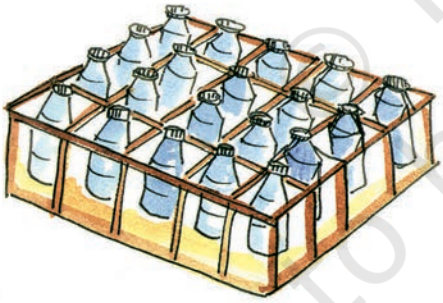

In the same way, how many bottles are these?

_____ times _____ = _____ bottles

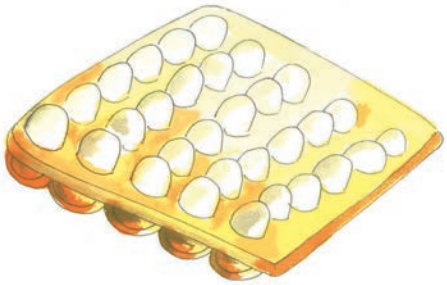

How many eggs?

_____ times _____ = _____ eggs

© NCERT not to be republished

Practice Time

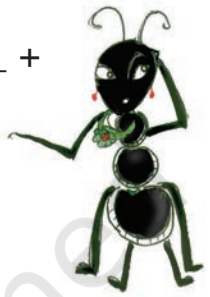

A. *Rewrite using the + sign.*

2 × 5 is 2 times 5 or 5 + 5

4 × 18 is 4 times ____ or ____ + ____ + ____ + ____

3 × 20 is ____ times ____ or ____ + ____ + ____

8 × 9 is ____ times ____ or ____ + ____ + ____ + ____ + ____ + ____ + ____ + ____

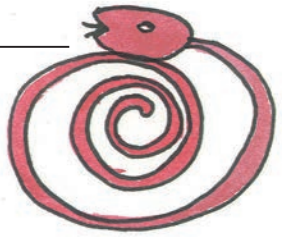

B. *Tell how many times!*

9 + 9 + 9 + 9 + 9 + 9	= 6 × 9	= 54
4 + 4 + 4 + 4 + 4	= 5 × 4	= 20
8 + 8 + 8	= ____ × 8	= _____
3 + 3 + 3 + 3 + 3	= 5 × ____	= _____
30 + 30 + 30	= ____ × ____	= _____
7 + 7 + 7 + 7 + 7 + 7	= ____ × ____	= _____
12 + 12 + 12 + 12	= ____ × 12	= _____
6 + 6 + 6	= ____ × ____	= _____
10 + 10 + 10 + 10	= ____ × ____	= _____
2 + 2 + 2 + 2 + 2	= ____ × ____	= _____
6 + 6 + 6 + 6 + 6 + 6 + 6	= ____ × ____	= _____

© NCERT not to be republished

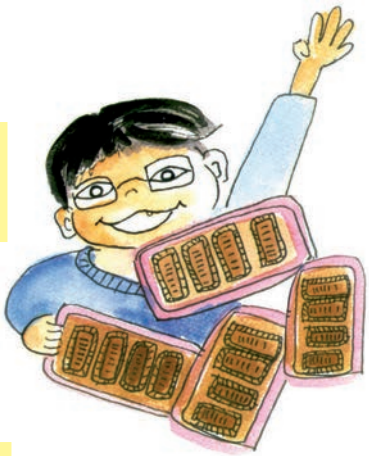

C. Ramu bought 4 packets of biscuits. Each packet has 4 biscuits. How many biscuits did Ramu buy?

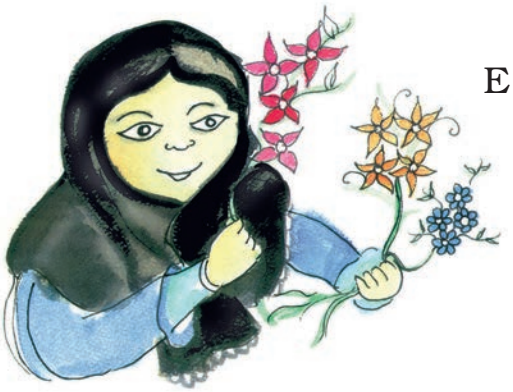

D. There are 12 desks in a classroom. Each desk has 4 legs. What is the total number of legs of the desks?

E. Sabiha brought home 3 bunches of flowers. Each bunch has 4 flowers. How many flowers were there?

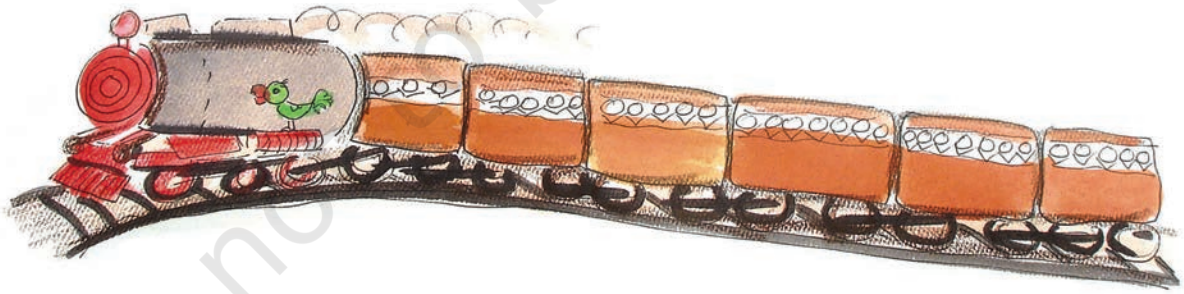

F. One rail coach has 8 wheels. How many wheels in all in 6 coaches?

After children attempt word problems, there should be a discussion on how they arrived at their answers. This will help children develop a conceptual understanding of multiplication.

© NCERT not to be republished

How Many Times 2?

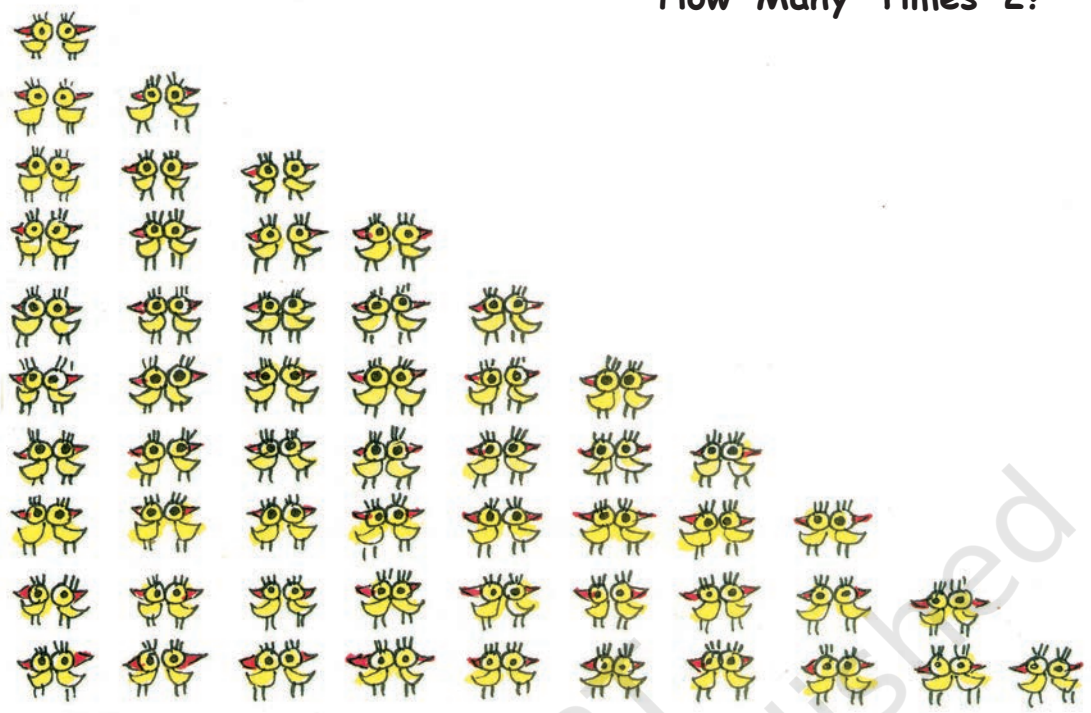

1 time 2	is 2	or 1 × 2	= 2
2 times 2	is 4	or 2 × 2	= 4
3 times 2	is 6	or 3 × 2	= 6
4 times 2	is ____	or 4 × 2	= ____
5 times 2	is ____	or 5 × 2	= ____
6 times 2	is ____	or 6 × 2	= ____
____ times 2	is ____	or ____ × 2	= ____
____ times ____	is ____	or 8 × 2	= ____
____ times ____	is ____	or 9 × 2	= ____
____ times ____	is ____	or 10 × 2	= ____

© NCERT not to be republished

Jump with Me

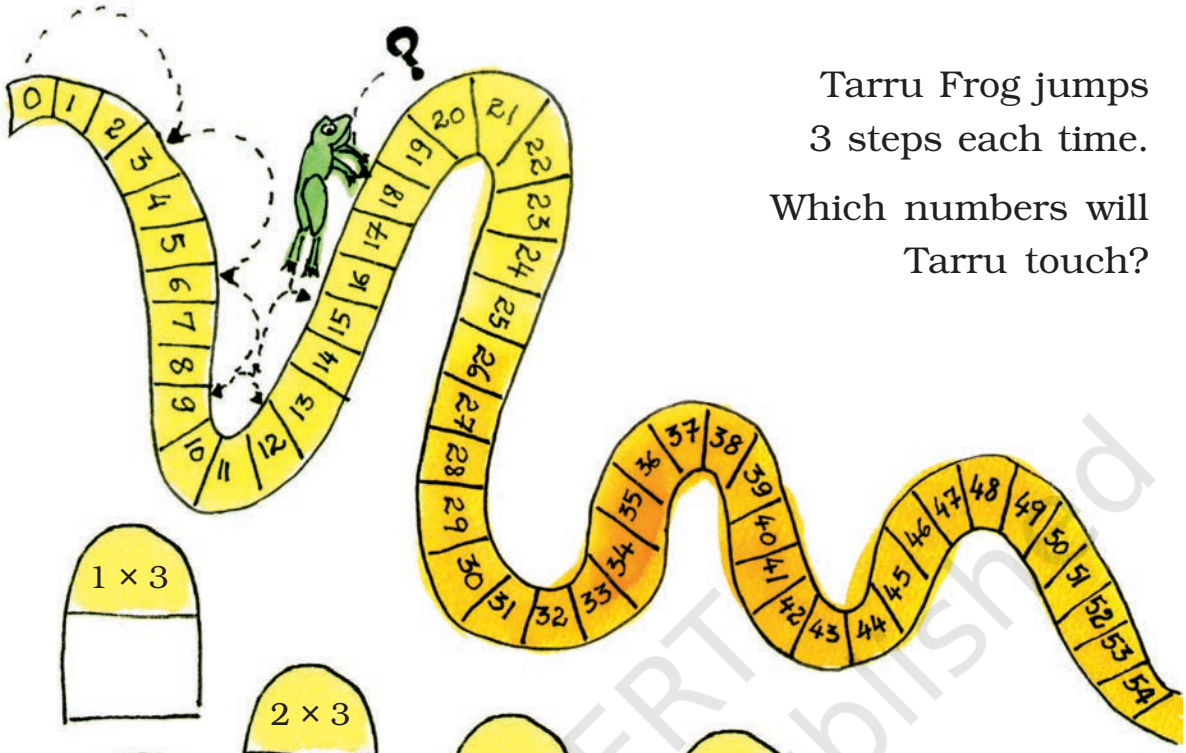

Tarru Frog jumps 3 steps each time.

Which numbers will Tarru touch?

1 × 3

2 × 3

3 × 3

4 × 3

5 × 3

6 × 3

7 × 3

8 × 3

9 × 3

10 × 3

11 × 3

12 × 3

13 × 3

14 × 3

15 × 3

© NCERT not to be republished

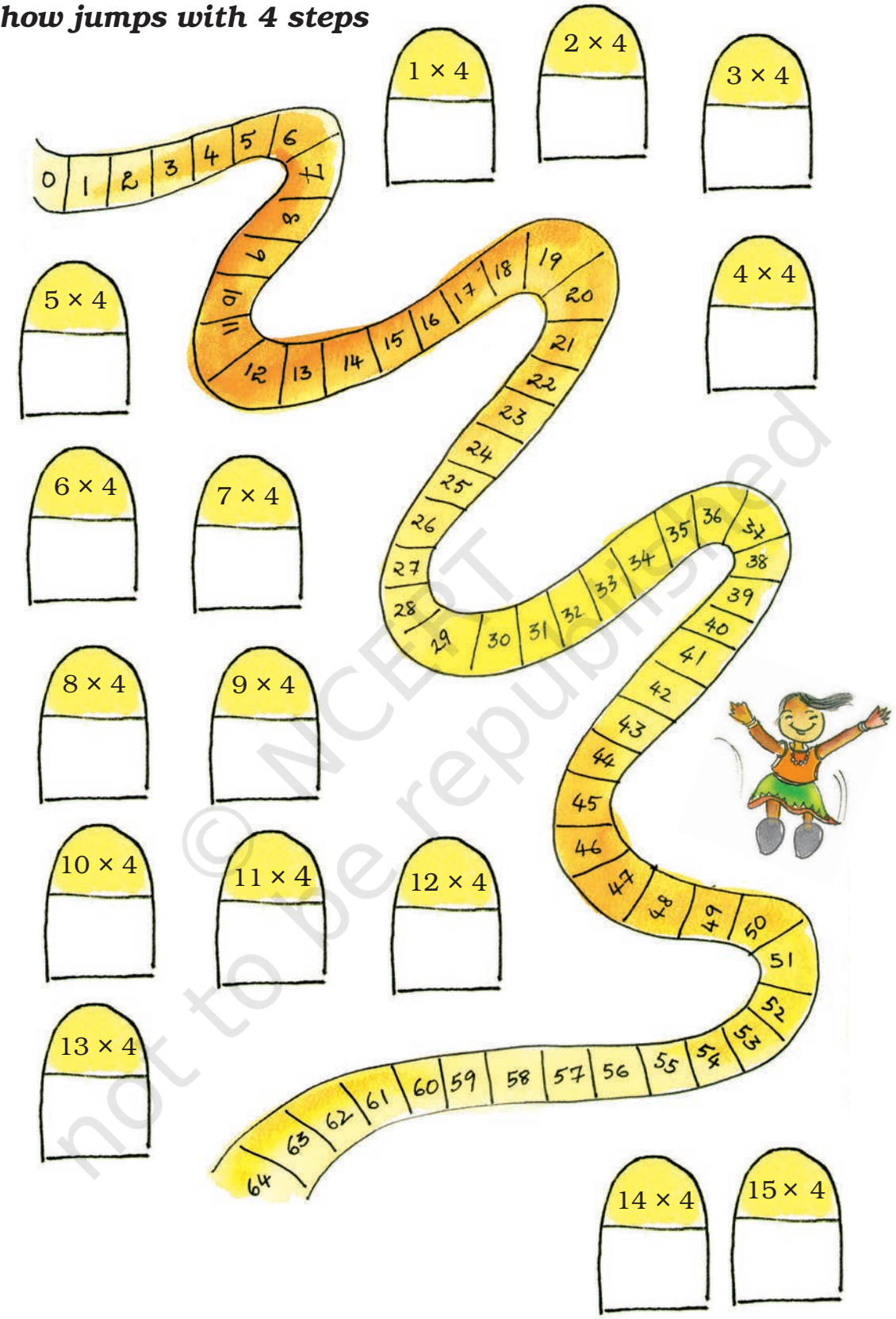

Show jumps with 4 steps

© NCERT not to be republished

Try jumps with seven steps

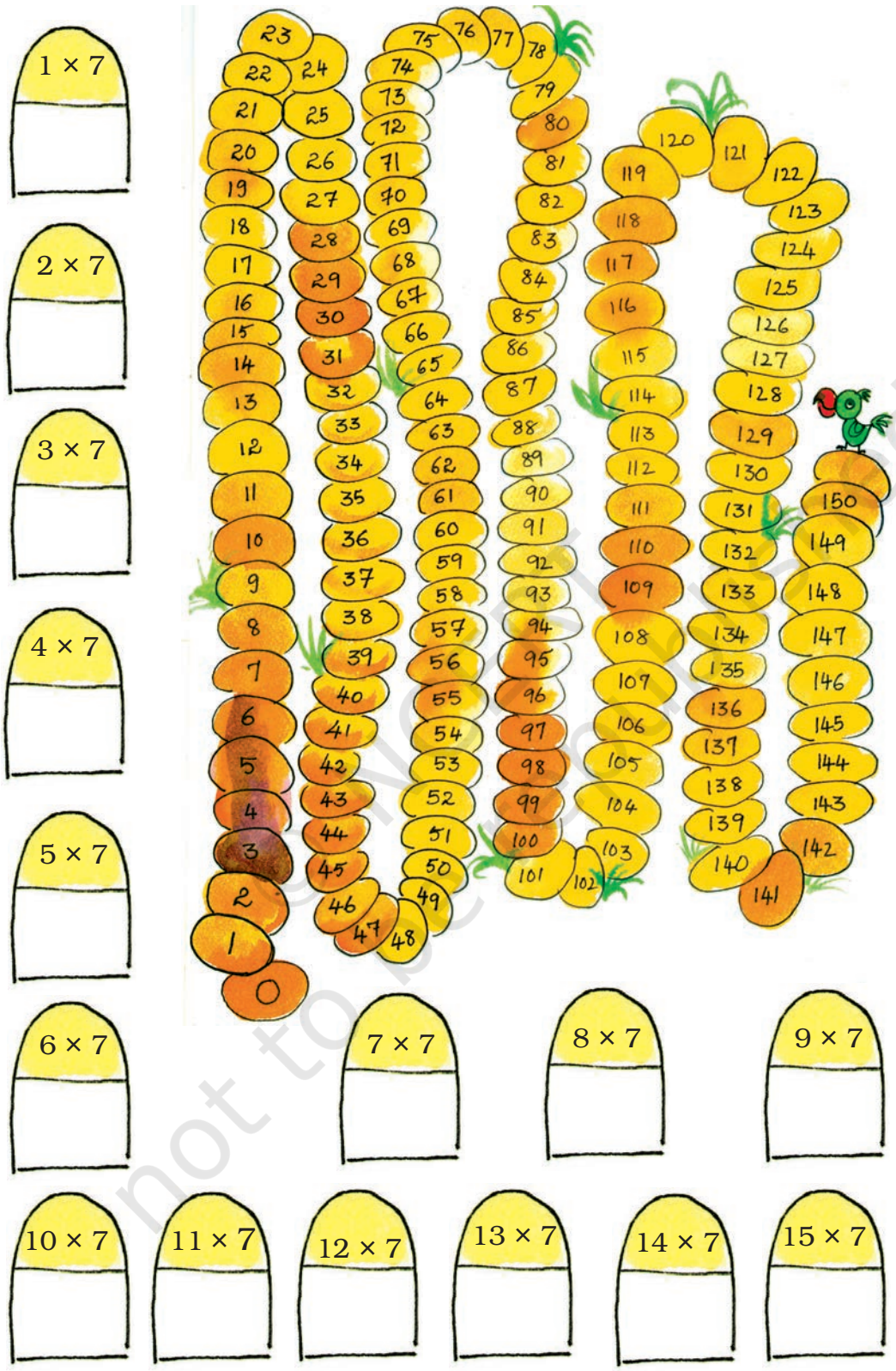

© NCERT not to be republished

Stick Play

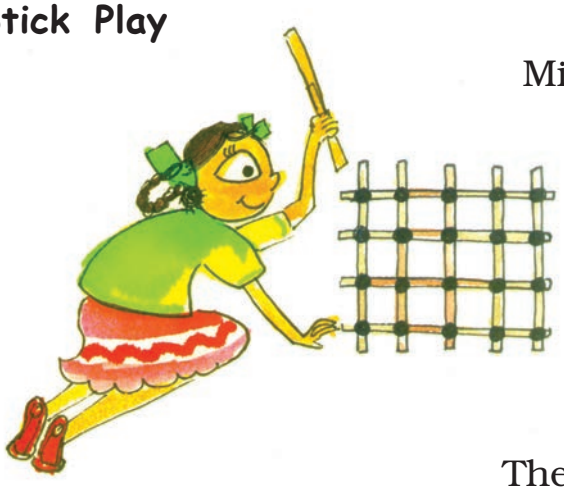

Mithu had some sticks. She arranged them like this:

1 time 5 = 5

2 times 5 = 10

3 times 5 = 15

4 times 5 = 20

Then she counted how many times the sticks were crossing each other. She found that

4 times 5 = 4 × 5 = 20

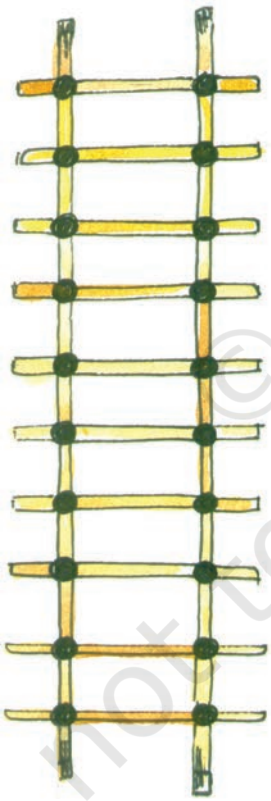

Let's try making a 2 times table with sticks:

1 × 2 = 2

2 × 2 = 4

3 × 2 = 6

4 × 2 =

5 × 2 =

6 × 2 =

7 × 2 =

8 × 2 =

9 × 2 =

10 × 2 =

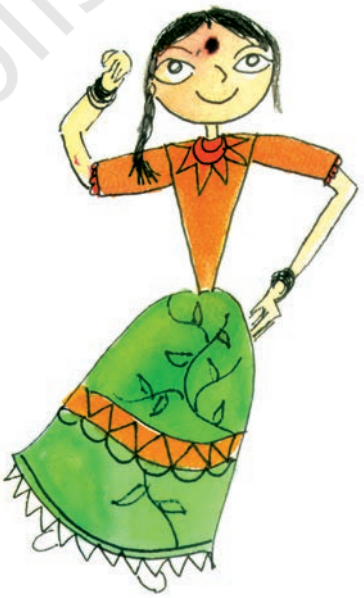

Children can be given 16 and 24 sticks to arrange and encouraged to try different arrangements like 4 × 4, 2 × 8, 8 × 2 for 16 sticks and 12 × 2, 8 × 3, 4 × 6, 6 × 4, 3 × 8, 2 × 12 for 24 sticks.

© NCERT not to be republished

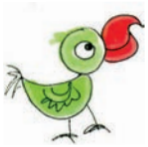

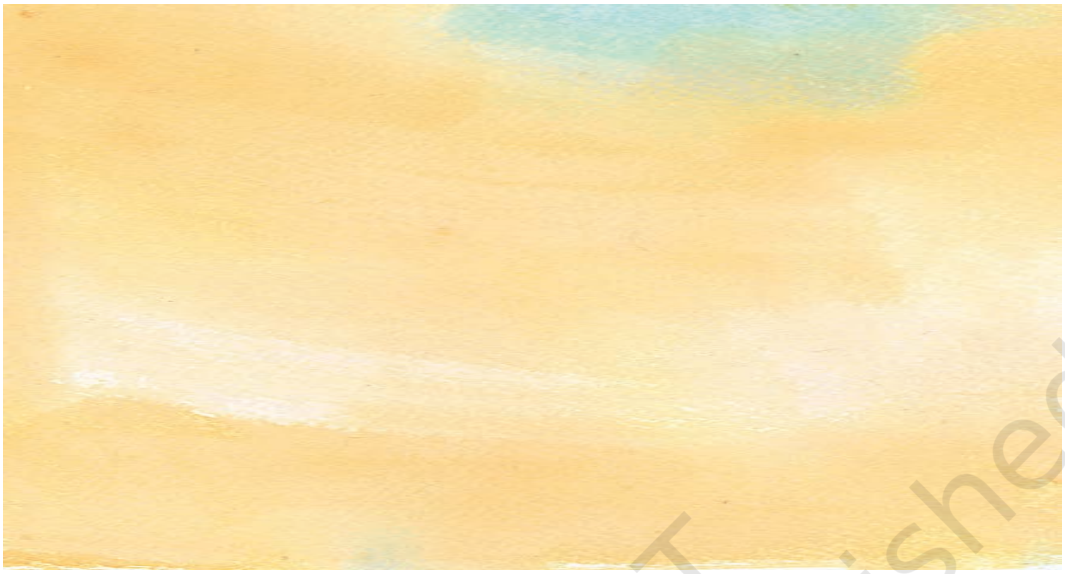

Now draw sticks to make the multiplication table of 6:

Shopping with Tables

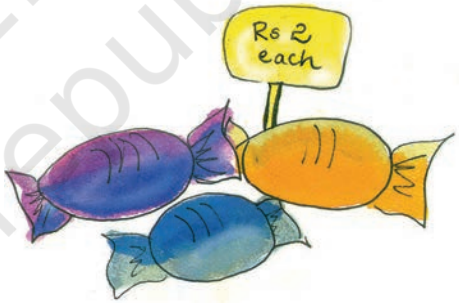

How much do these things cost?

4 toffees cost _____ rupees.

[Hint: 4 × 2]

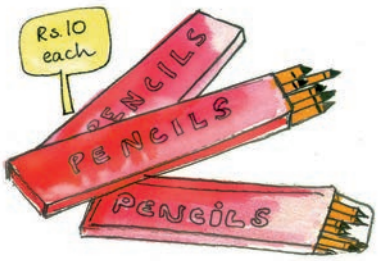

3 pencil boxes cost _____ rupees.

10 pencil boxes cost _____ rupees.

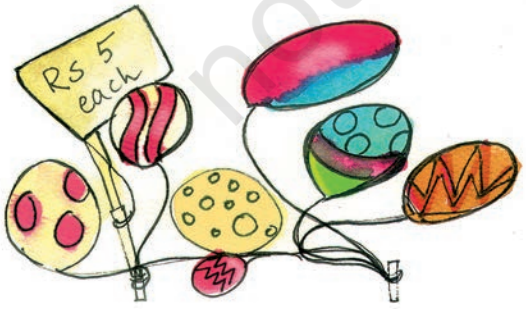

9 balloons cost _____ rupees.

© NCERT not to be republished

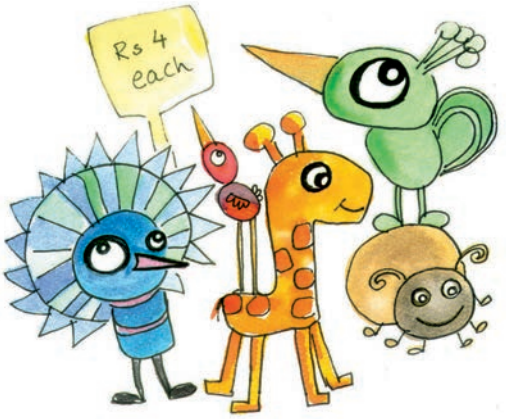

5 toys cost _____ rupees.

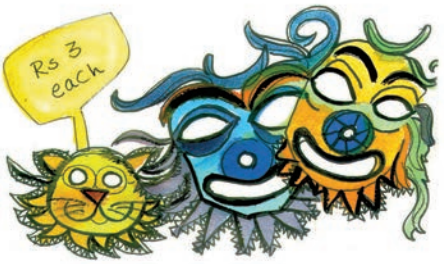

7 face masks cost _____ rupees.

Practice Time

A. Complete the following:

2×7 = _____	3×9 = _____
4×9 = _____	5×2 = _____
5×8 = _____	3×10 = _____
10×6 = _____	2×8 = _____
5×9 = _____	10×8 = _____

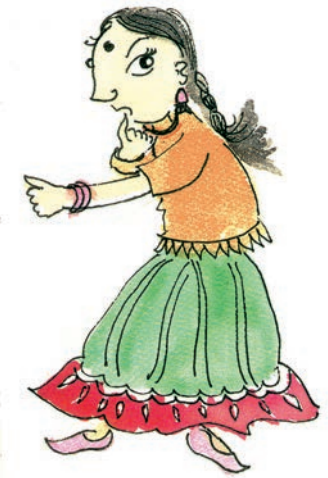

B. Look at the patterns and complete them.

3, 6, 9, _____, _____, _____.

2, 4, 6, _____, _____, _____.

10, 20, 30, _____, _____, _____.

4, 8, 12, _____, _____, _____.

5, 10, 15, _____, _____, _____.

30, 60, 90, _____ , _____, _____.

© NCERT not to be republished

C. Complete the multiplication tree

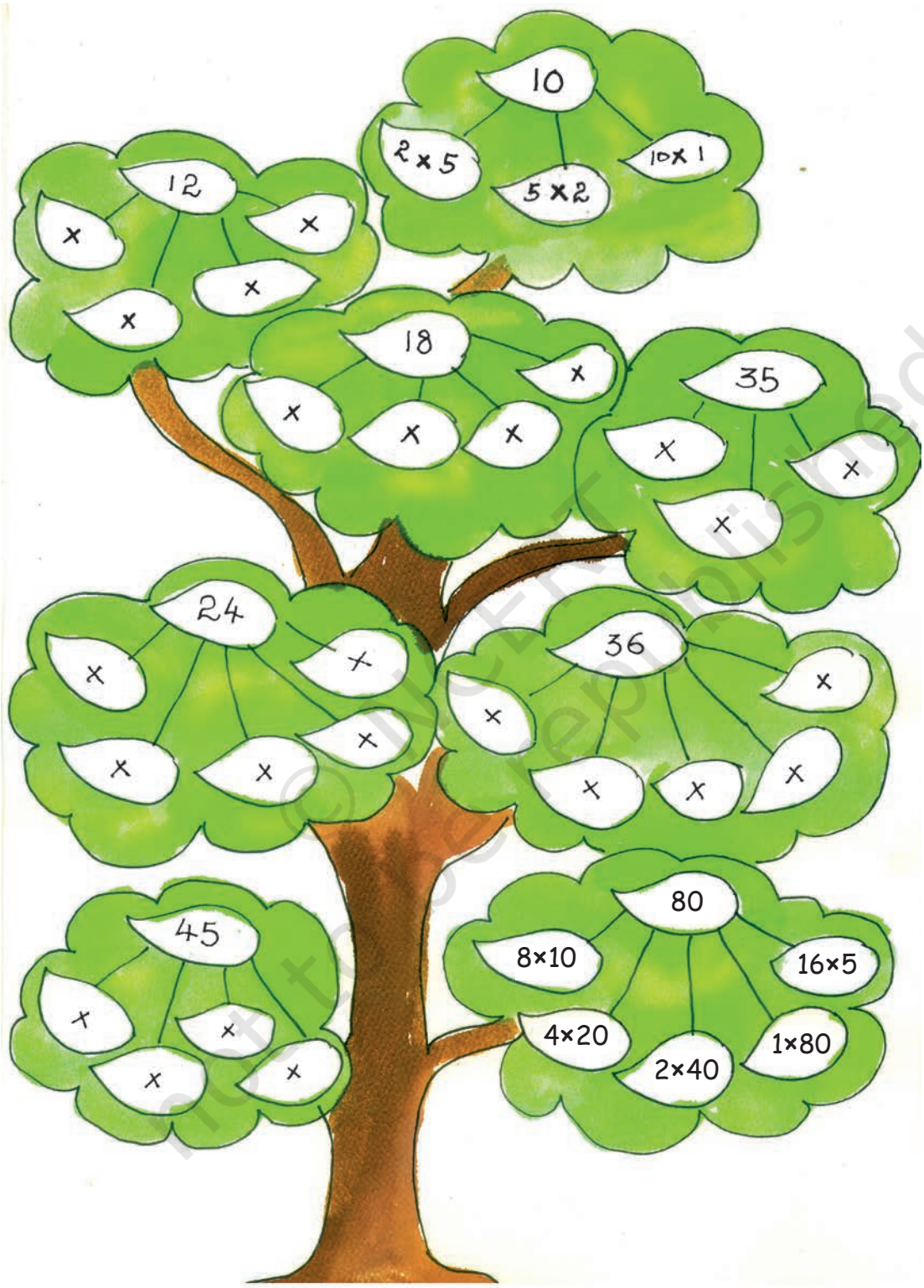

© NCERT not to be republished

D. How many in all?

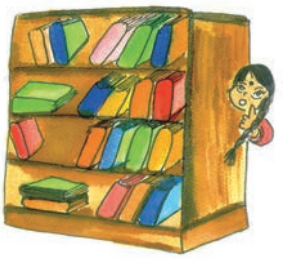

- The almirah has 4 shelves. There are 5 books in each shelf. How many books are in the almirah?

  4 × 5 = 20 books

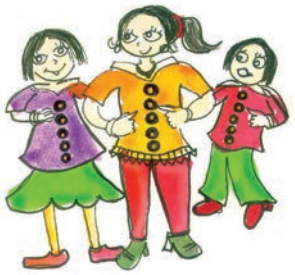

- A shirt has 5 buttons. How many buttons would 3 shirts have?

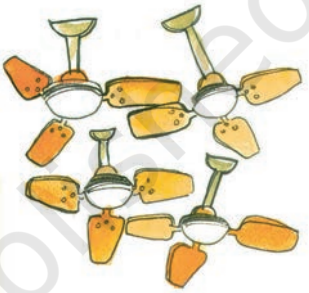

- There are four fans. Each fan has 3 blades. What is the total number of blades in all?

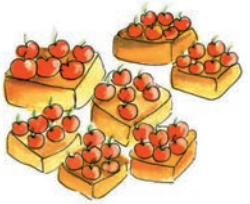

- A box contains 6 apples. How many apples in all will seven boxes have?

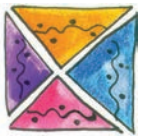

- How many corners would 4 triangles have?

E. Some multiplication facts:

- 8 × 3 = _____
- 3 × ____ = _____
- ____ × ____ = 42
- 5 × ____ = 40
- ____ × ____ = 54
- 5 × ____ = 35
- ____ × 6 = 36
- 10 × ____ = _____
- ____ × 9 = 36
- ____ × 7 = 28

© NCERT not to be republished

Multiplication Table of 1

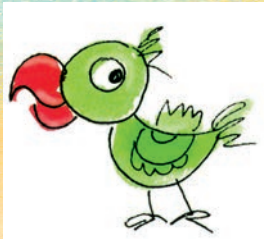

one time one is	1 × 1 =	1
two times one is	2 × 1 =	2
three times one is	3 × ____	= ____
four times one is	____ × ____	= ____
_____ times one is	____ × ____	= ____
_____ times one is	____ × ____	= ____
_____ times one is	____ × ____	= ____
_____ times one is	____ × ____	= ____

Multiplying Big Numbers

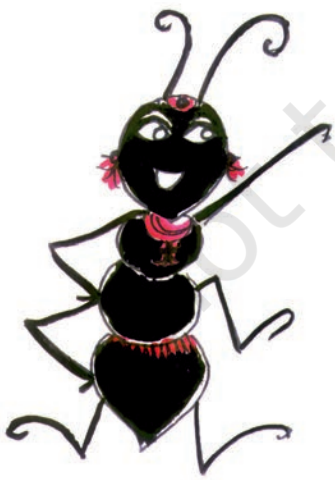

A. Two toffees were given to each student in the class. If there were 34 students, how many toffees were given in all?

Total students present = 34

Each student gets 2 toffees.

So total number of toffees given is 34 × 2.

34x2 is 34 times 2
30 times 2 is 60.
So the answer is more than 60.
40 times 2 is 80.
So the answer is less than 80.
What is the answer?

© NCERT not to be republished

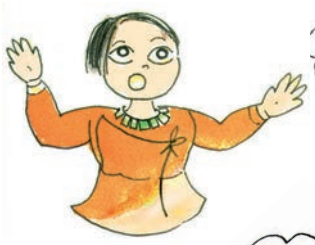

How can we find 34 times 2?

I know!

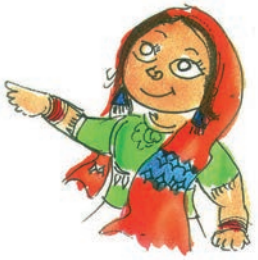

What's this?

Bharti wrote

	30	4
2		

See, 34 is 30 and 4. Right?

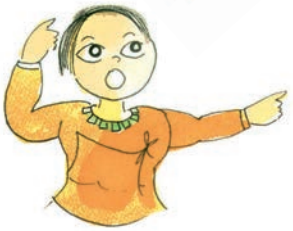

Next Bharti wrote

	30	4
2	2 × 30 **60**	2 × 4 **8**

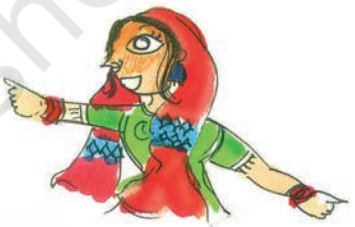

30 times 2 is 60 and 4 times 2 is 8.

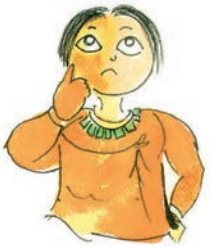

But what's the answer?

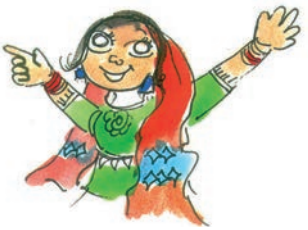

Just add the numbers in the boxes, and you get the answer 60 + 8 = 68 68 toffees in all.

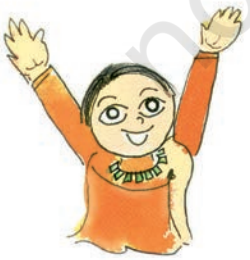

Wow! That's smart.

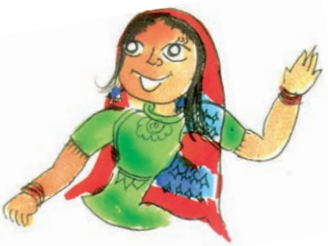

© NCERT not to be republished

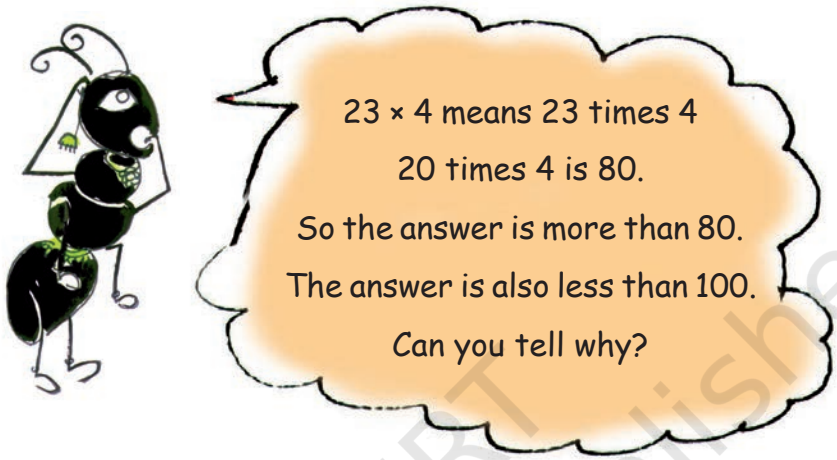

B. In a picnic 4 fruits were given to every student. The number of students was 23. Find out the total number of fruits given.

Number of students in the picnic = 23

Fruits given to each student = 4

Total number of fruits = 23 × 4

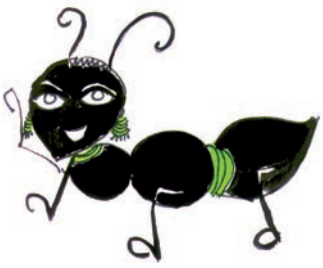

Let us try if we can do this by Bharti's method.

	20	3
4	20 × 4 **80**	3 × 4 **12**

Adding 80 and 12 gives

$$\begin{array}{r} 80 \\ +\ 12 \\ \hline 92 \\ \hline \end{array}$$

So 23 times 4 is 92.

The activities given in this chapter are designed to develop children's conceptual understanding of multiplication. The standard method for multiplying larger numbers may be efficient, but teaching it too early may actually hinder learning. The method given here builds on children's growing sense of two-digit and three-digit numbers. Children should also be encouraged to estimate the result of the operation.

© NCERT not to be republished

Practice Time

A. Multiply:

- 22 × 3 =
- 21 × 4 =
- 11 × 5 =
- 20 × 4 =
- 26 × 4 =
- 25 × 3 =
- 35 × 3 =
- 32 × 5 =
- 43 × 2 =
- 24 × 2 =
- 30 × 5 =
- 23 × 9 =
- 38 × 2 =
- 24 × 5 =
- 48 × 4 =
- 58 × 2 =

B. First guess the answer and then calculate:

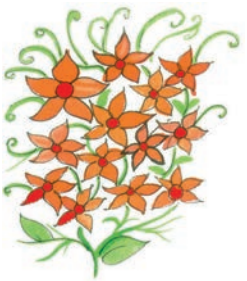

- A flower has five petals. A bunch of flowers has 13 flowers. How many petals are there in the bunch?

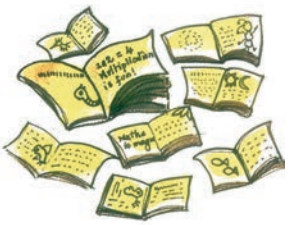

- A book has 64 pages. What will be the total number of pages in 8 such books?

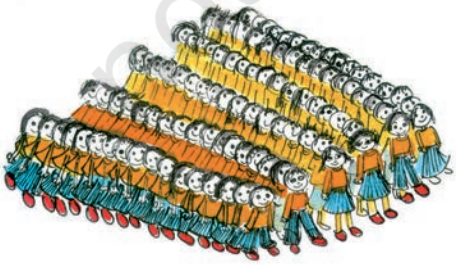

- Students stand in rows in the assembly. There are six rows of students. Each row has 17 students. How many students are there?

© NCERT not to be republished

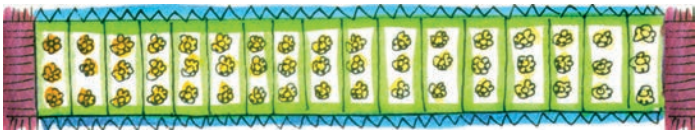

✺ A design has 3 flowers in it. A piece of cloth has 17 such designs. How many flowers will be on the cloth?

How many in 23 dozen?

Many things are sold by the dozen. For example, bangles and bananas are often sold by the dozen.

1 dozen bananas means 12 bananas.

So 23 dozen bananas is

23 × 12 bananas.

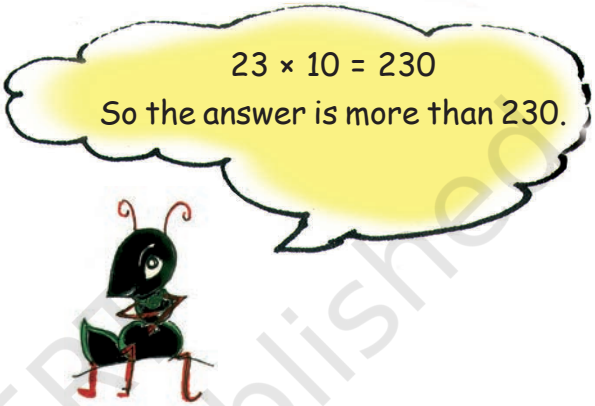

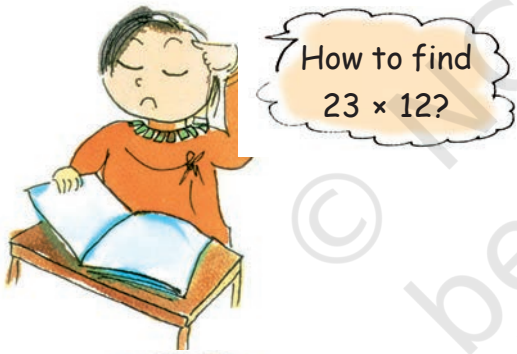

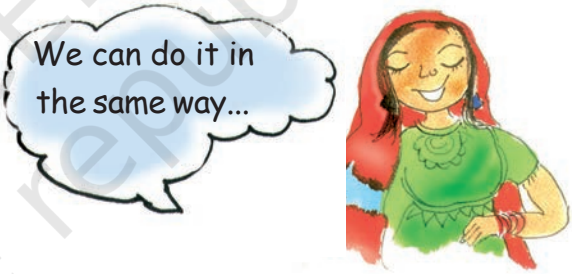

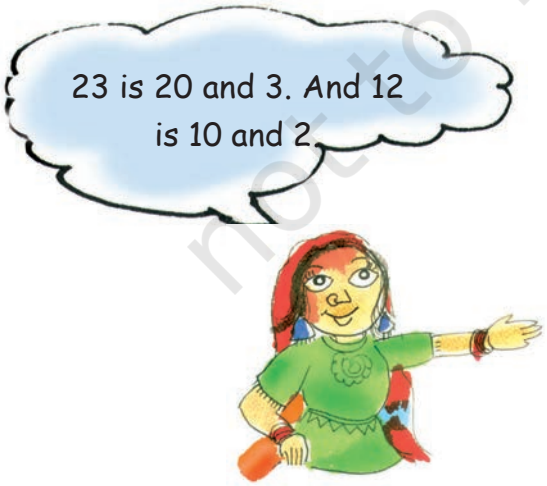

Bharti wrote

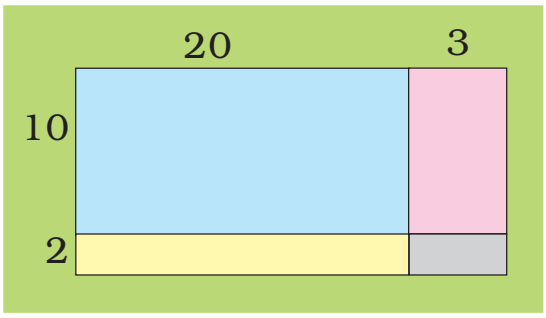

© NCERT not to be republished

Next Bharti wrote

	20	3
10	20 × 10 **200**	3 × 10 **30**
2	20 × 2 **40**	3 × 2 **6**

And Bharti wrote

$$\begin{array}{r} 200 \\ 40 \\ 30 \\ +\ \ 6 \\ \hline 276 \end{array}$$

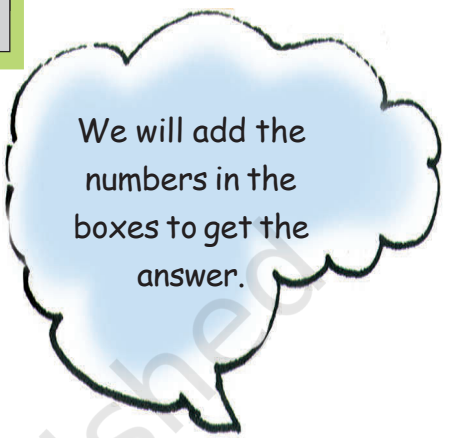

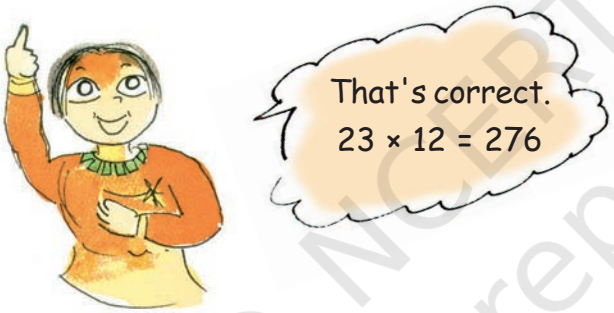

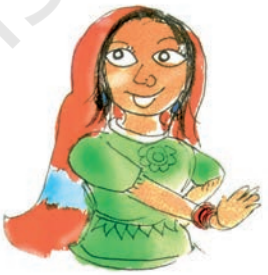

So 23 dozen bananas is 276 bananas.

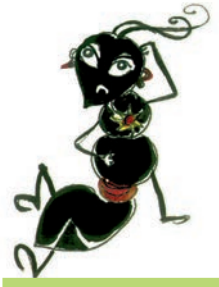

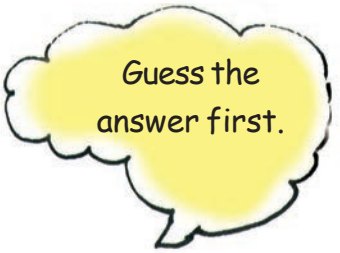

Now try doing 43 × 13

43 is 40 and 3

13 is 10 and 3

We write the numbers in the boxes as shown.

	40	3
10	40 × 10 **400**	3 × 10 **30**
3	40 × 3 **120**	3 × 3 **9**

© NCERT not to be republished

Add the numbers in the boxes:

$$\begin{array}{r} 400 \\ 120 \\ 30 \\ +\ \ 9 \\ \hline 559 \end{array}$$

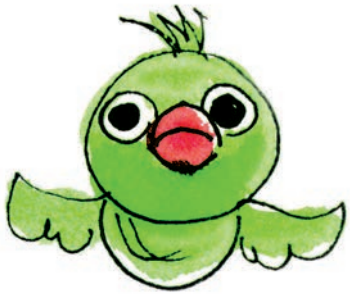

So 43 × 13 = 559

Practice Time

First guess the answer and then check it by calculating :

42 × 23 = _____ 73 × 11 = _____

51 × 13 = _____ 54 × 12 = _____

25 × 36 = _____ 12 × 14 = _____

Multiplication Patterns

A. 9 × 1 = 9

9 × 2 = 18	1 + 8 = 9
9 × 3 = 27	2 + 7 = 9
9 × 4 = 36	3 + 6 = 9
9 × 5 = 45	4 + 5 = 9
9 × __ = ___	__ + __ = ___
9 × __ = ___	__ + __ = ___
9 × 8 = ___	__ + __ = ___

Did you see the pattern in the 9 times table? What numbers are adding up to 9?

Observing patterns in multiplication tables deepens the understanding of the number system.

© NCERT not to be republished

B. Complete the grid by multiplying the numbers

×	1	2	3	4	5	6	7	8	9	10
1	1	2	3	4	5	6	7	8	9	10
2	2	4	6	8	10	12	14	16	18	20
3	3	6	9	12	15	18	21	24	27	30
4										
5										
6										
7										
8										
9										
10										

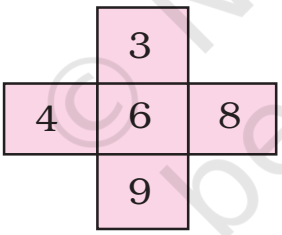

Look at the cross in your grid.

Add the numbers together from top to bottom.

3 + 6 + 9 = 18

Add the numbers together from left to right.

4 + 6 + 8 = 18

The total is the same.

Look for other such crosses and copy them in your notebook.

© NCERT not to be republished

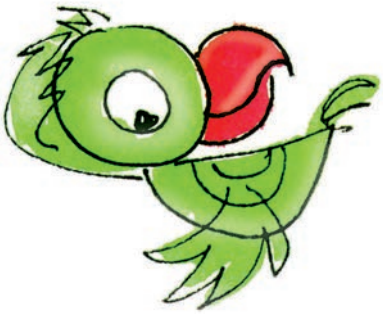

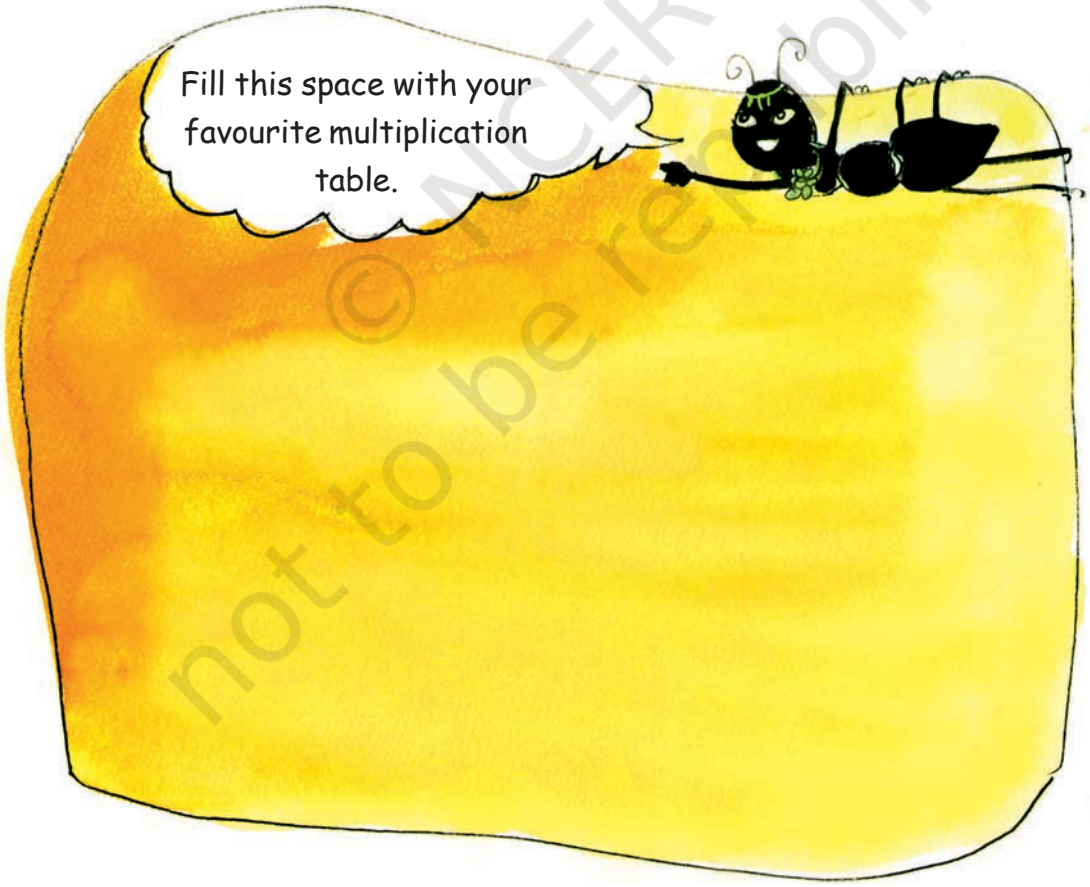

C. ✺ Mark the numbers 1–10 in the same grid in one colour.

✺ Mark the numbers 12–20 in another colour.

✺ Similarly mark 21–30 in a third colour.

Do you see any colour pattern?

© NCERT not to be republished