NCERT Solution for Class 1 Mathematics
Chapter 13
How Many

Q1:

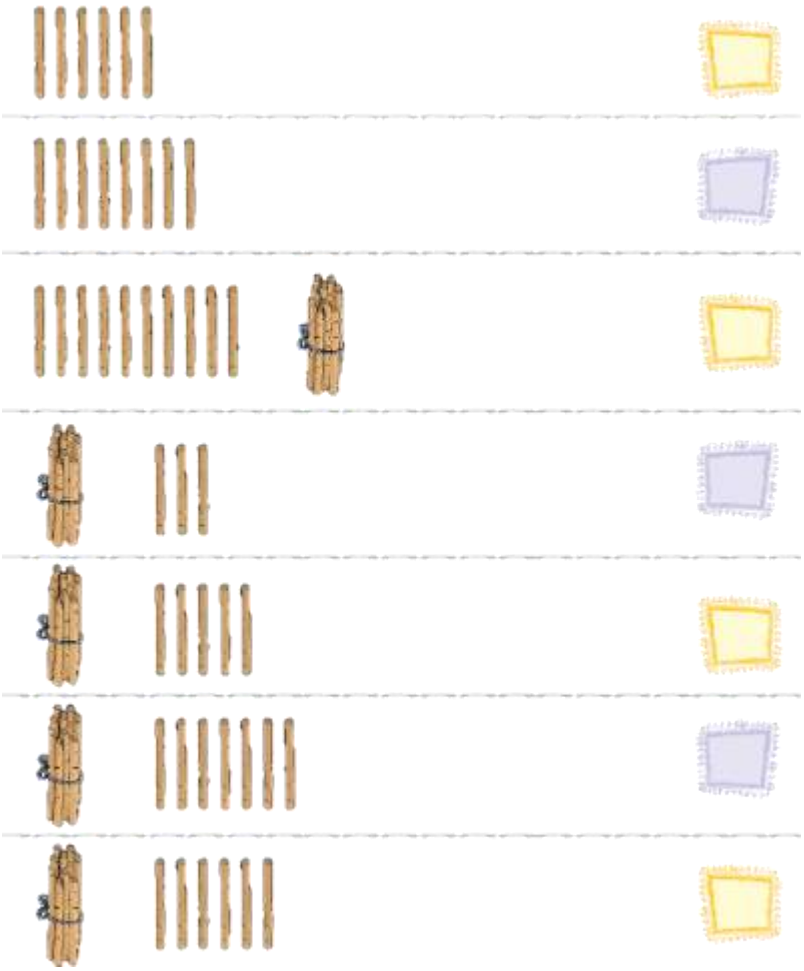

Write the number of sticks.

Answer:

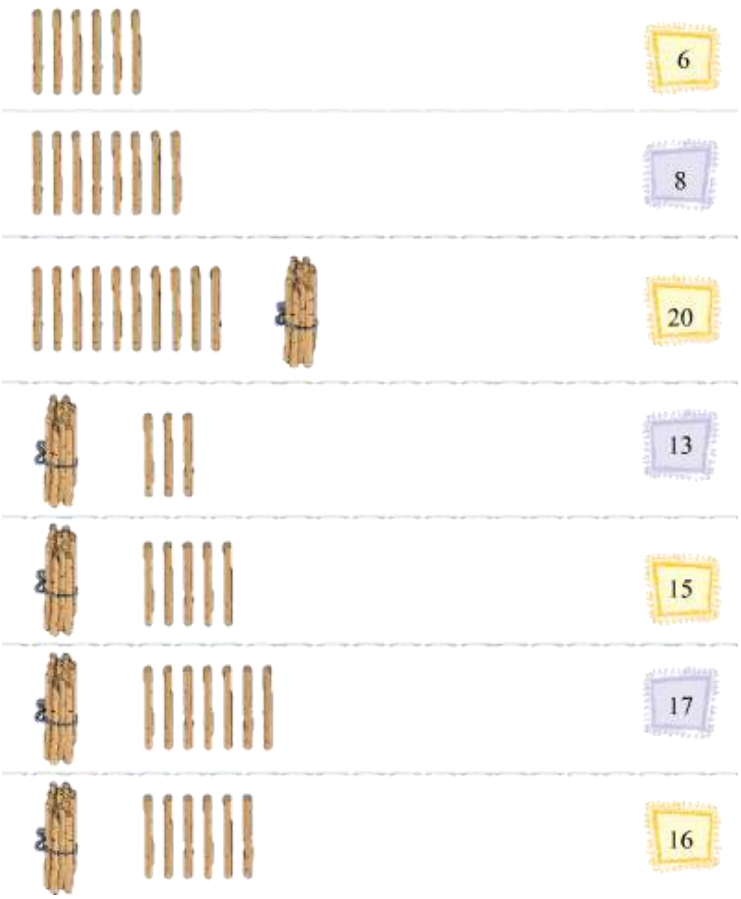

Q2:

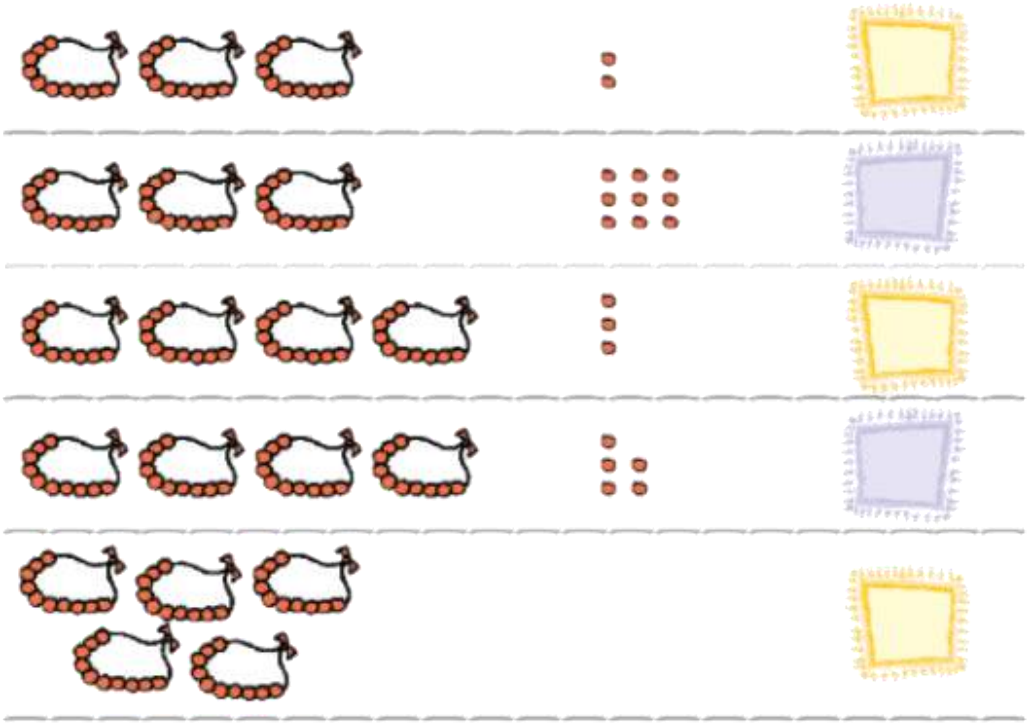

How many beads?

Answer:

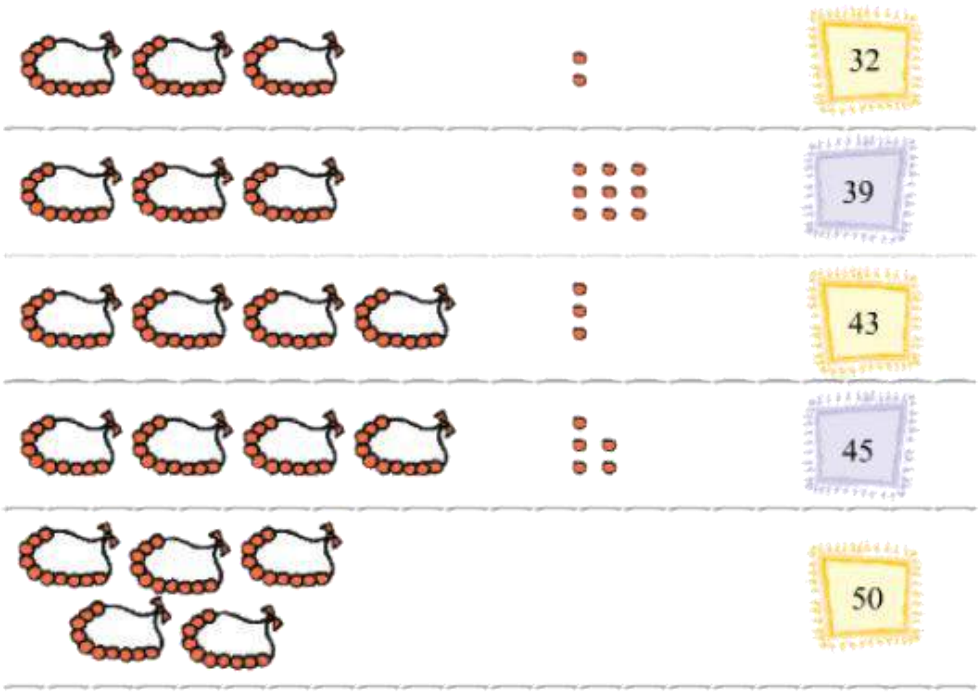

Q3:

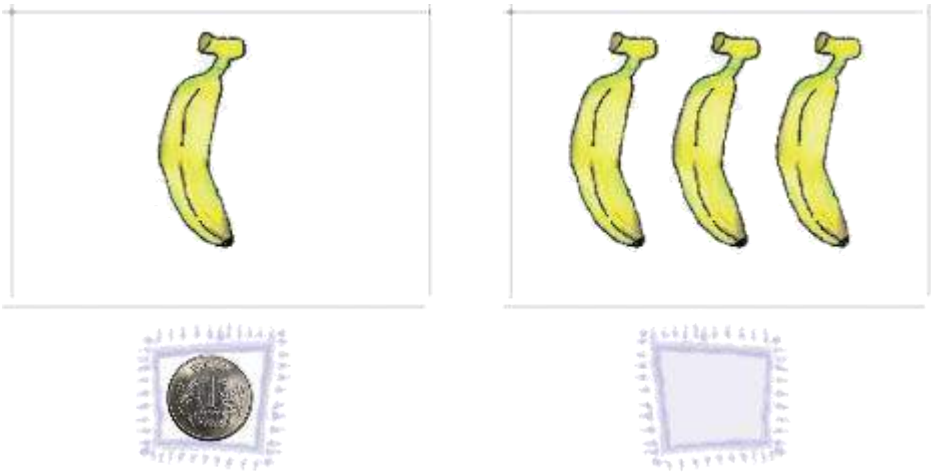

How much will the bananas cost?

Answer:

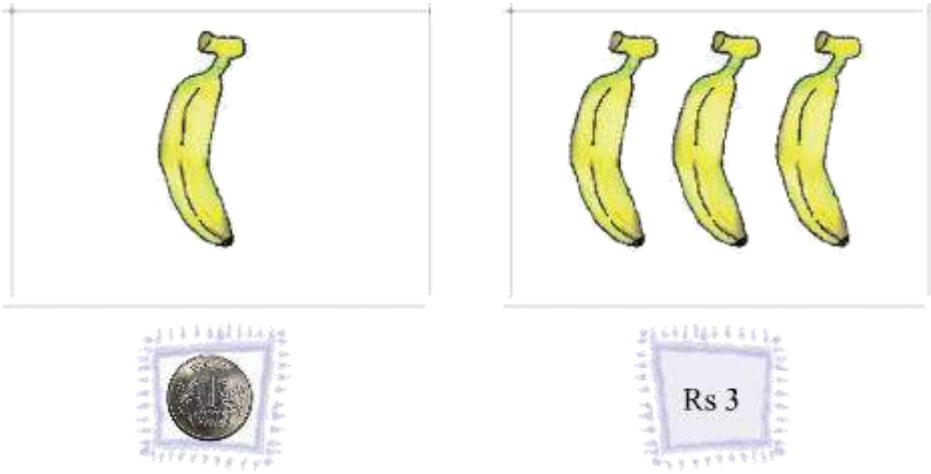

Q4:

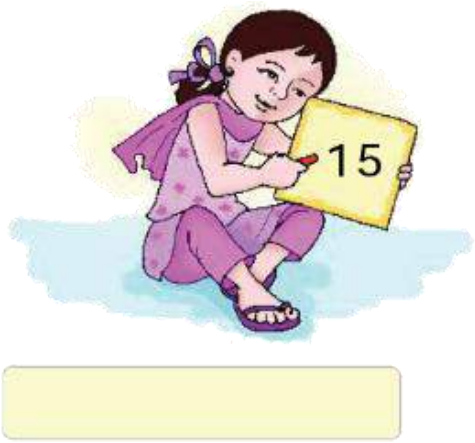

Give number name.

Answer:

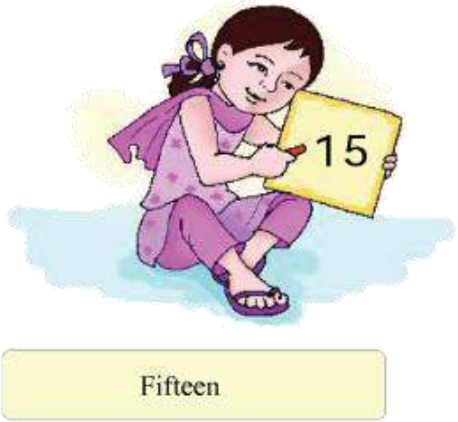

Q5:

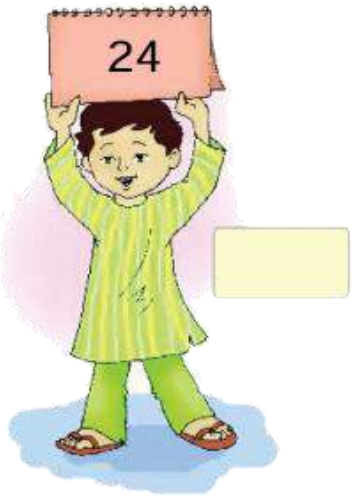

How many tens.

Answer:

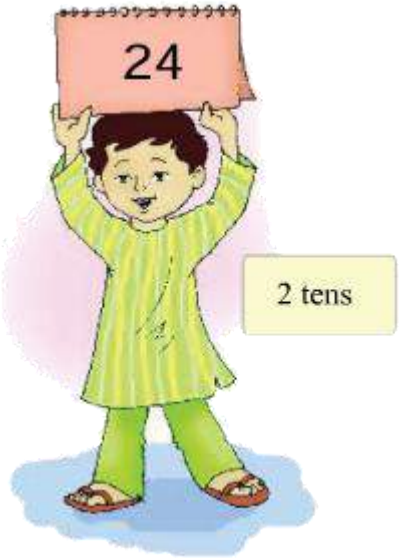

Q6:

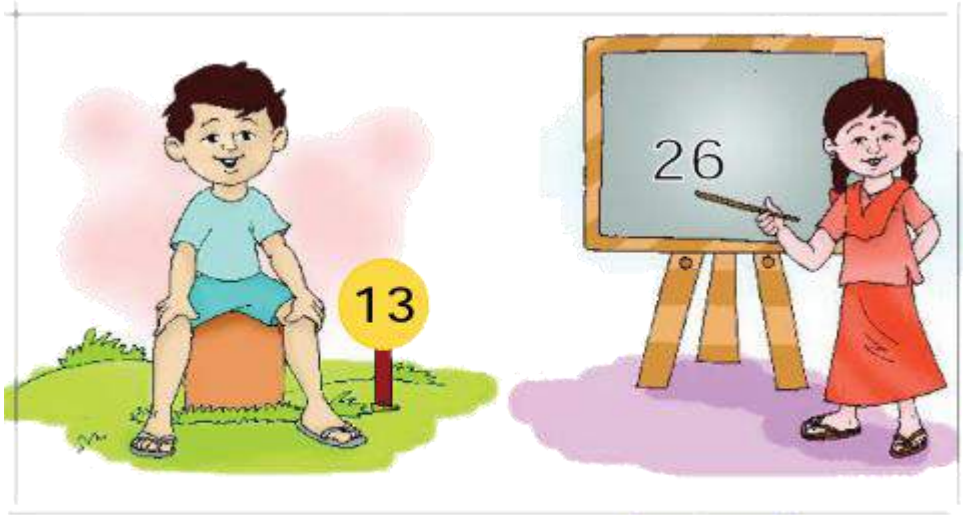

Which is the bigger number?

Which is the bigger number?

Answer:

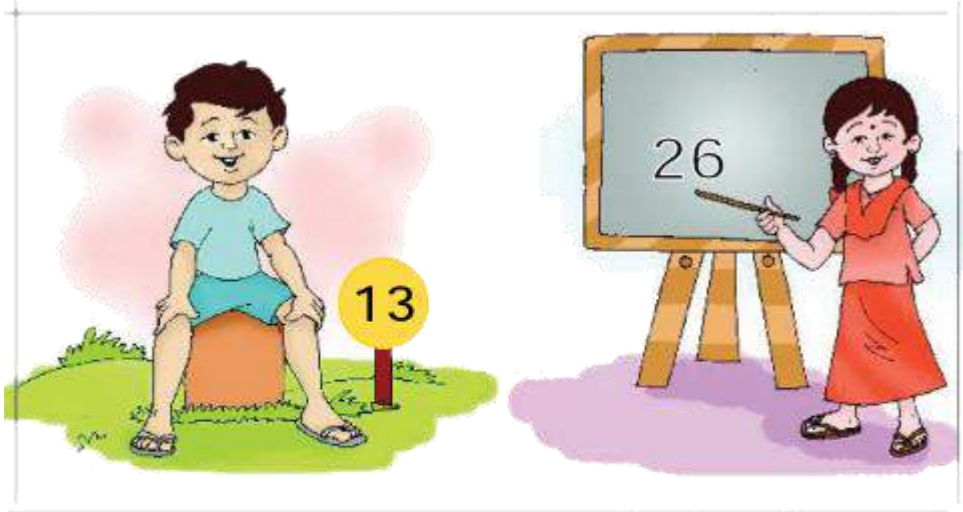

Which is the bigger number? 26

The biggest number is **26.**