Does It Look The Same?

Chapter 4

Let's Make Pattern from a Drop of Colour

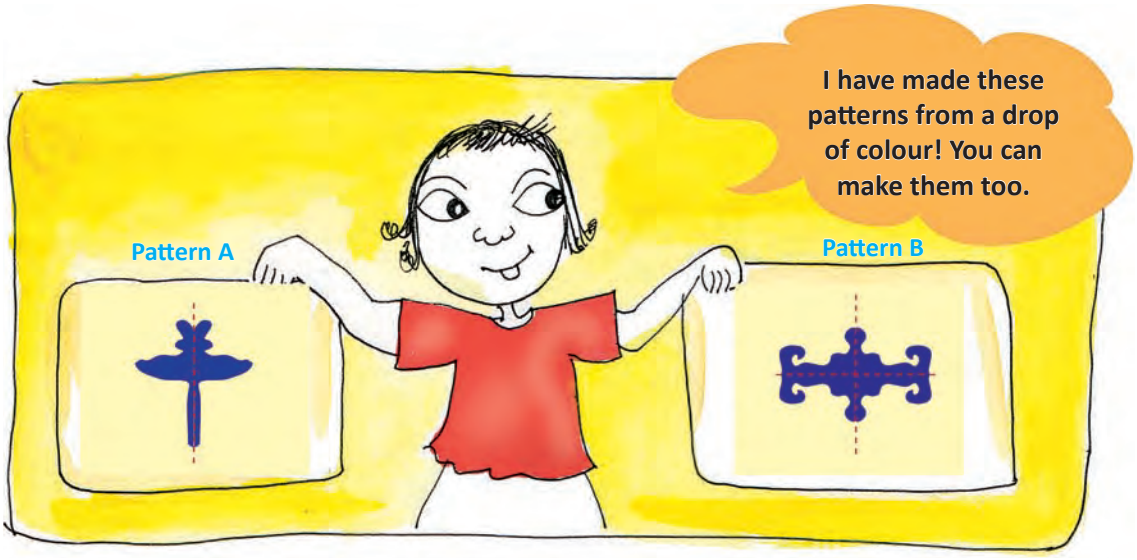

Make Your Pattern

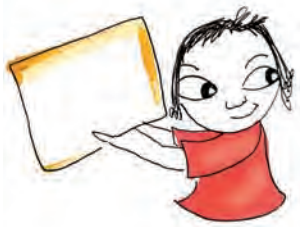

Take a sheet of paper

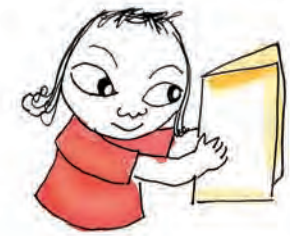

Fold it into half

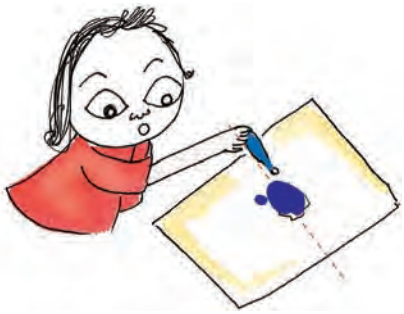

Open the fold and put a drop of colour on the middle line

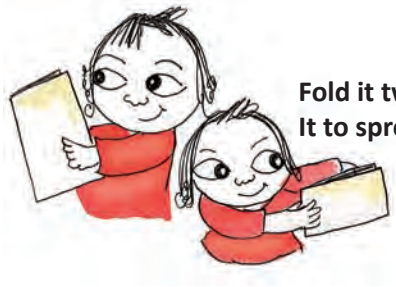

Fold it twice and press It to spread the colour

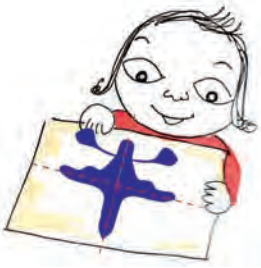

Open it and see a beautiful pattern

Can you cut this pattern in such a way that you get two similar mirror halves? In how many ways can you do it?

Look at This Pattern

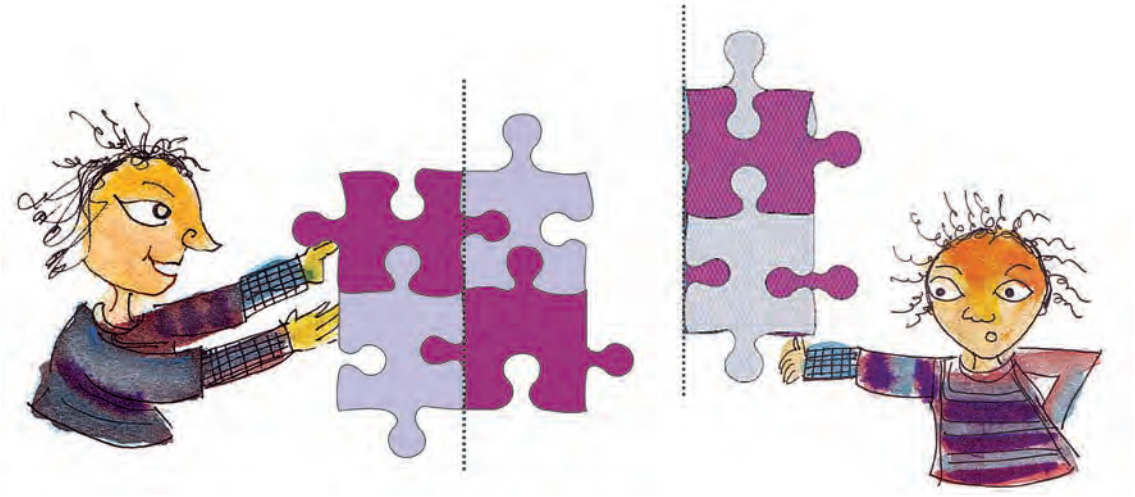

The dotted line divides the shapes into two halves. But if you fold it along the dotted line, the left half does not cover the right half completely. So the two halves are not mirror halves.

Now look at another shape.

If you fold it along the dotted line, one half will cover the other similar half completely. So the two here are mirror halves.

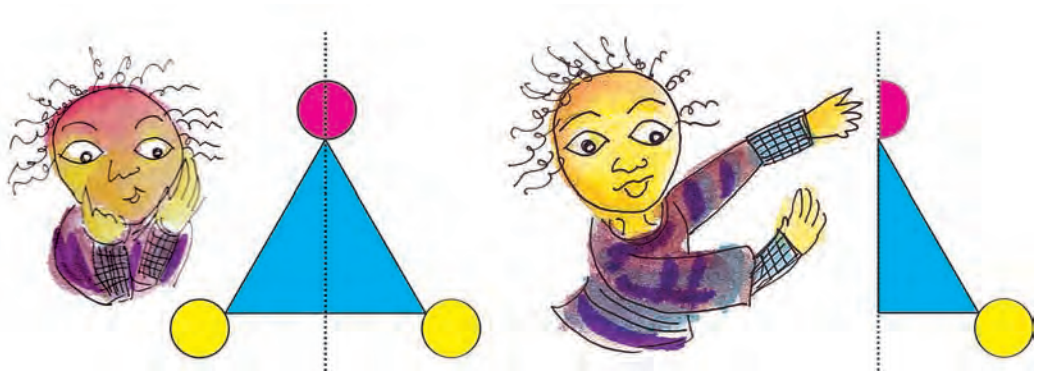

Now imagine these pictures.

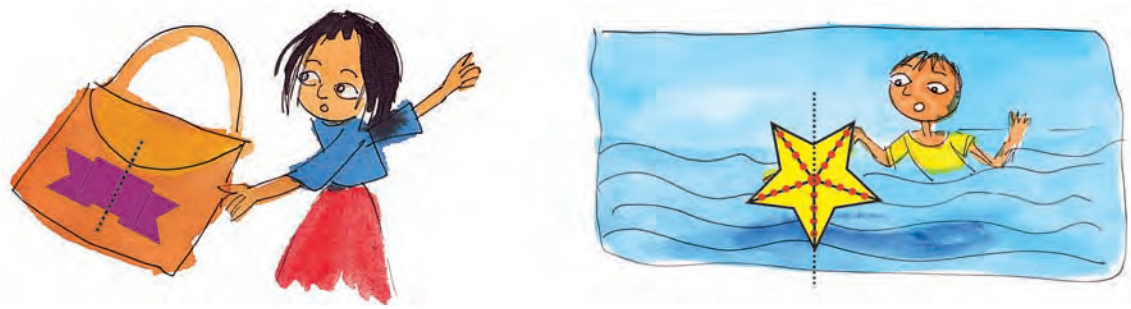

Mirror Games

1.

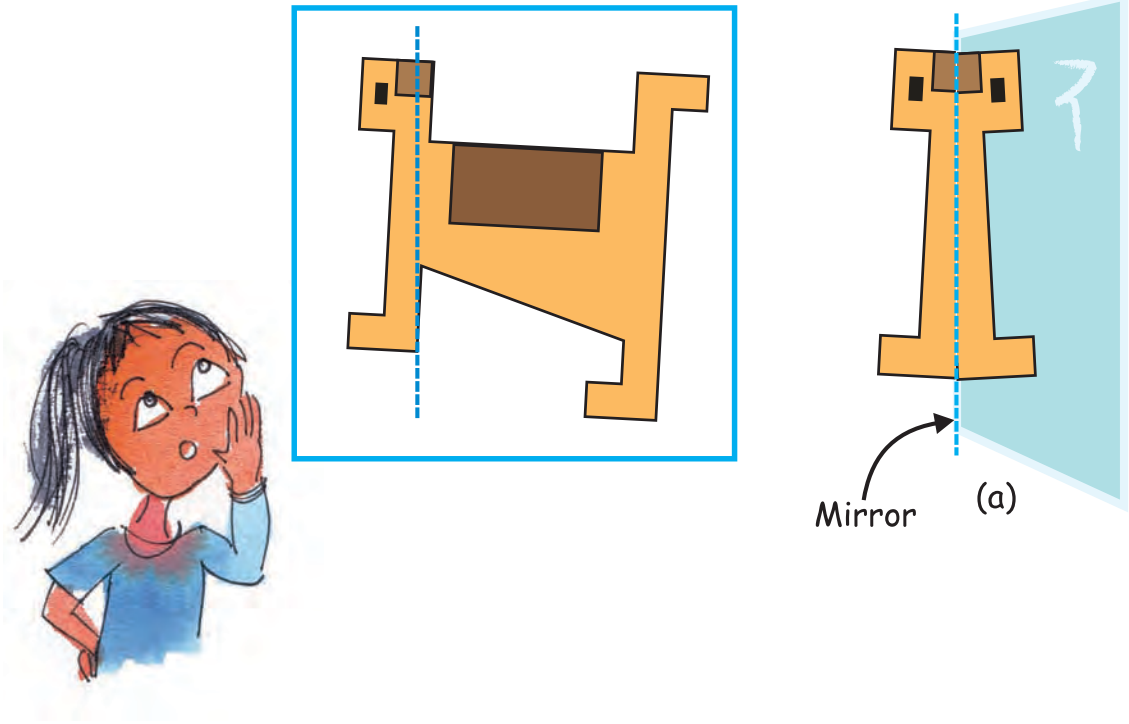

Here is a picture of a dog. You can place a mirror on the dotted line. Than the part of the dog to the right of the line will be hidden behind the mirror. What you will see is like (a).

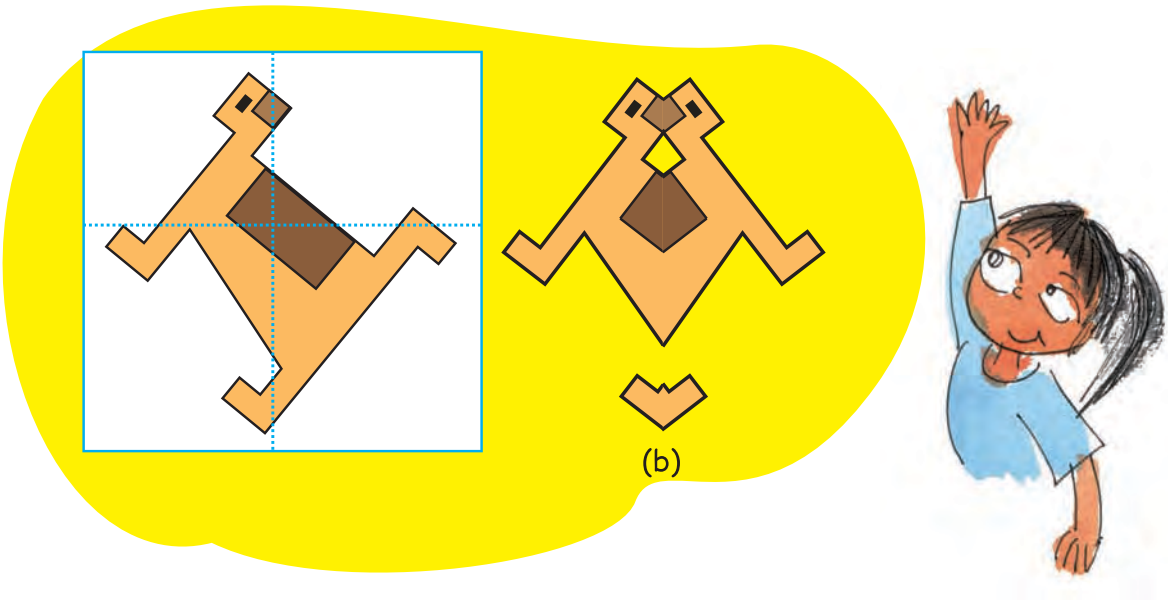

Look at the figure in the white box. On which of the dotted lines will you keep the mirror so that you get shape (b)? Also tell which part of the picture will be hidden when we keep the mirror on the dotted line.

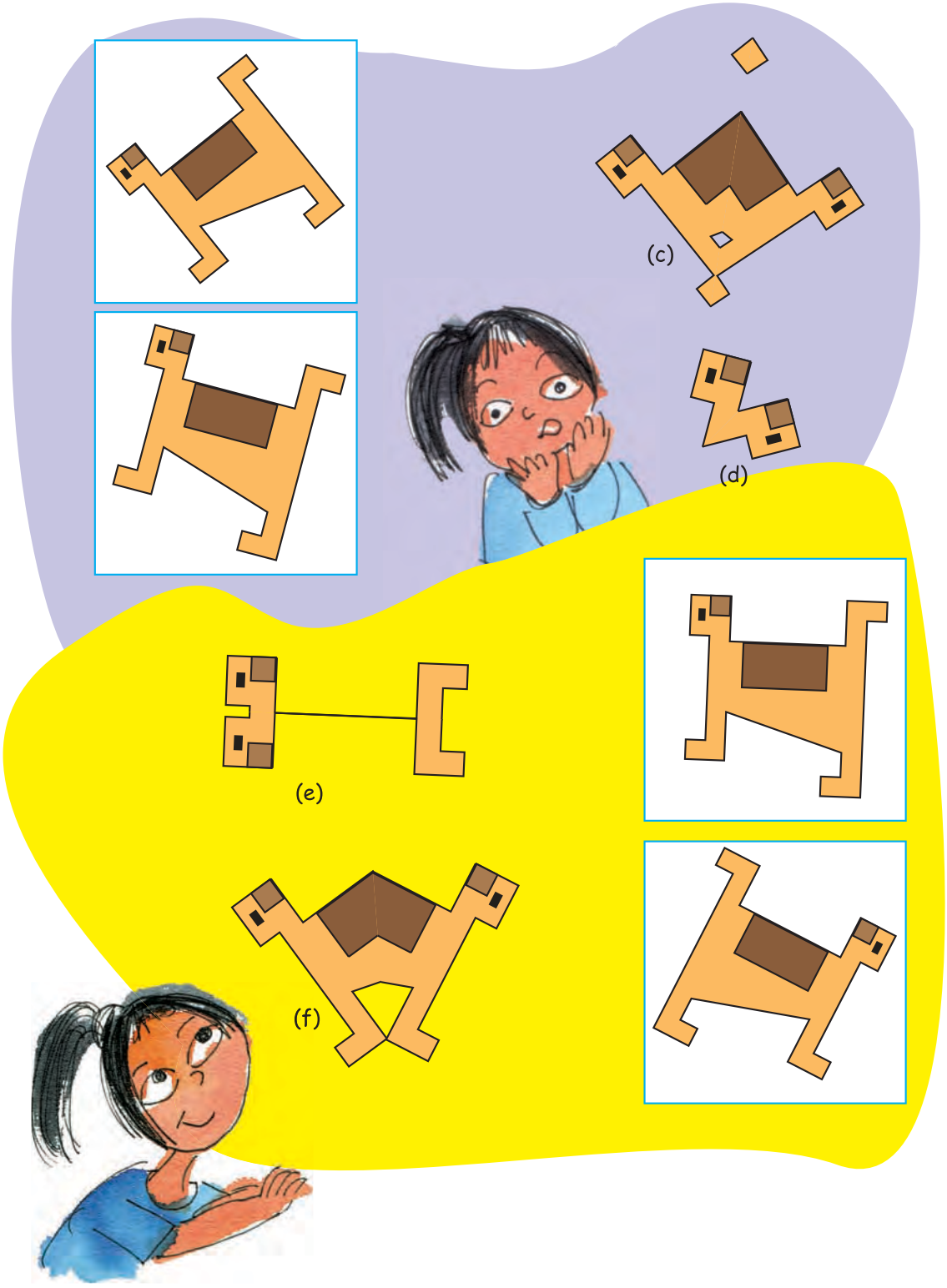

Now make a line on the white box to show where you will keep the mirror to get the picture next to it.

2.

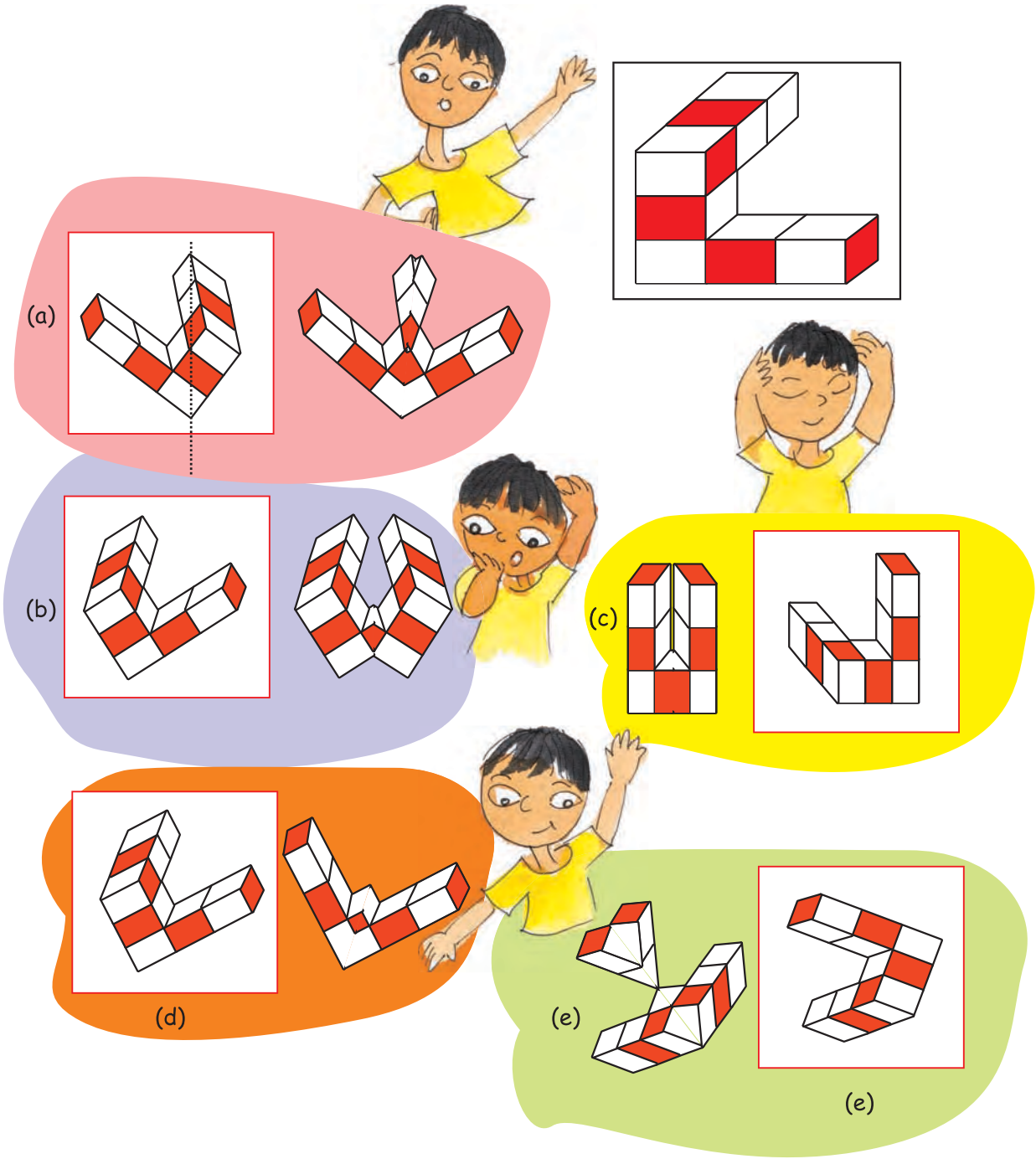

Umar has made a red and white shape. Make a line on the white box where you will keep a mirror to get that shape. Look at how the line is drawn in the first box to get the picture next to it.

Half a Turn

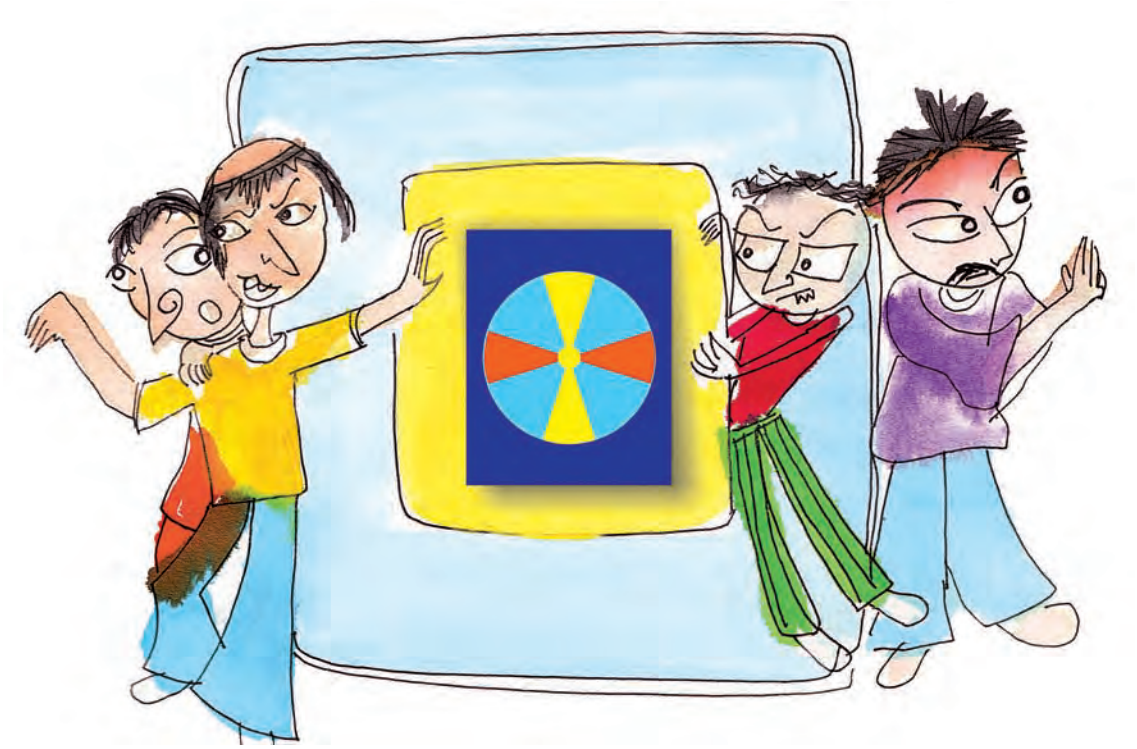

Once there was a king. He was upset because thieves kept stealing costly jewels from his locker. Here is what the locker looked like:

The locker could be opened by giving its handle half a turn. Another half turn and the locker would be locked again.

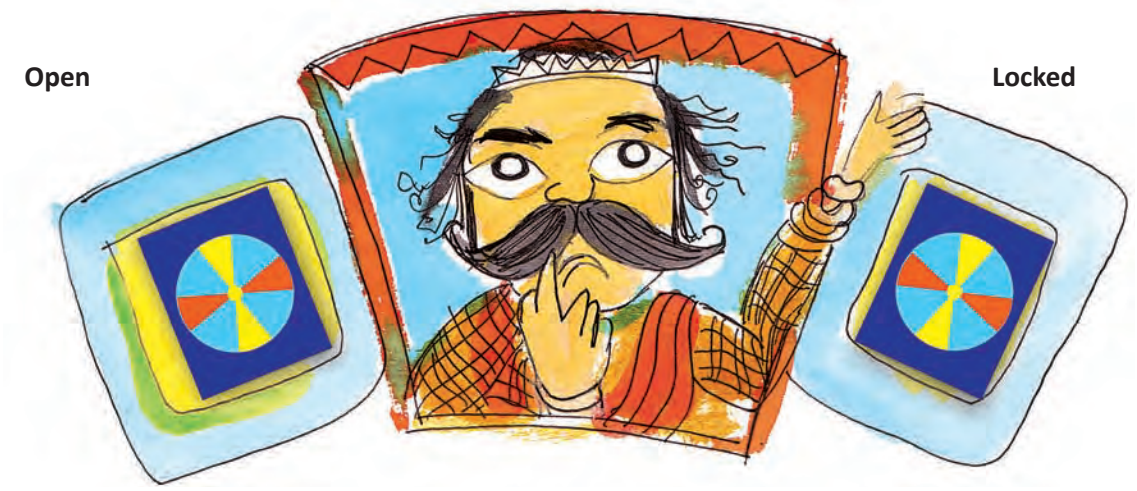

The king would often leave the locker open thinking it was locked. Can you guess the reason?

One day his clever daughter gave him an idea which he liked very much. Now he never got confused.

Can you guess what the idea was?

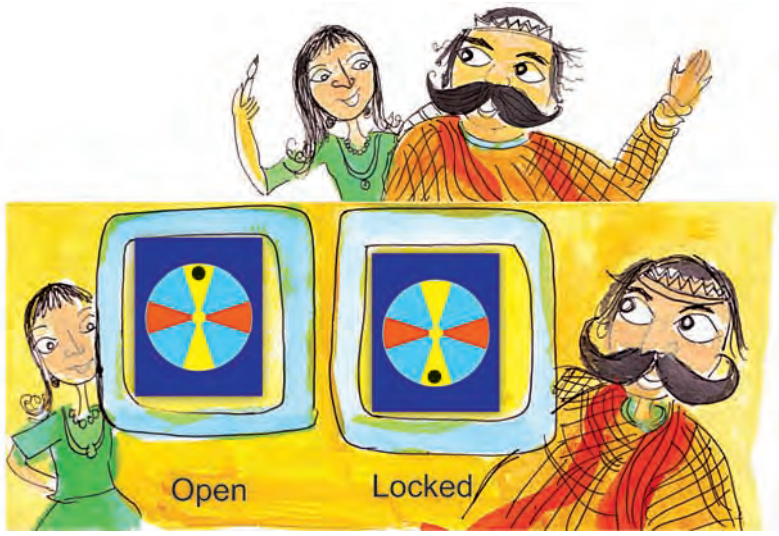

The king's daughter asked the king to put a dot on one of the yellow blades.

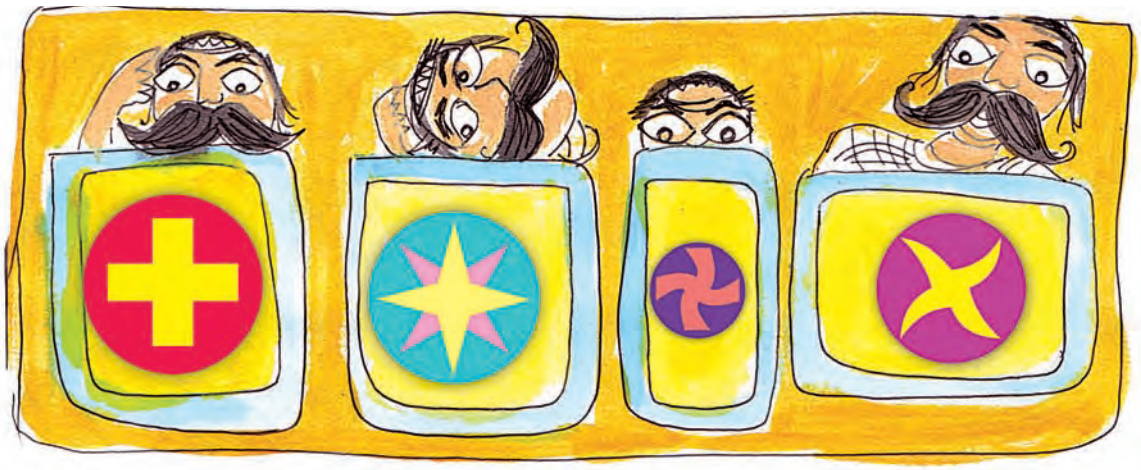

The king had many such lockers with different handles. Check if, on giving them half a turn, he can get confused with these too.

What will you do to solve the problem for each of these?

Same after $\frac{1}{2}$ turn?

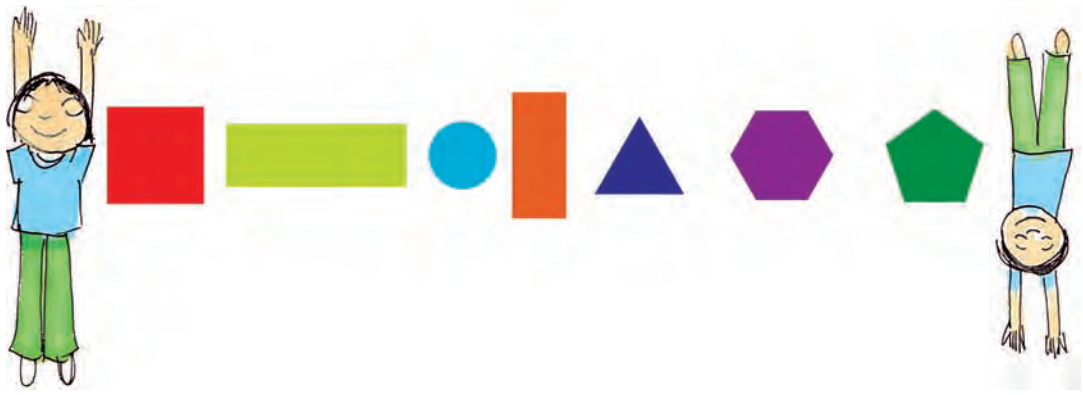

Guess which of the shapes below would look the same after half a turn.

Do you find it difficult to tell? If yes, then there is a way to check your guess. Here's how you can do it.

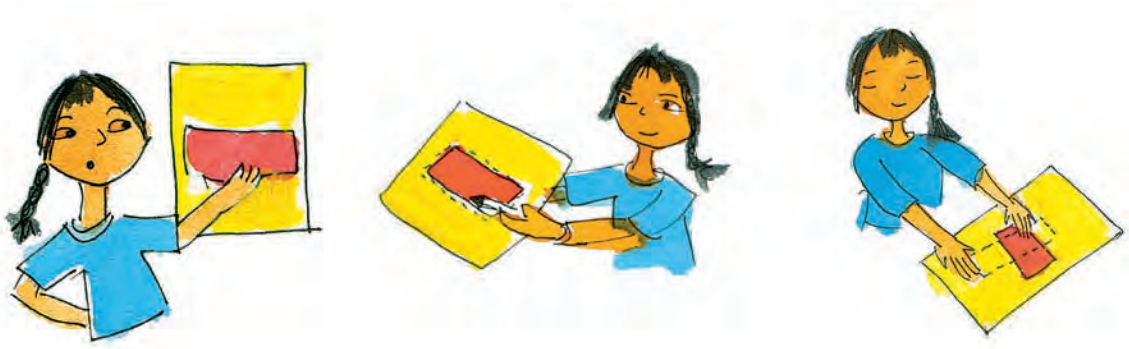

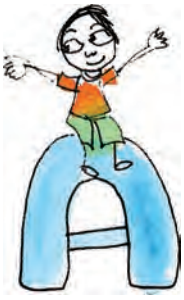

Take any of the shapes. Trace its outline on a sheet of paper. Now keep the shape on its outline and gave it a half turn. See if the shape fits its outline.

Practice Time

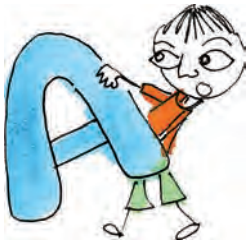

1. Find out which letters in the English alphabet look the same after half a turn.
2. Which of these English words reads the same on half a turn?

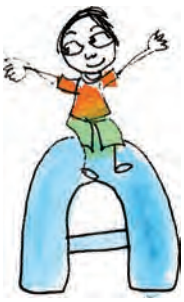

ZOOM, MOW, SWIMS, SIS, NOON.

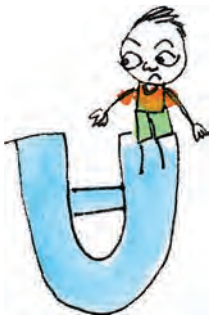

3. Give half a turn to the numbers from 0 to 9. Find which of them still looks the same.
4. Think of all 2, 3 and 4 digit numbers which looks the same on half a turn.

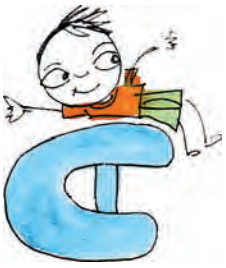

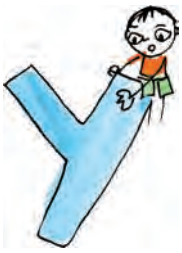

Example

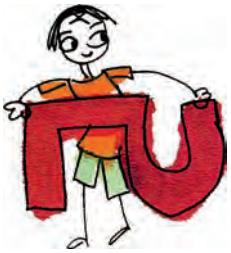

2 digit numbers 11, _____, _____

3 digit numbers 101, 111, _____, _____, _____, _____,_____,_____

4 digit numbers 1001, 1111, _____, _____, _____ _____,_____

5.

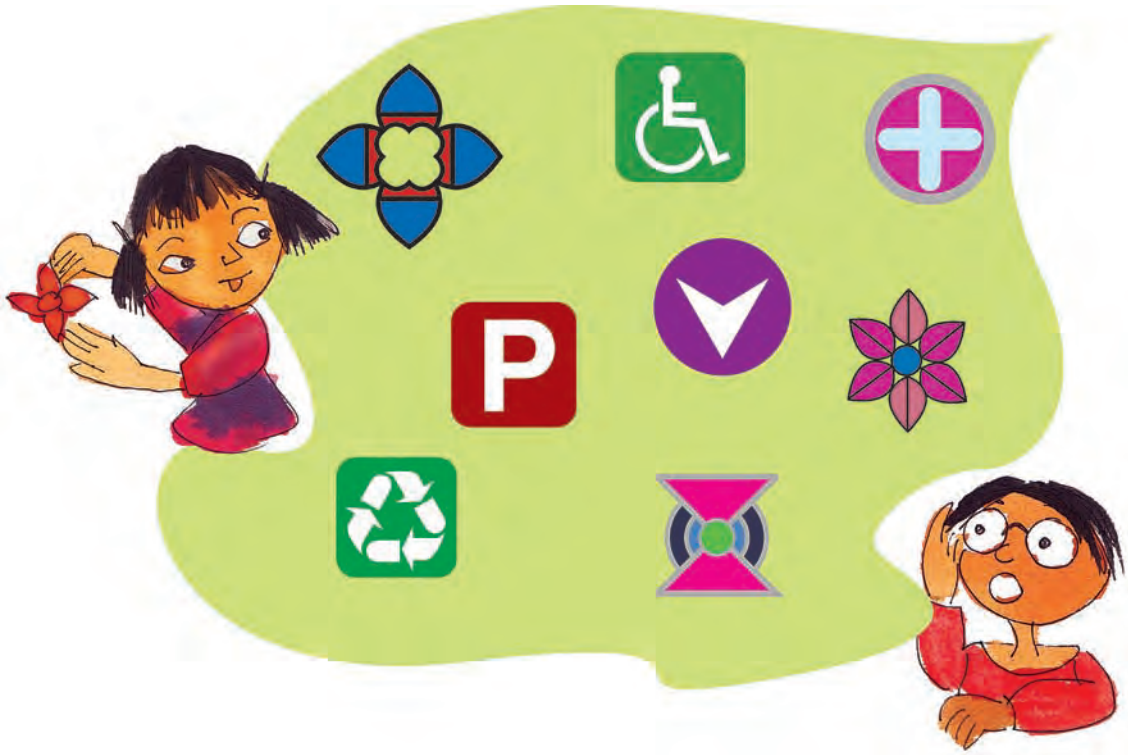

Which among the following pictures will look the same on half a turn?

Activity Time

Have you ever seen a windmill? What is it used for?

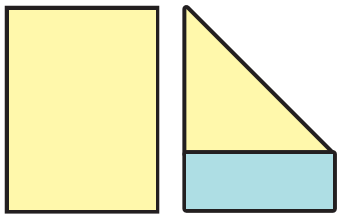

Let us make a toy windmill.

1. Take a sheet of paper.
2. Fold it as shown in picture.
3.

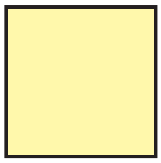

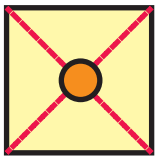

Cut out the blue part of the paper. Your sheet of paper will now look like a square.

4. Fold it along the red lines and then open the fold. Draw a circle on the sheet as shown in the picture.
5.

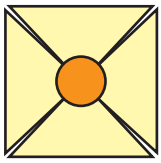

Cut along the red lines till you reach the circle. The paper will look like this.

6.

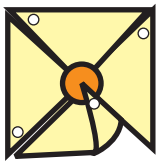

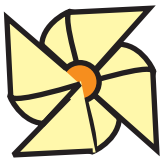

Take a pin and make holes on the four corners as shown in the picture.

7. Now fold the corners such that all the holes lie one on top of the other.
8.

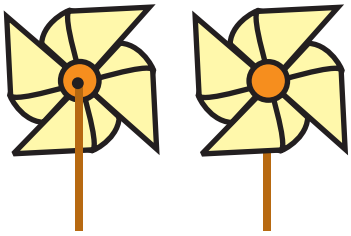

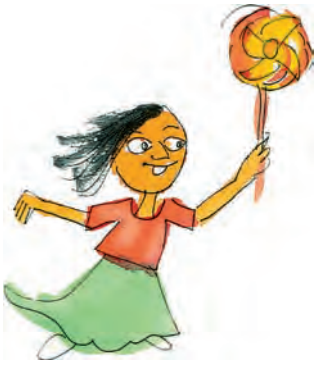

Pause the pin through the holes and fix it in the stick.

Your windmill is ready. Run with it and see how fast it moves.

- ❖ Does your windmill look the same on ¼ of a turn?
- ❖ Does it look the same on half a turn? Discuss.

One-Fourth Turn

Does the fan look the same on ¼ turn?

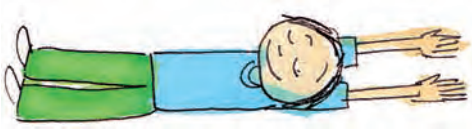

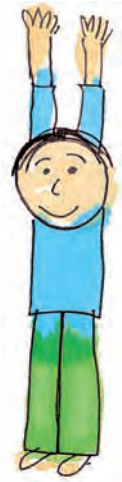

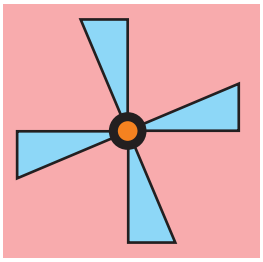

Before turning it

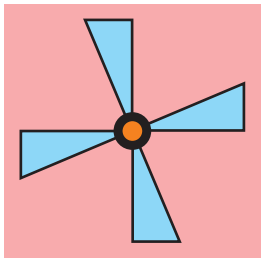

After $\frac{1}{4}$ turn

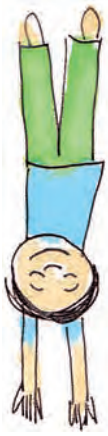

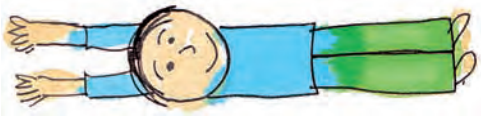

Will this fan also look the same after ¼ turn? Draw in the yellow box.

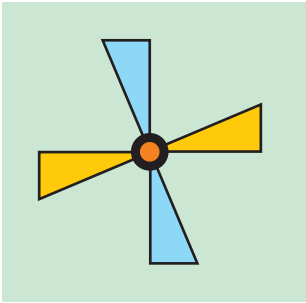

Before turning it

After $\frac{1}{4}$ turn

Practice Time

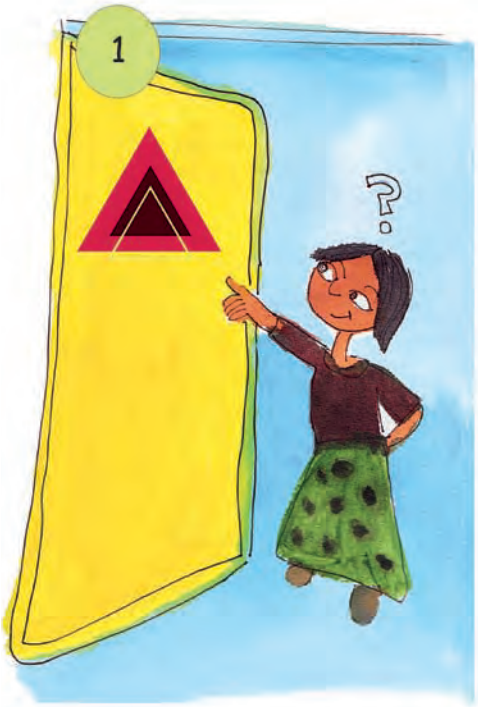

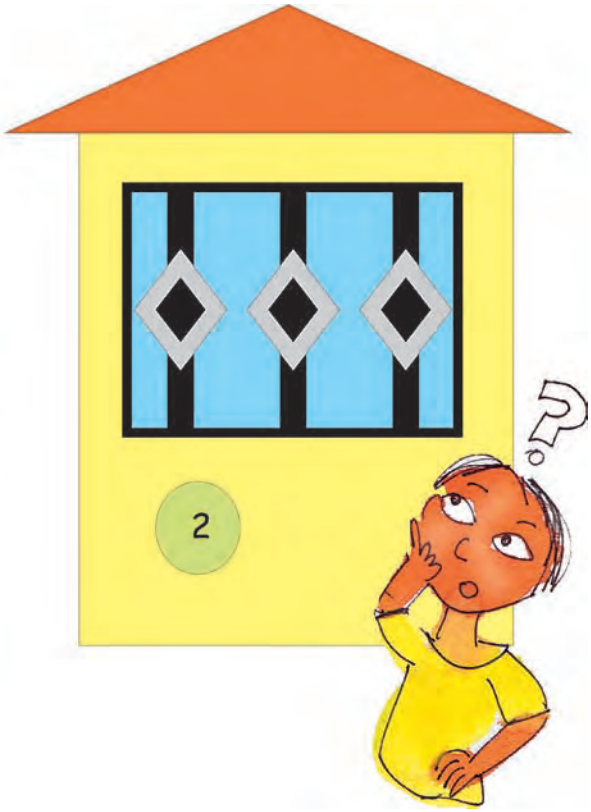

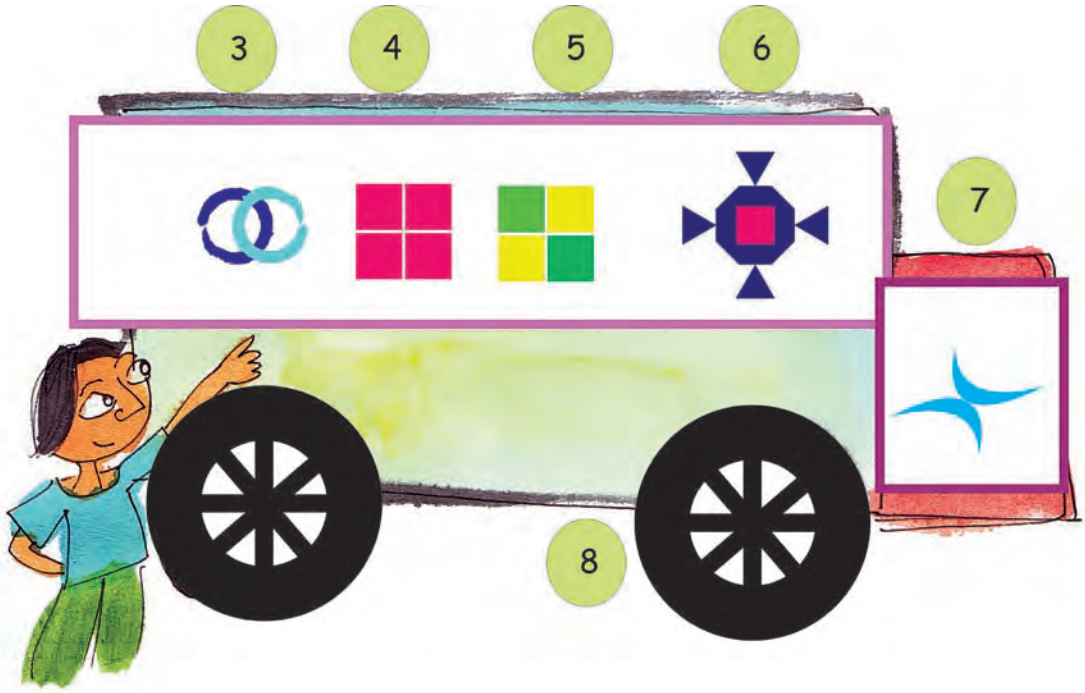

A) Among the following shapes, find out which ones would look the same after ¼ turn. Put (✓)

Put a (×) on the shapes that will not look the same after half a turn.

B) Try and change the shapes in such a way that the new shape remains the same on giving it half a turn.

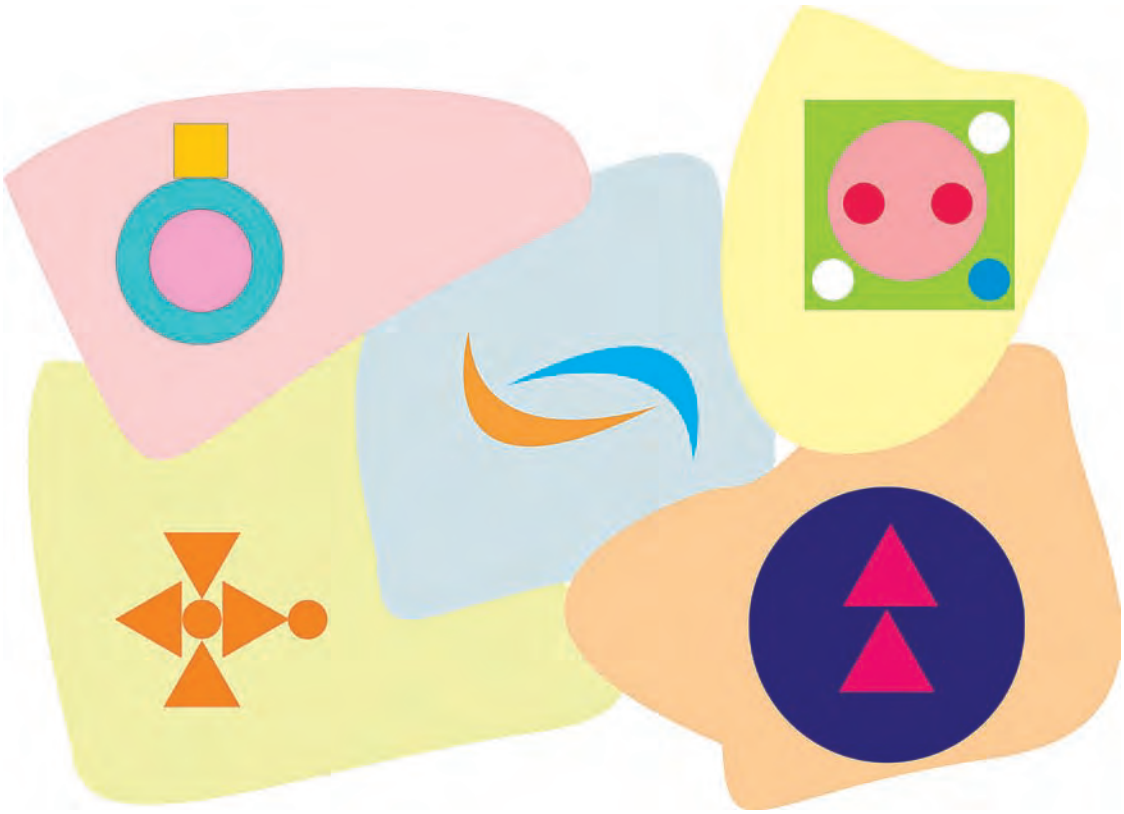

C) Draw what the following shapes would look like on ¼ turn and half a turn.

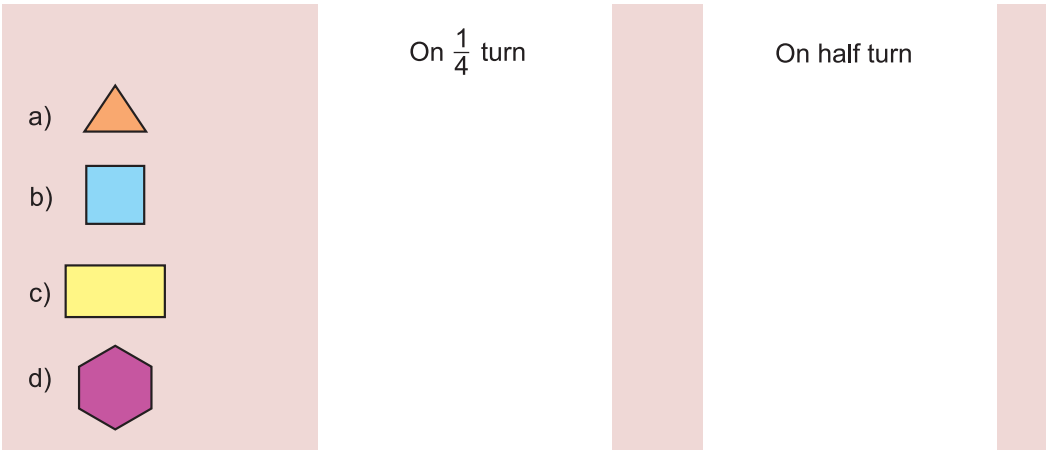

Which of the above shapes do not look the same on ¼ turn? Which shapes do not look the same on ½ a turn?

❖ Which fan will look the same on a ⅓ turn?

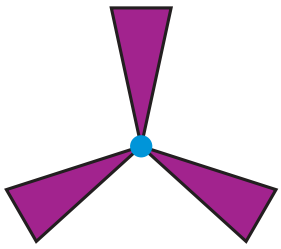

(a)

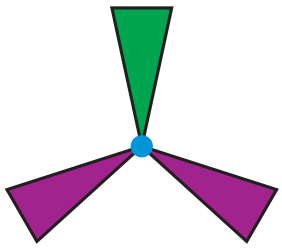

(b)

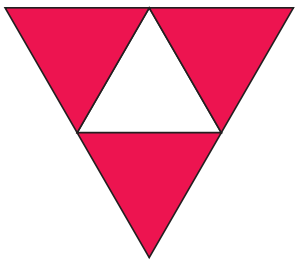

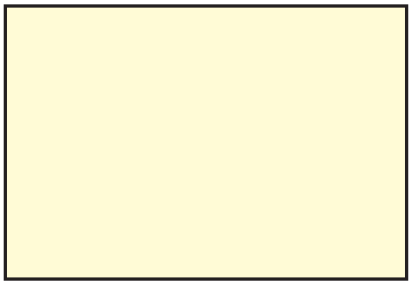

❖ Draw this shape after ⅓ turn.

Shape after ⅓ turn

One-sixth Turn

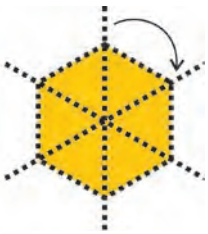

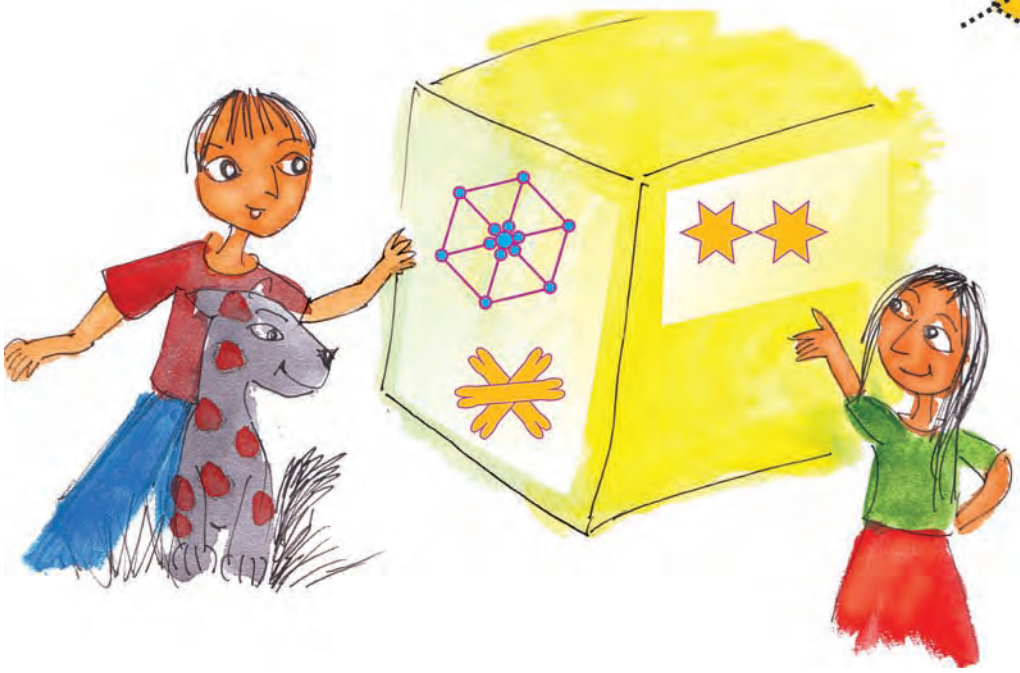

Can you see this shape looks same on $\frac{1}{6}$ turn?

Practice Time

1. Look at the following shapes. Draw how they will look on $\frac{1}{3}$ and $\frac{1}{6}$ turn.

	$\frac{1}{3}$ turn	$\frac{1}{6}$ turn
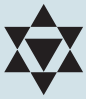		
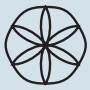		
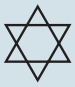		
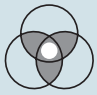		

2.

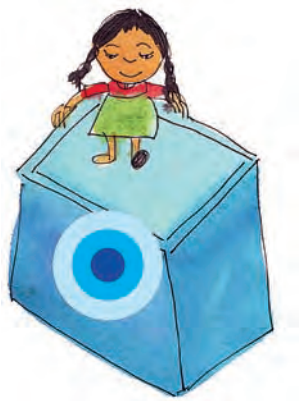

Look at the following shapes –

a. Find out which of these figures look the same on turn. Mark them with (✓).

b.

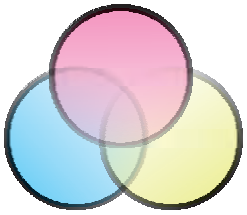

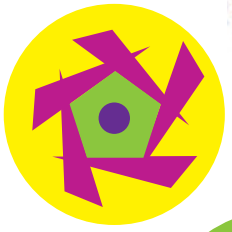

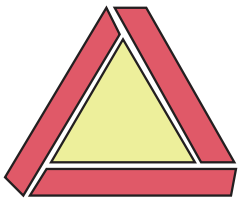

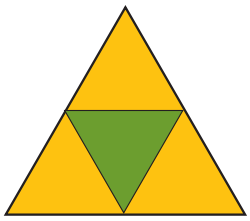

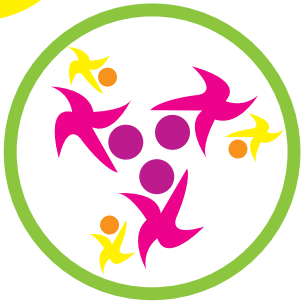

Which are the ones that will not look the same after $\frac{1}{3}$ turn? Mark them with (×).

c.

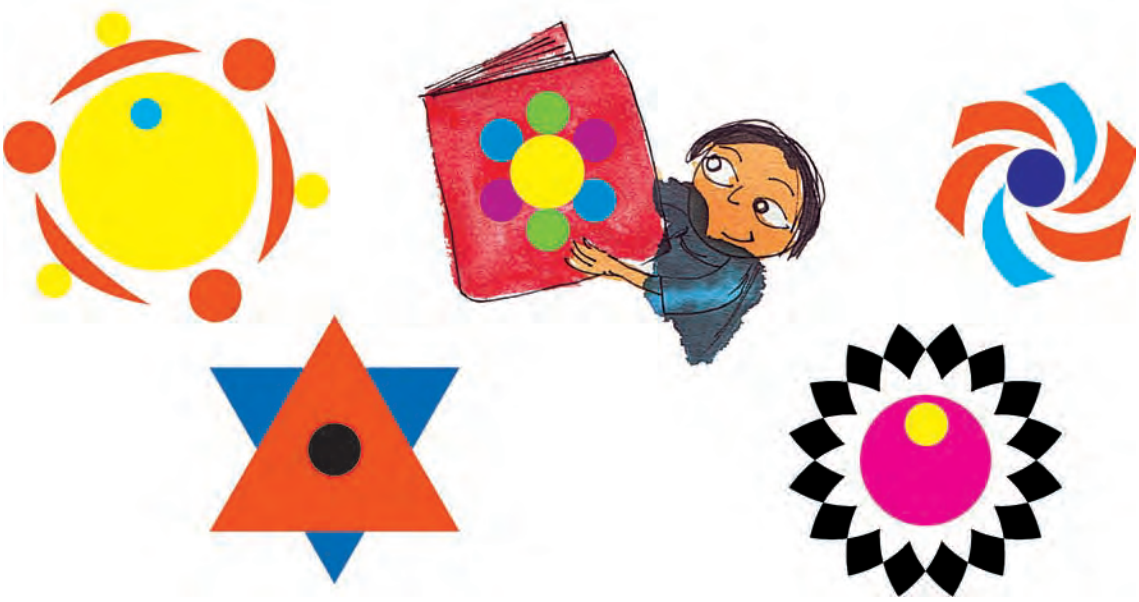

Try and change the shapes below in such a way that they look the same on $\frac{1}{3}$ turn.

3. Draw some shapes which will look the same after $\frac{1}{3}$ turn.

4. Draw some shapes which will look the same after $\frac{1}{6}$ turn.

Now Let Us Do These

Q.NO.1 The mirror images are called reflections.

Which of the following are mirror images?

(a) 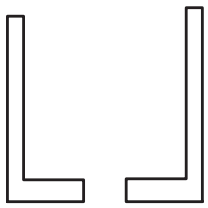

(b) 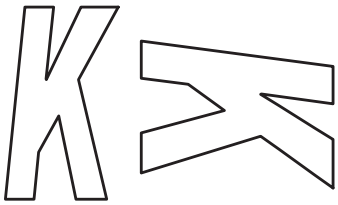

(c) 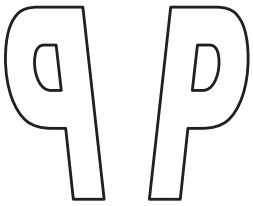

(d) 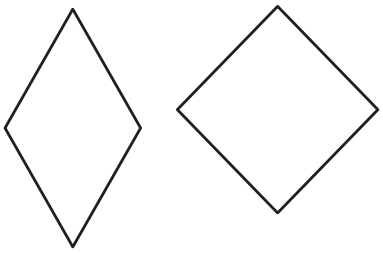

(e) 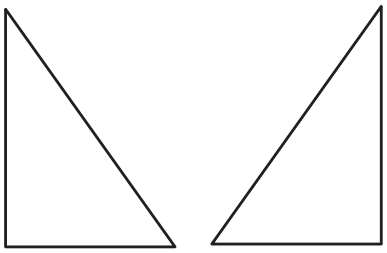

Q.NO.2 The turning around a same point is called rotation.

a) A_____ does not change shape on turning.

b) After half a turn the alphabet M becomes _____

c) After ¼ turn a square does not _____ in shape but looks same.

Q.No.3 Give three examples of mirror reflections in our daily life.

Q.No.4

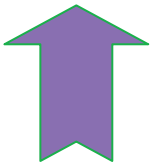

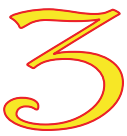

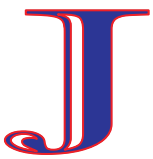

Show by tracing the quarter turn and half turn rotation of the shapes:

ANSWERS

Q.No.1

(a), (c), (e) are mirror images.

Q.No.2

(a) Circle

(b) W

(c) Change.

Q.No.3

Wings of birds, Butterflies etc, Pair of Eyes, Ears, Arms in human beings etc.

Q.No.4

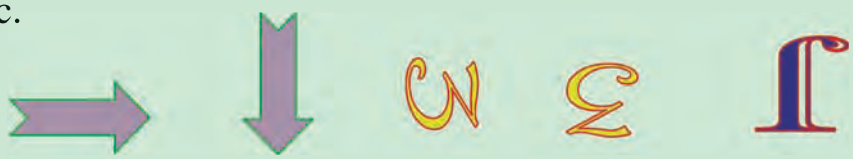

(a) (b) (c) (d)