Lesson 4

HELLO ! HELLO !

9ZFQD6

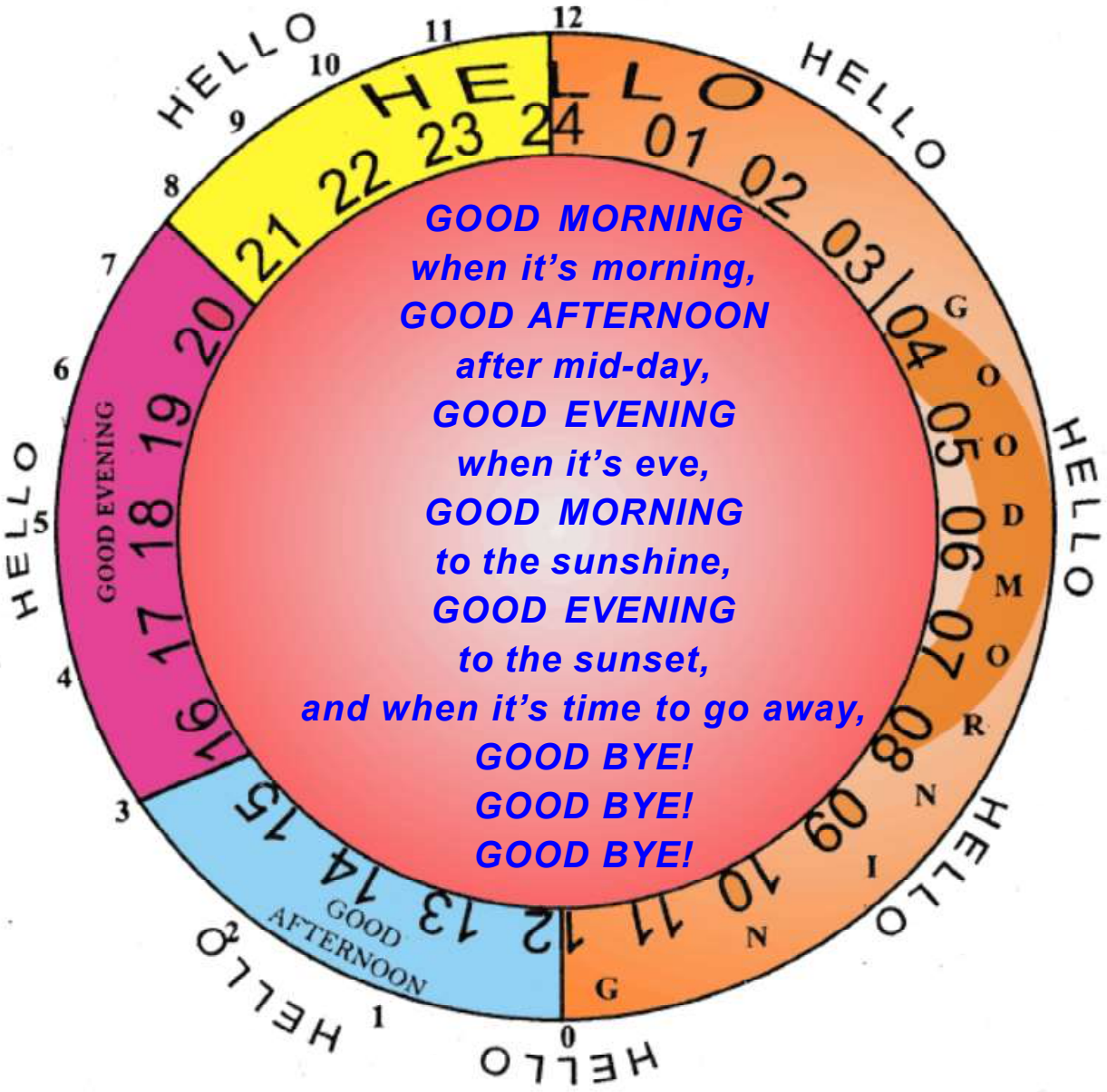

morning, evening, afternoon, good, eve, sun shine, sun set, good bye, hello.

LEARN TO TELL THE TIME

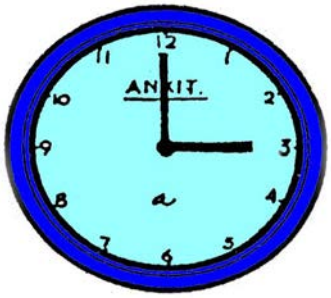

3 o’clock

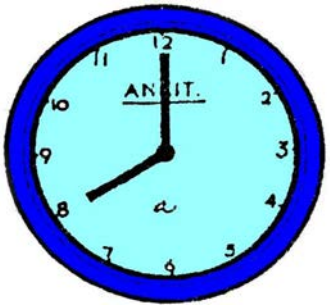

8 o’clock

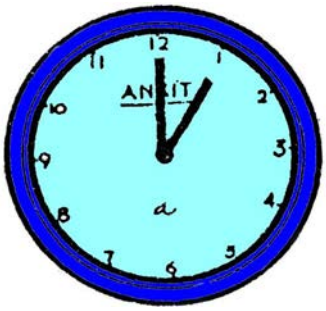

1 o’clock

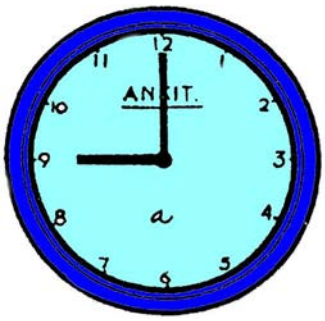

9 o’clock

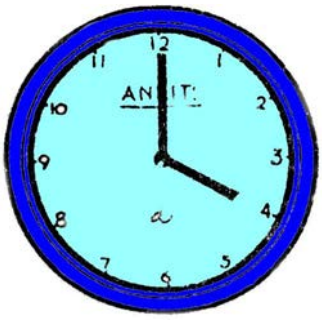

4 o’clock

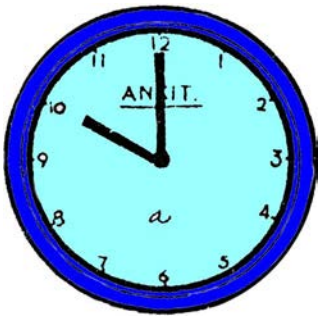

10 o’clock

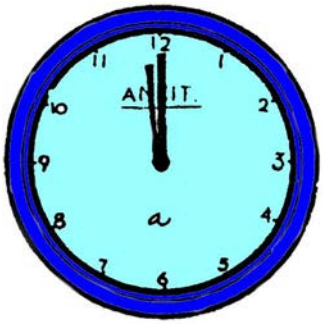

12 o’clock

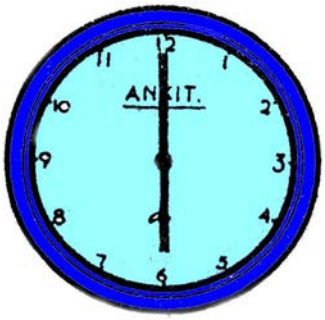

6 o’clock

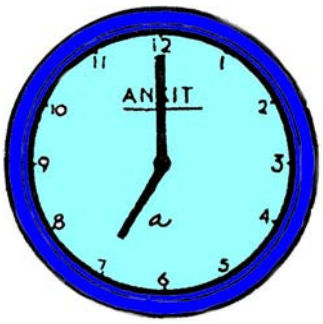

7 o’clock

EXERCISE

I. What will you say to greet someone?

(1) in the morning .....

(2) in the evening .....

(3) in the afternoon .....

II. What will be the greetings for the time in the clocks? Put the correct number of the greetings below the clocks.

(1) Good morning (2) Good afternoon

(3) Good evening

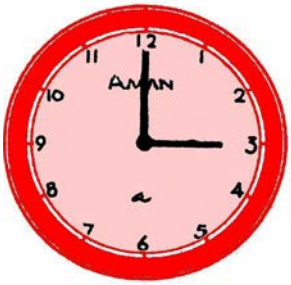

3 p.m. .....

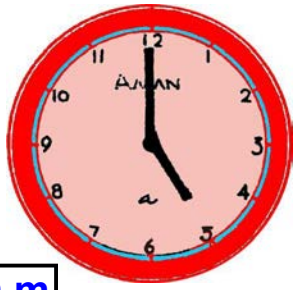

5 a.m .....

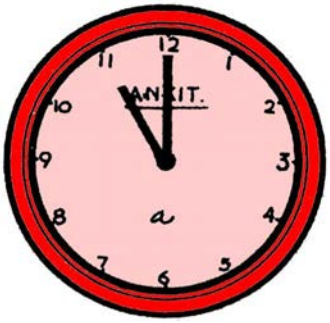

Example:

11a.m. Good morning (1)

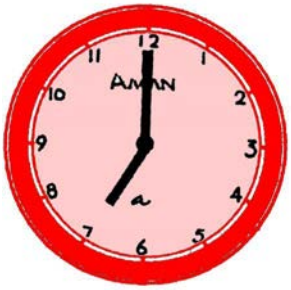

7 p.m .....

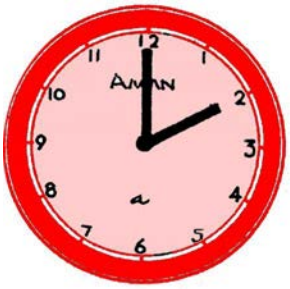

2 p.m .....

III.

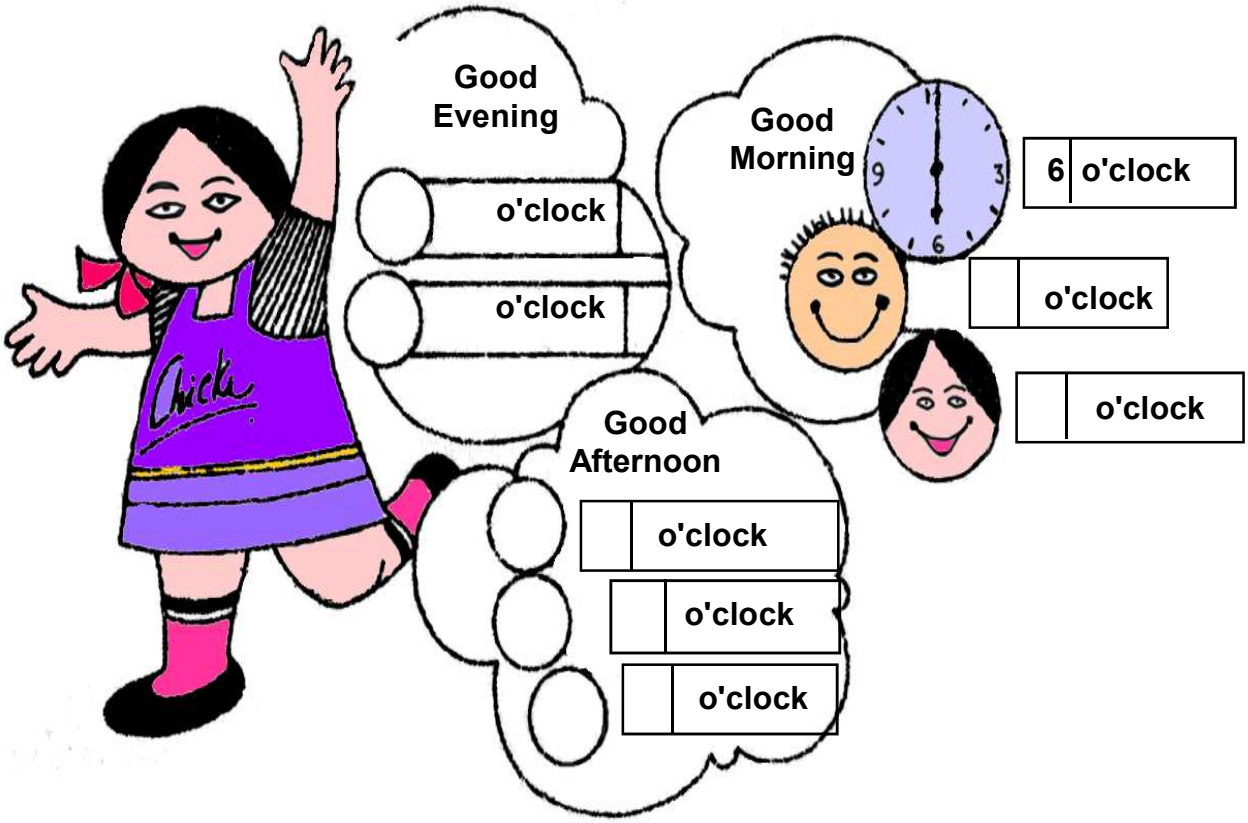

Study the picture. Fill in the time (numbers) in the given circles.

IV. Look at the clock and write the time.

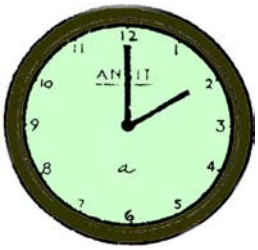

2 o'clock

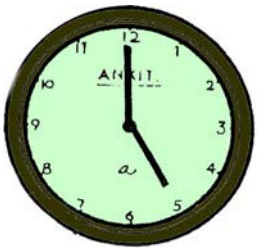

..... o'clock

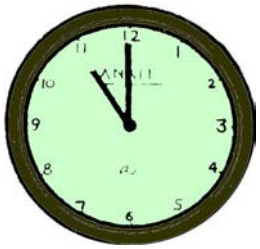

..... o'clock

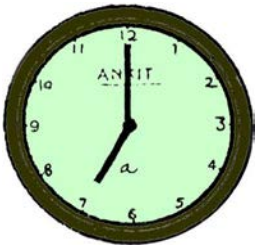

..... o'clock

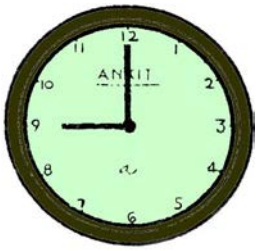

..... o'clock

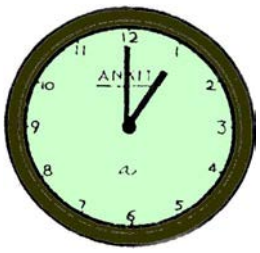

..... o'clock

V. Put at tick (✓) mark against the correct answers.

1. 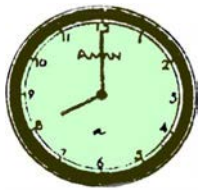
   8 o'clock ✓
   5 o'clock

2. 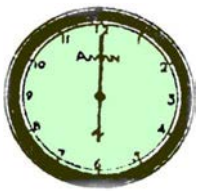
   12 o'clock
   6 o'clock

3. 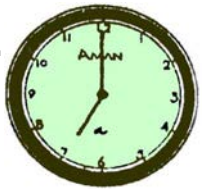
   7 o'clock
   4 o'clock

4. 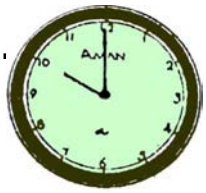
   8 o'clock
   10 o'clock

VI.

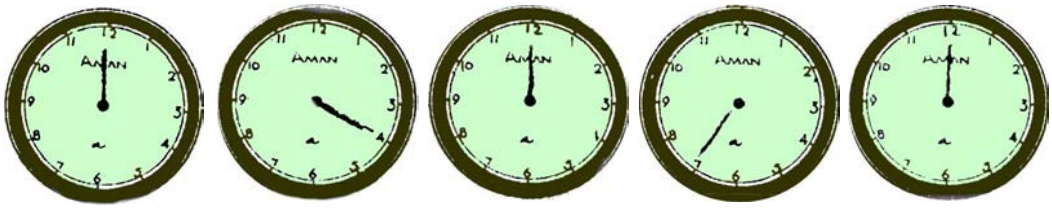

See the time and draw the other hand of the clock.

2 o'clock 4 o'clock 10 o'clock 7 o'clock 6 o'clock

Fun time

Let's colour ▲ ●))

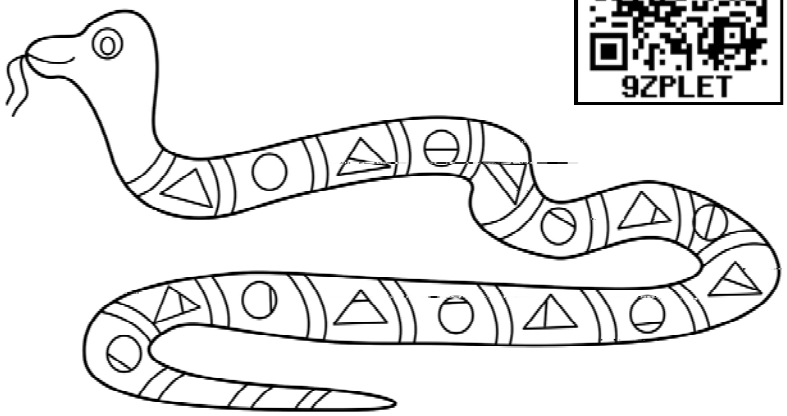

Find the shapes

1. How many ▲ s are there in the picture ? ☐
2. How many ● s are there in the picture? ☐
3. How many)) s are there in the picture? ☐